Comparing Collections

Counting Collections of Coins

Who has the most money?

Jenny $ _____

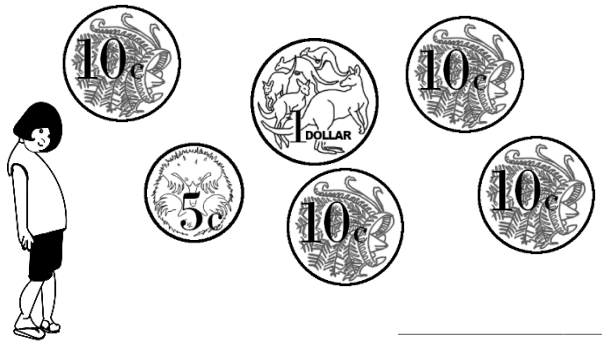

Andy $ _____

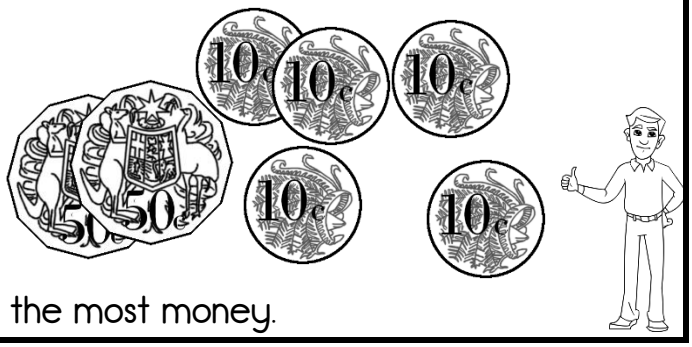

_____ has the most money.

Stacey $ _____

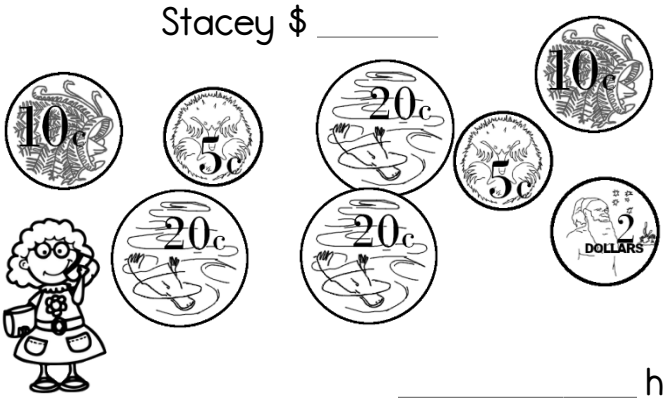

Sheldon $ _____

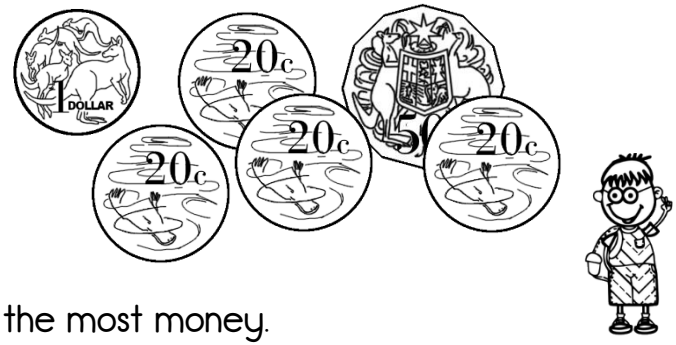

_____ has the most money.

Bec $ _____

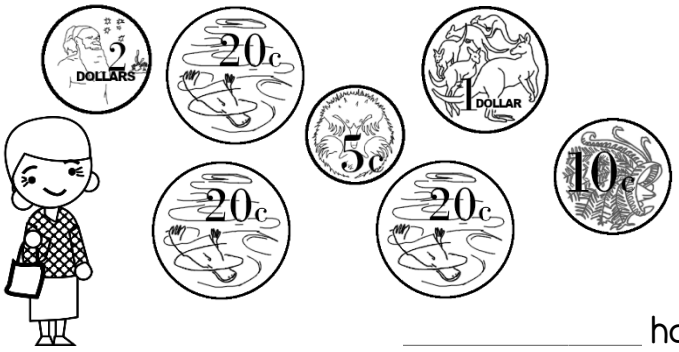

Alex $ _____

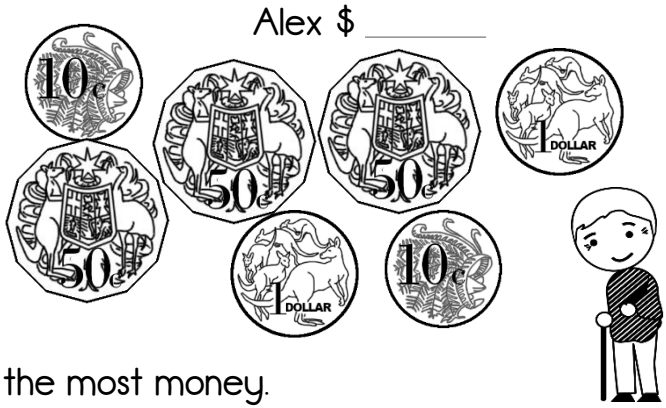

_____ has the most money.

Mick $ _____

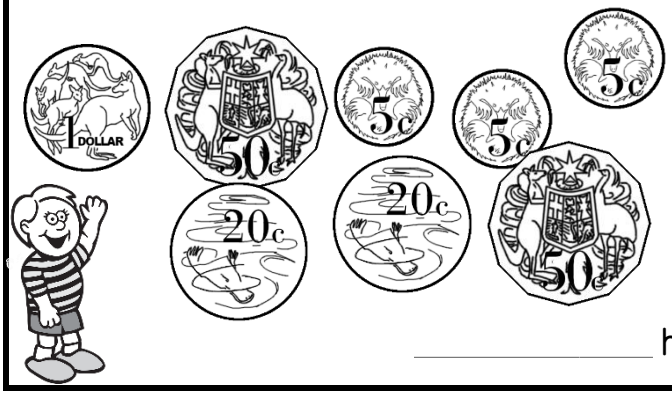

Chris $ _____

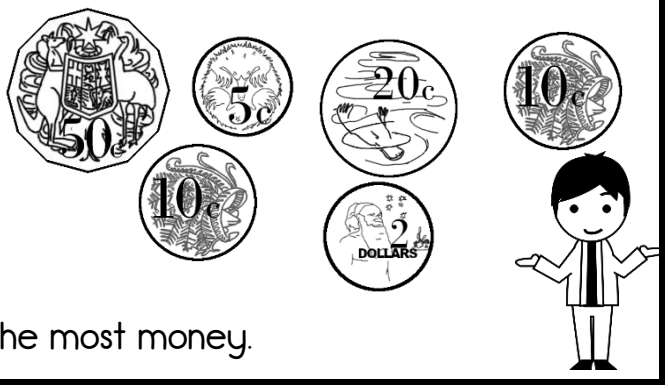

_____ has the most money.

EASYTEACHING.NET

Comparing Collections Answers

Counting Collections of Coins

Who has the most money?

Jenny $ 1.45

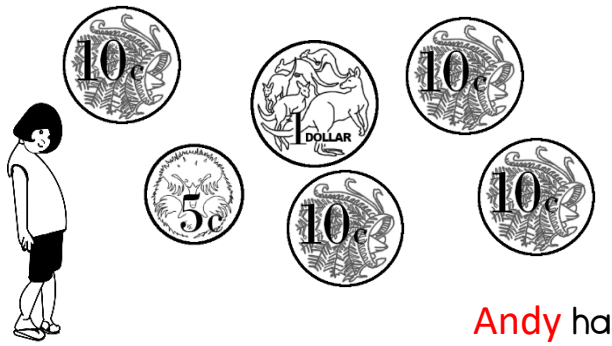

Andy $ 1.50

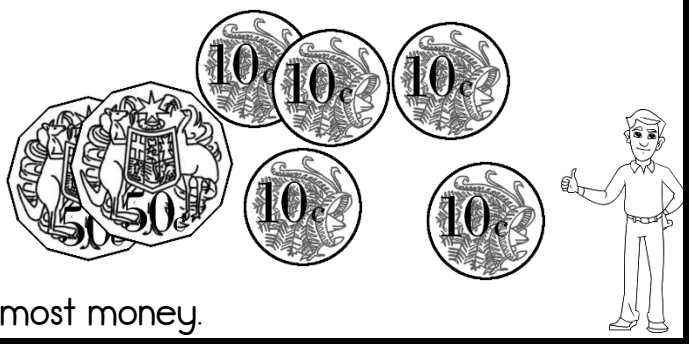

Andy has the most money.

Stacey $ 2.90

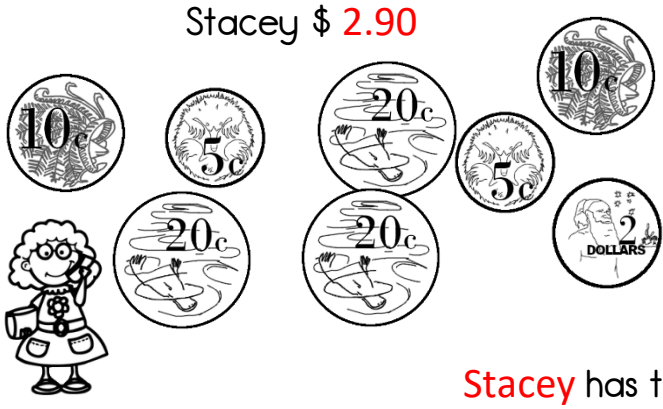

Sheldon $ 2.30

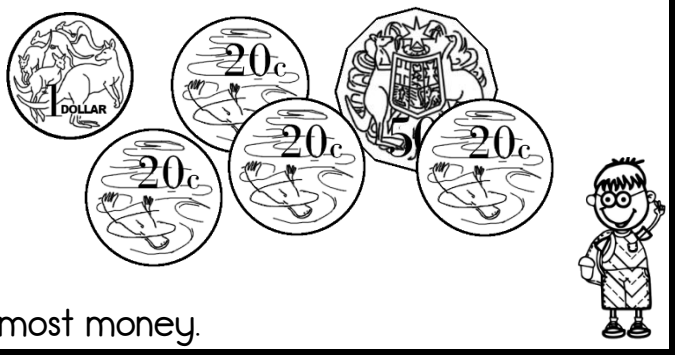

Stacey has the most money.

Bec $ 3.75

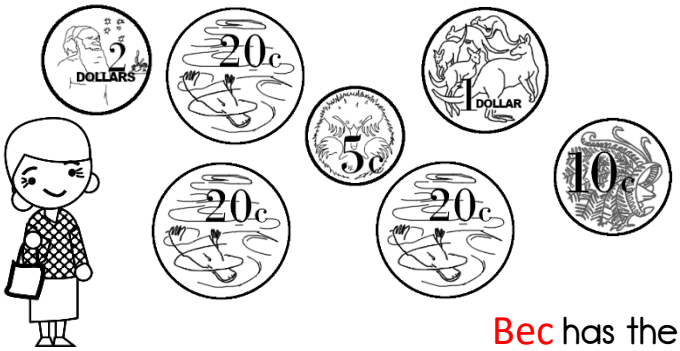

Alex $ 3.70

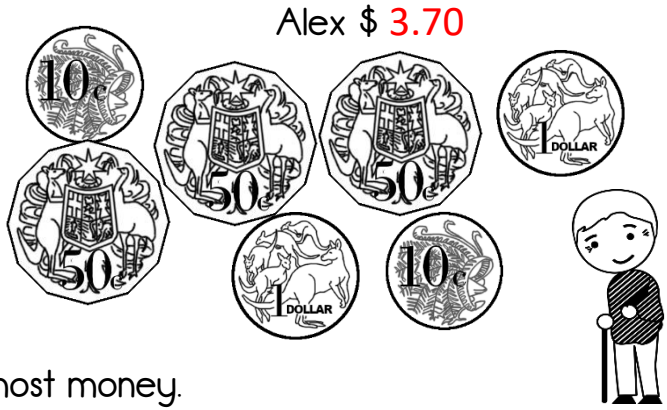

Bec has the most money.

Mick $ 2.55

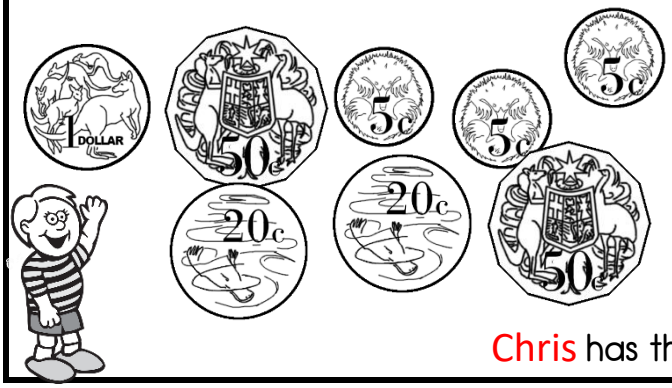

Chris $ 2.95

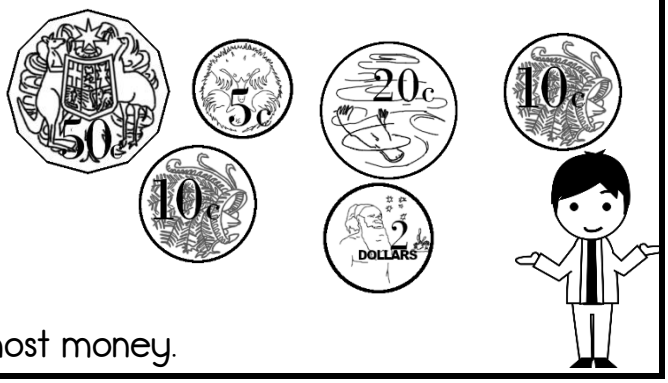

Chris has the most money.

EASYTEACHING.NET