Representing Time on Analogue Clocks

5 Minute Intervals

Draw the hands on the analogue clocks to match the digital times.

4:55

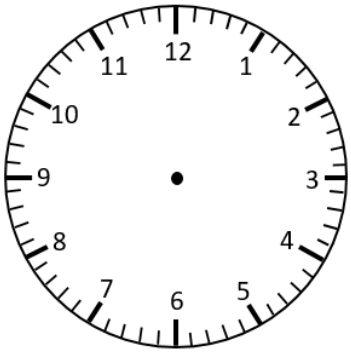

11:25

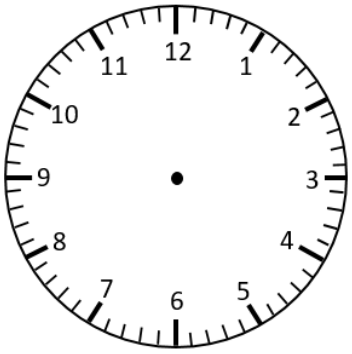

8:50

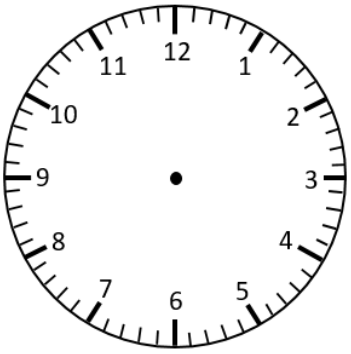

5:10

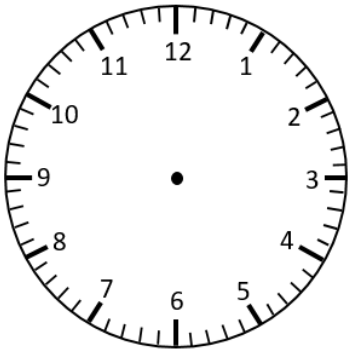

2:20

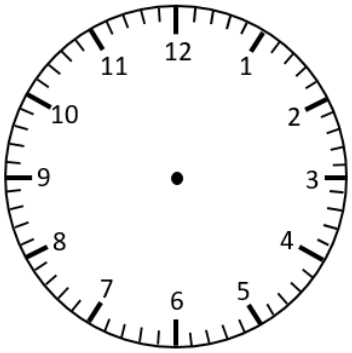

9:35

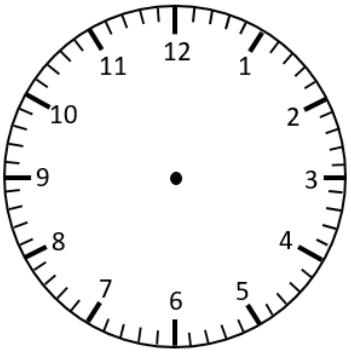

6:40

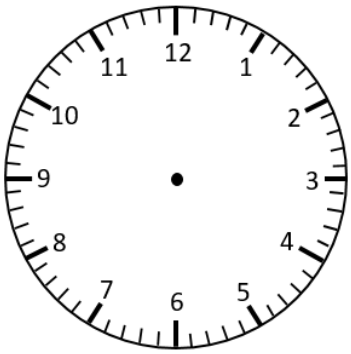

3:50

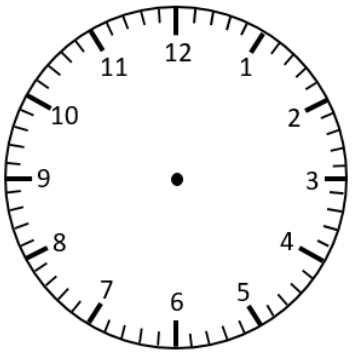

2:10

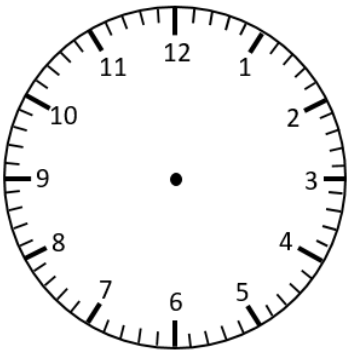

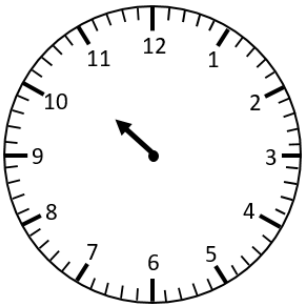

The minute hand is missing. Circle the time the clock is showing.
How do you know?

10:20 or 10:55

EASYTEACHING.NET

Representing Time on Analogue Clocks Answers

5 Minute Intervals

Draw the hands on the analogue clocks to match the digital times.

4:55

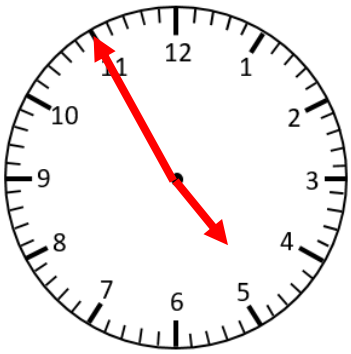

11:25

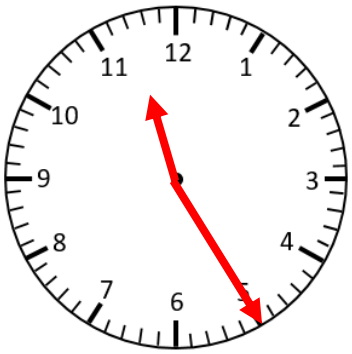

8:50

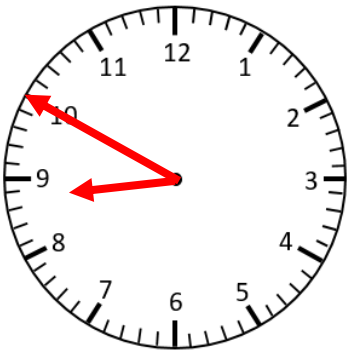

5:10

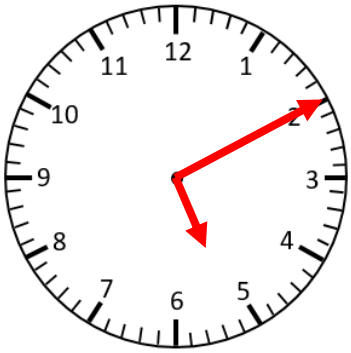

2:20

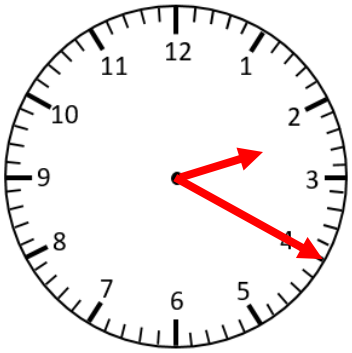

9:35

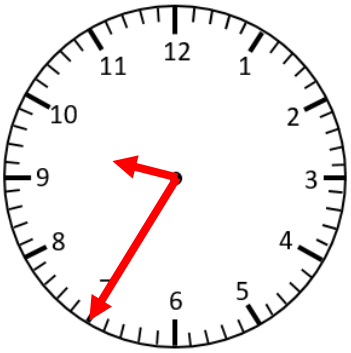

6:40

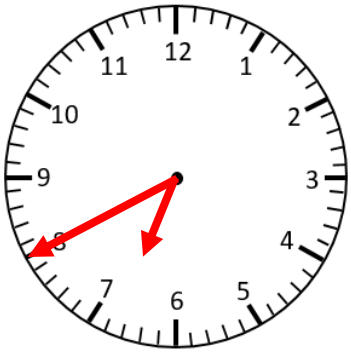

3:50

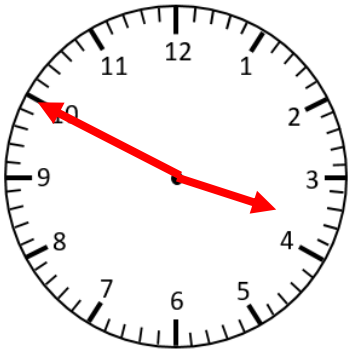

2:10

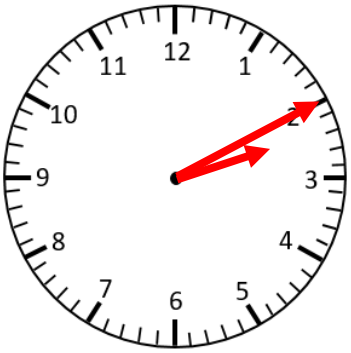

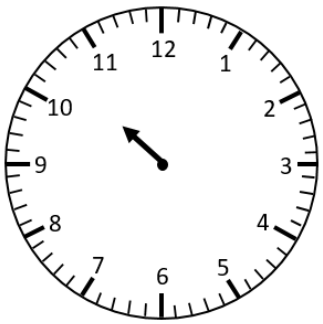

The minute hand is missing. Circle the time the clock is showing.
How do you know?

10:20 or 10:55

EASYTEACHING.NET