Representing Eighths

Represent the given fraction in different ways.

Fraction Circles	Words
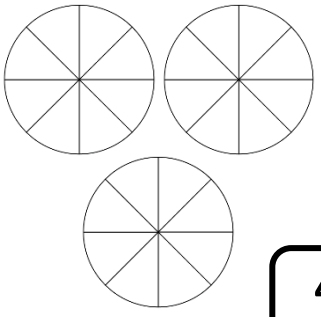	Mixed Number
$\frac{4}{8}$	
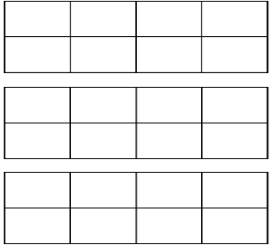	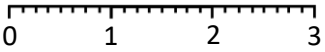

Fraction Circles	Words
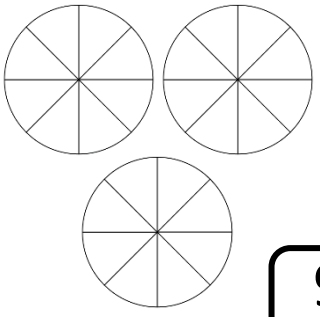	Mixed Number
$\frac{9}{8}$	
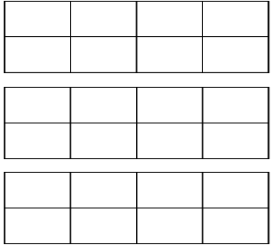	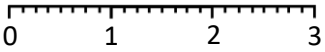

Fraction Circles	Words
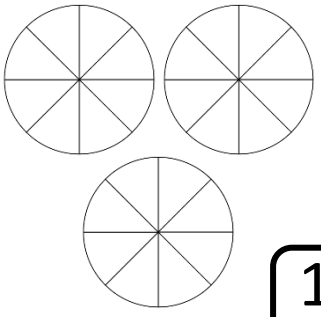	Mixed Number
$\frac{14}{8}$	
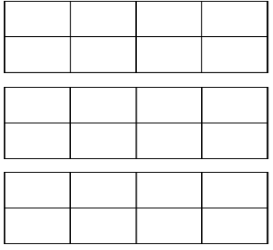	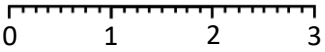

Fraction Circles	Words
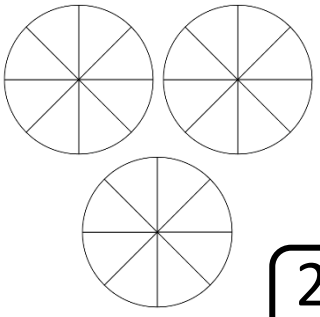	Mixed Number
$\frac{20}{8}$	
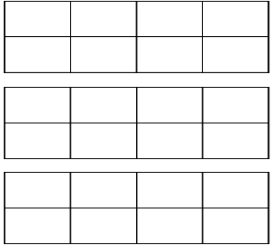	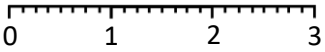

Copyright © www.easyteaching.net