Representing Halves

Represent the given fraction in different ways.

Fraction Circles	Words
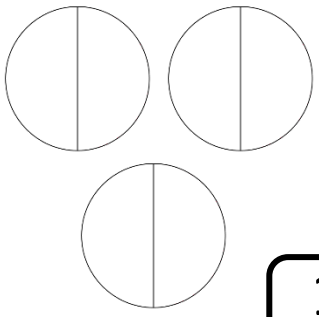	Mixed Number
$\frac{1}{2}$	
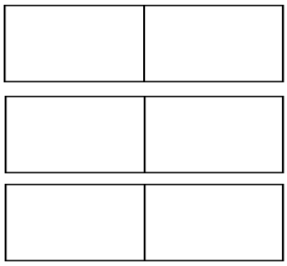	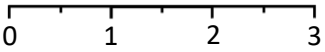

Fraction Circles	Words
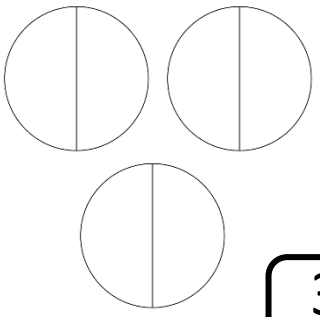	Mixed Number
$\frac{3}{2}$	
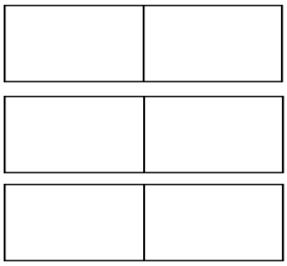	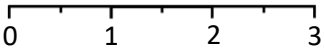

Fraction Circles	Words
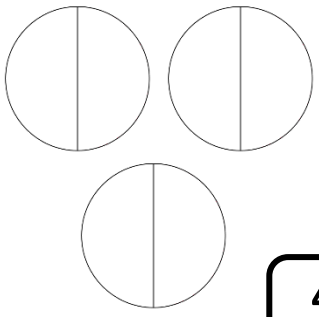	Mixed Number
$\frac{4}{2}$	
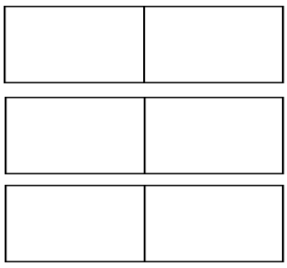	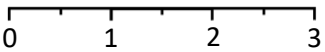

Fraction Circles	Words
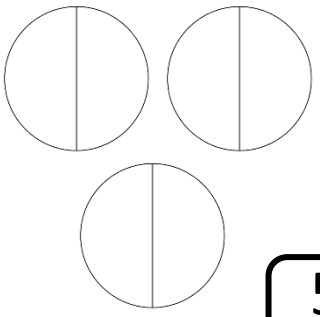	Mixed Number
$\frac{5}{2}$	
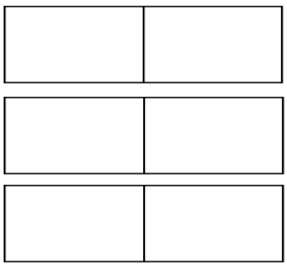	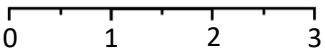

Copyright © www.easyteaching.net