Representing Improper Fractions

Choose 4 fractions and write them in the middle boxes. Represent them in different ways.

Fraction Circles	Words
	Mixed Number
	0 1 2 3

Fraction Circles	Words
	Mixed Number
	0 1 2 3

Fraction Circles	Words
	Mixed Number
	0 1 2 3

Fraction Circles	Words
	Mixed Number
	0 1 2 3

Copyright © www.easyteaching.net