Representing Fractions

Represent the given fraction in different ways.

Fraction Circles	Words
$\frac{3}{4}$	0 — 1

Fraction Circles	Words
$\frac{2}{3}$	0 — 1

Fraction Circles	Words
$\frac{1}{2}$	0 — 1

Fraction Circles	Words
$\frac{6}{8}$	0 — 1

Copyright © www.easyteaching.net