Representing Quarters

Represent the given fraction in different ways.

Fraction Circles	Words
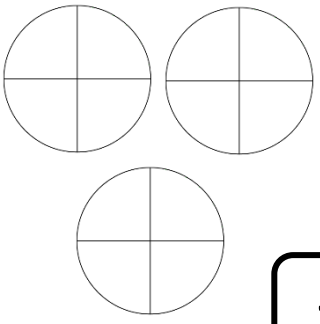	Mixed Number

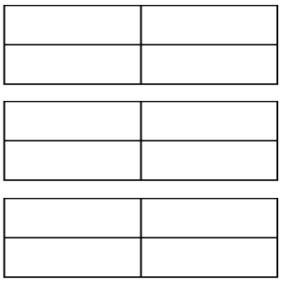

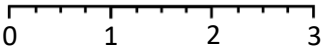

$\frac{3}{4}$

Fraction Circles	Words
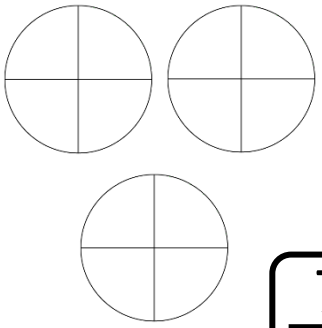	Mixed Number

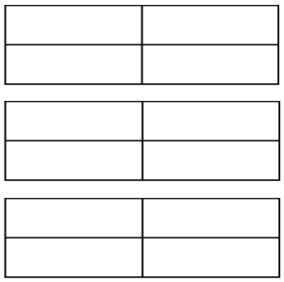

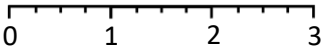

$\frac{7}{4}$

Fraction Circles	Words
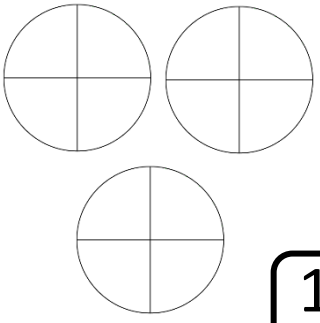	Mixed Number

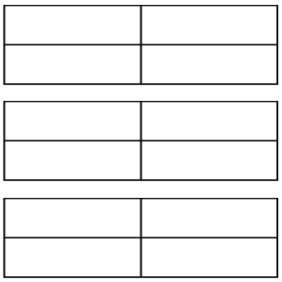

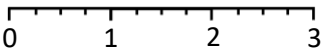

$\frac{10}{4}$

Fraction Circles	Words
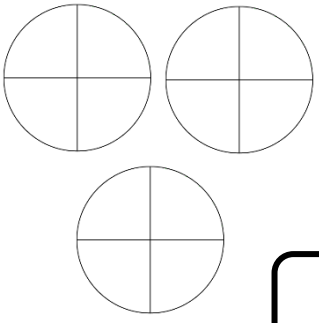	Mixed Number

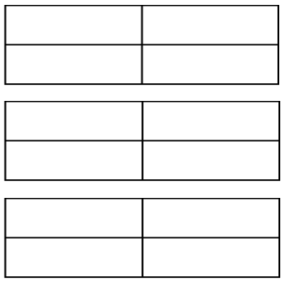

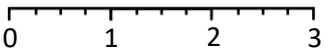

$\frac{5}{4}$

Copyright © www.easyteaching.net