Representing Thirds

Represent the given fraction in different ways.

Fraction Circles	Words
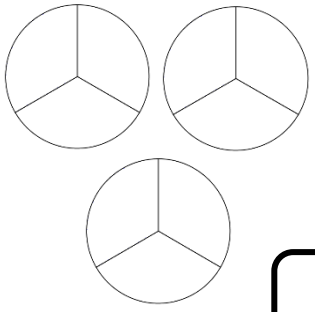	Mixed Number
$\frac{1}{3}$	
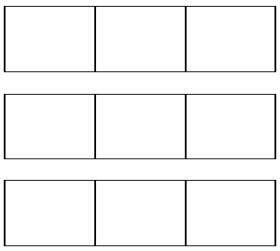	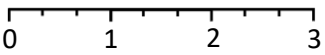

Fraction Circles	Words
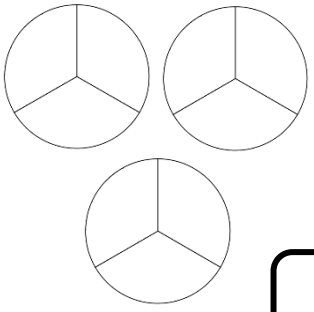	Mixed Number
$\frac{7}{3}$	
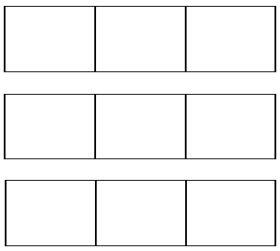	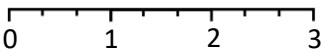

Fraction Circles	Words
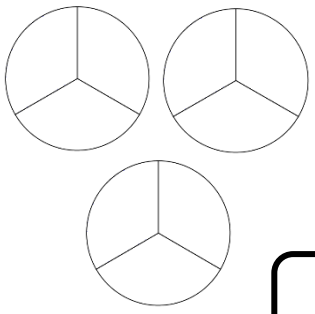	Mixed Number
$\frac{4}{3}$	
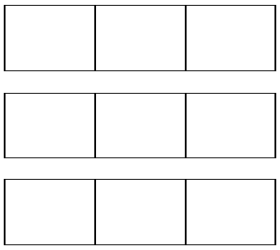	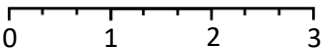

Fraction Circles	Words
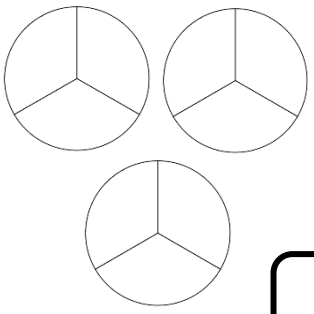	Mixed Number
$\frac{5}{3}$	
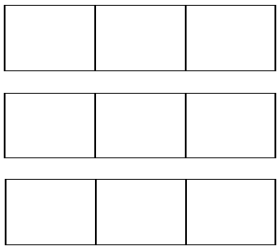	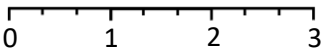

Copyright © www.easyteaching.net