Calculating Perimeter

Perimeter of a Rectangle = Side + Side + Side + Side

Find the perimeter of the following shapes.

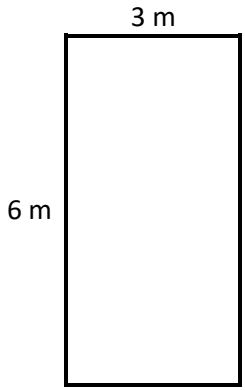

Perimeter = _____ m

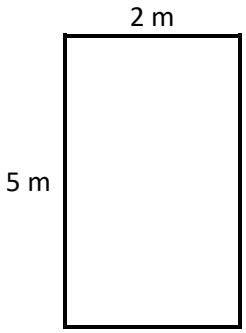

Perimeter = _____ m

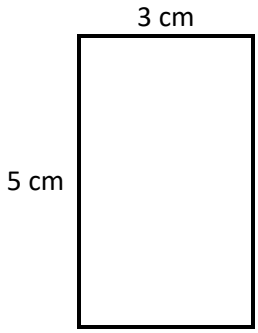

Perimeter = _____ cm

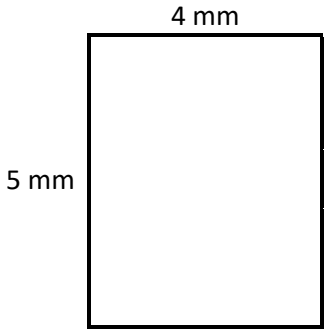

Perimeter = ____ mm

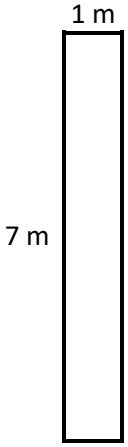

Perimeter = _____ m

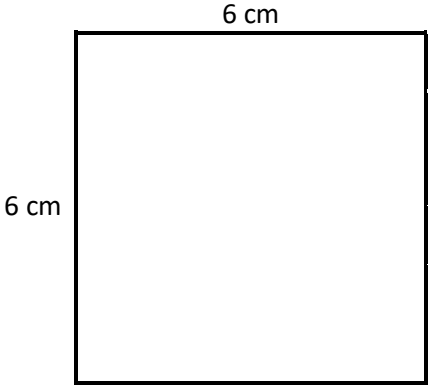

Perimeter = _____ cm

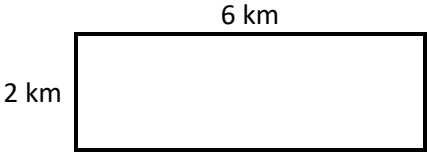

Perimeter = _____ km

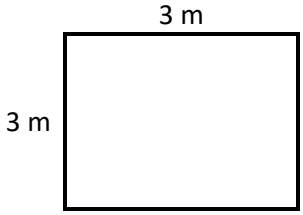

Perimeter = _____ m

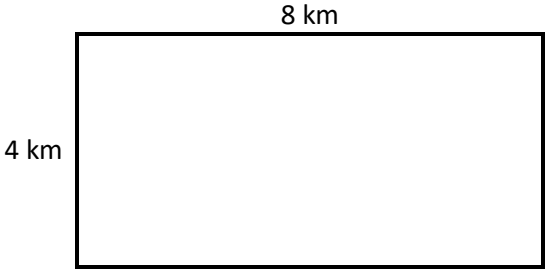

Perimeter = _____ km

Draw a shape with a perimeter of:

a) 10 cm **b)** 8 cm

Copyright © www.easyteaching.net

Calculating Perimeter Answers

Perimeter of a Rectangle = Side + Side + Side + Side

Find the perimeter of the following shapes.

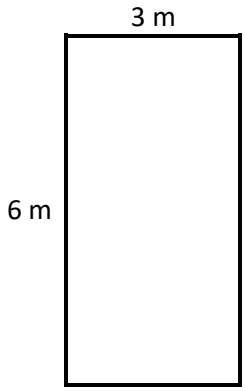

Perimeter = 18 m

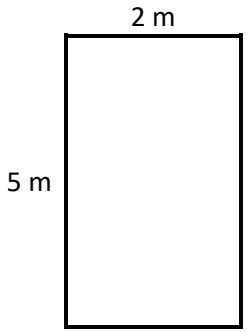

Perimeter = 14 m

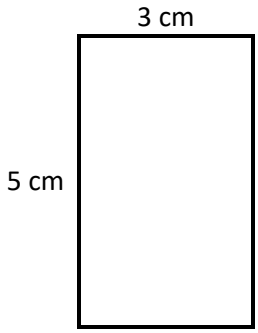

Perimeter = 16 cm

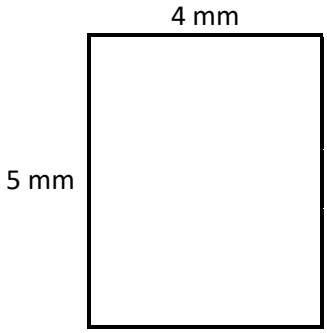

Perimeter = 18 mm

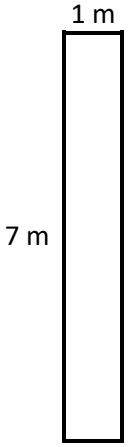

Perimeter = 16 m

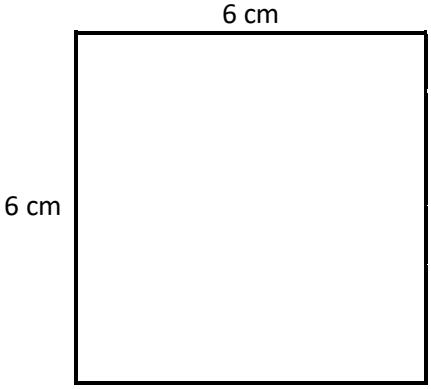

Perimeter = 24 cm

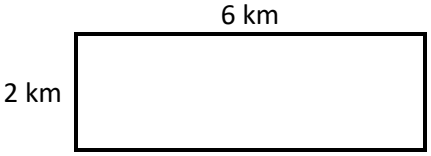

Perimeter = 16 km

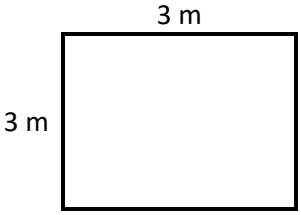

Perimeter = 12 m

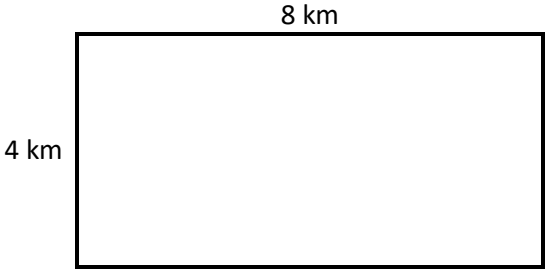

Perimeter = 24 km

Draw a shape with a perimeter of:

a) 10 cm **b)** 8 cm

Copyright © www.easyteaching.net