Representing Time- Analogue, Digital

Half Past

Read the times and represent in **analogue** and **digital** forms.

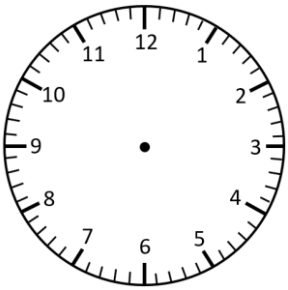

half past 6

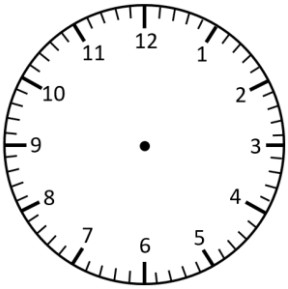

half past 2

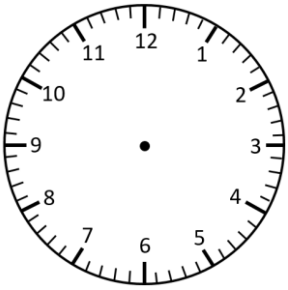

half past 8

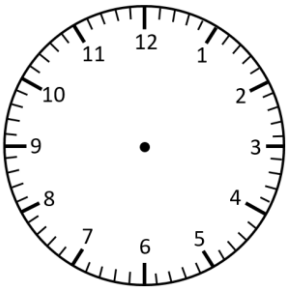

half past 3

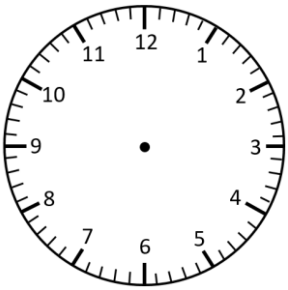

half past 5

Copyright © www.easyteaching.net

Representing Time- Analogue, Digital Answers

Half Past

Read the times and represent in **analogue** and **digital** forms.

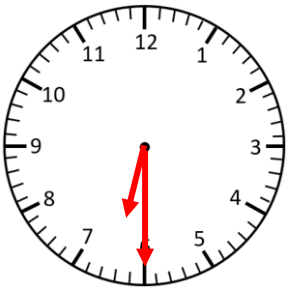

6:30 half past 6

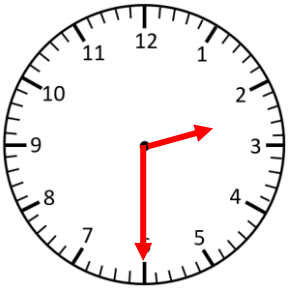

2:30 half past 2

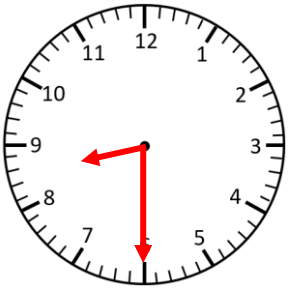

8:30 half past 8

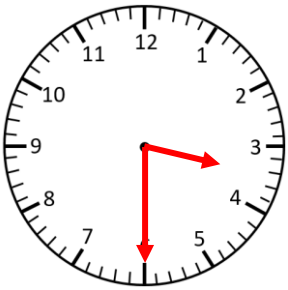

3:30 half past 3

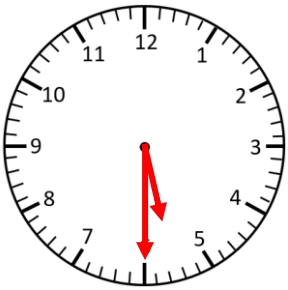

5:30 half past 5

Copyright © www.easyteaching.net