Linking Fractions and Decimals

Fraction	Model	Decimal
$\frac{3}{10}$		
$\frac{7}{10}$		
$\frac{9}{10}$		
$\frac{2}{10}$		
$\frac{\square}{\square}$		0.1
$\frac{\square}{\square}$		0.4

Copyright © www.easyteaching.net

Linking Fractions and Decimals Answers

Fraction	Model	Decimal
$\frac{3}{10}$	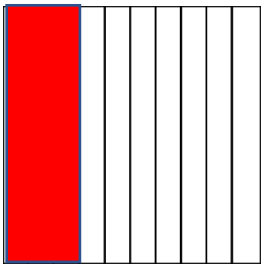	0.3
$\frac{7}{10}$	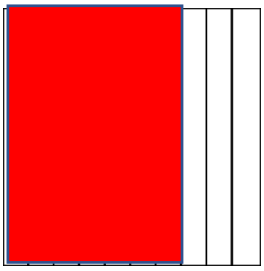	0.7
$\frac{9}{10}$	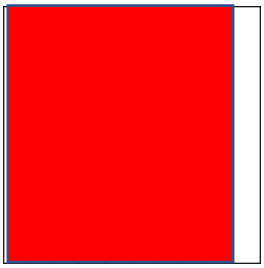	0.9
$\frac{2}{10}$	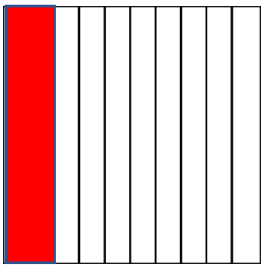	0.2
1/10	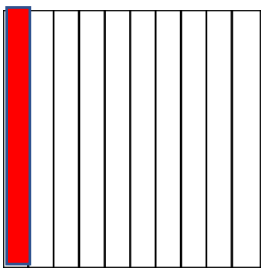	0.1
4/10	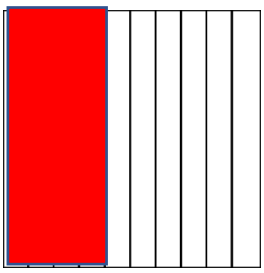	0.4

Copyright © www.easyteaching.net