Naming Fractions

Write the name of each fraction in words.

a.

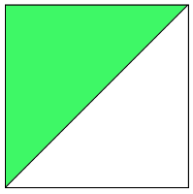

_____

b.

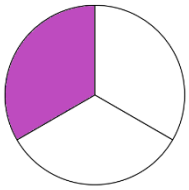

_____

c.

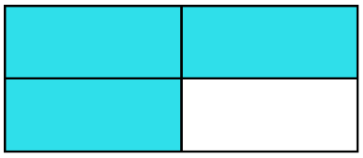

_____

d.

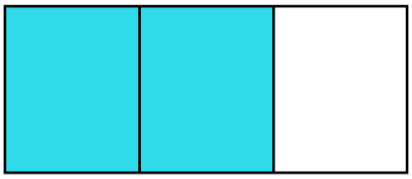

_____

e.

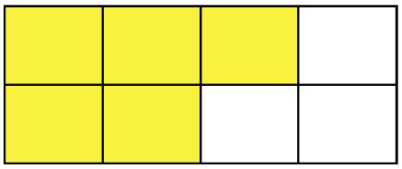

_____

f.

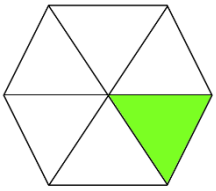

_____

g.

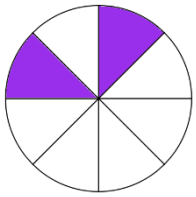

_____

h.

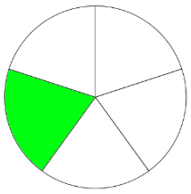

_____

i.

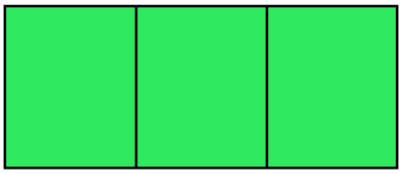

_____

j.

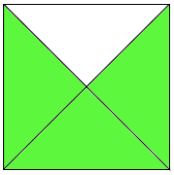

_____

k.

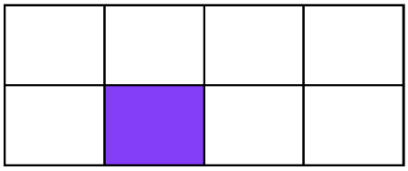

_____

l.

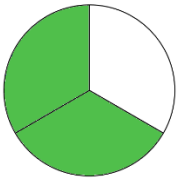

_____

m.

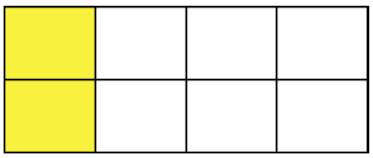

_____

n.

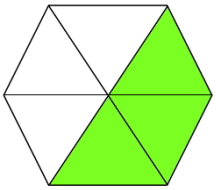

_____

o.

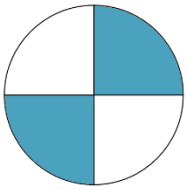

_____

Copyright © www.easyteaching.net

Naming Fractions Answers

Write the name of each fraction in words.

a.

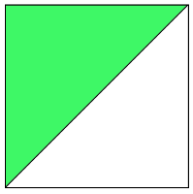

one half

b.

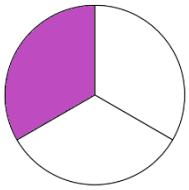

one third

c.

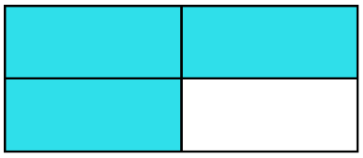

three quarters

d.

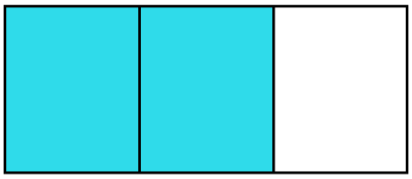

two thirds

e.

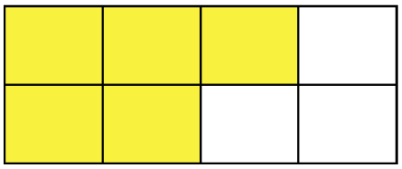

five eighths

f.

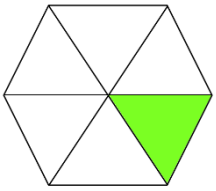

one sixth

g.

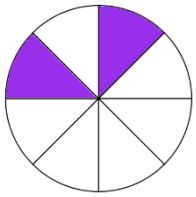

two eighths

h.

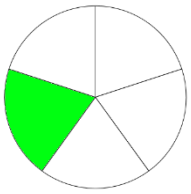

one sixth

i.

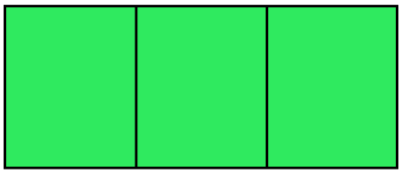

three thirds

j.

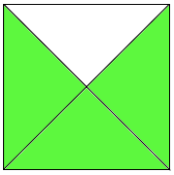

three quarters

k.

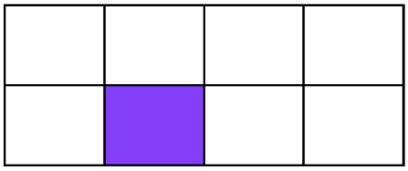

one eighth

l.

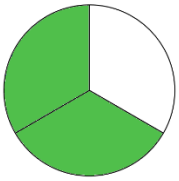

two thirds

m.

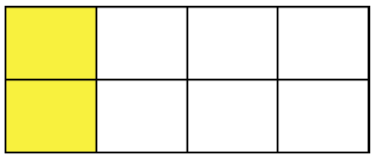

two eighths

n.

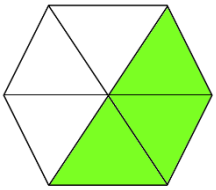

three sixths

o.

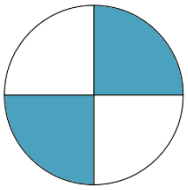

two quarters

Copyright © www.easyteaching.net