Comparing Fractions

The baby monsters are having a pizza eating competition.
Cut and paste the pizzas to work out which monsters ate the most!

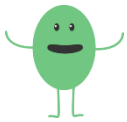

VS

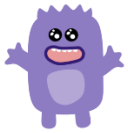

Angie ate $\frac{1}{2}$ of a pizza.

Rex ate $\frac{1}{4}$ of a pizza.

_____ ate the most pizza

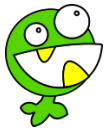

VS

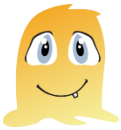

Scar ate $\frac{7}{8}$ of a pizza.

Pearl ate $\frac{3}{4}$ of a pizza.

_____ ate the most pizza

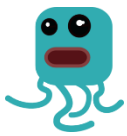

VS

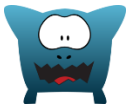

Tenty ate $\frac{2}{4}$ of a pizza.

Rio ate $\frac{6}{8}$ of a pizza.

_____ ate the most pizza

Medals were awarded to monsters according to how much they ate.
Show which monsters won which medals.

More than half	Exactly half	Less than half
Gold	Silver	Bronze
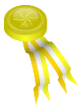	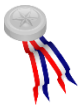	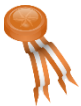

Copyright © www.easyteaching.net

Comparing Fractions

Cut out the pizzas for the competition!

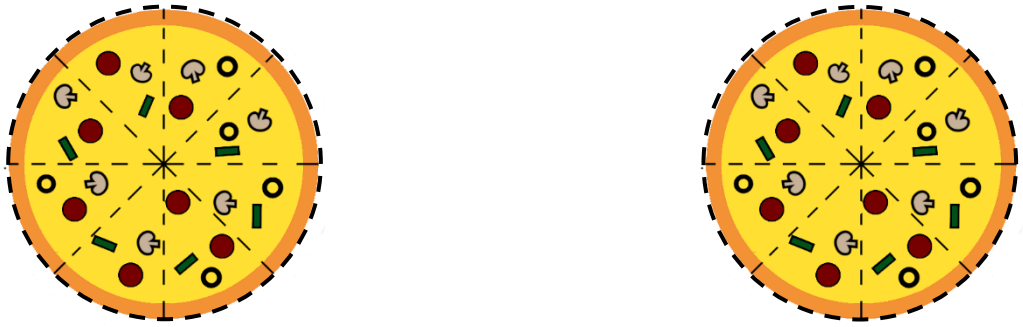

Eighths

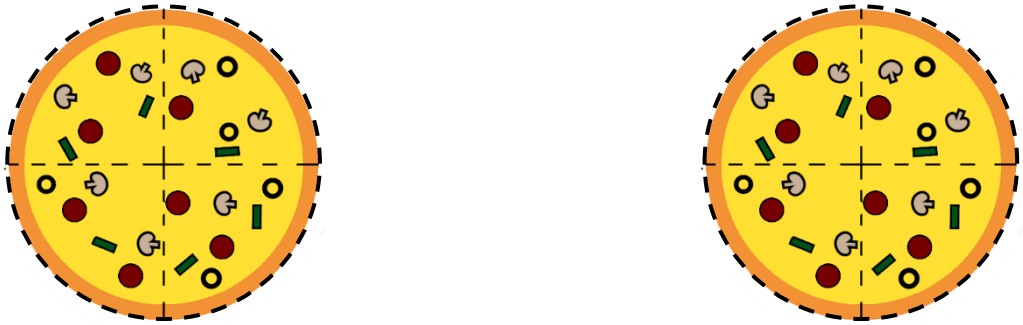

Quarters

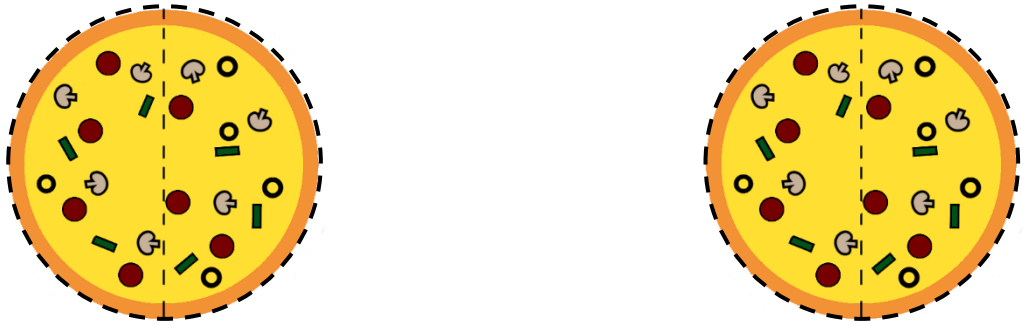

Halves

Copyright © www.easyteaching.net

Comparing Fractions

Cut out the pizzas for the competition!

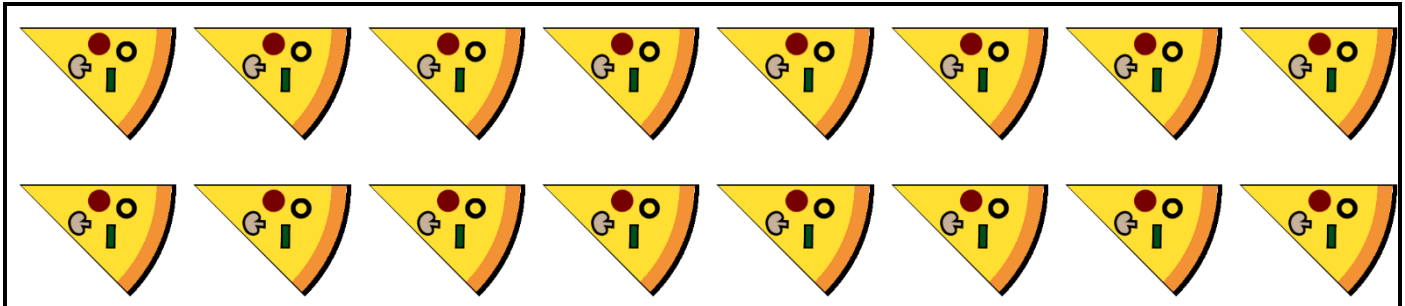

Eighths

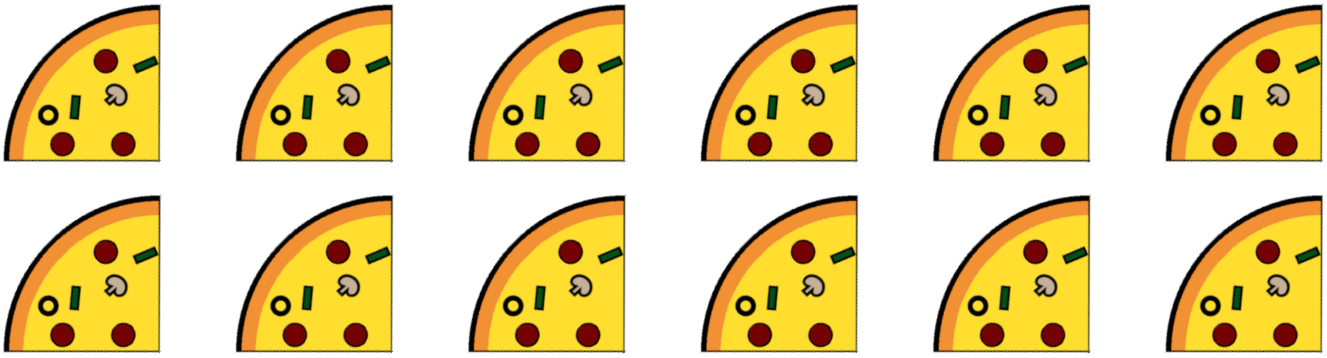

Quarters

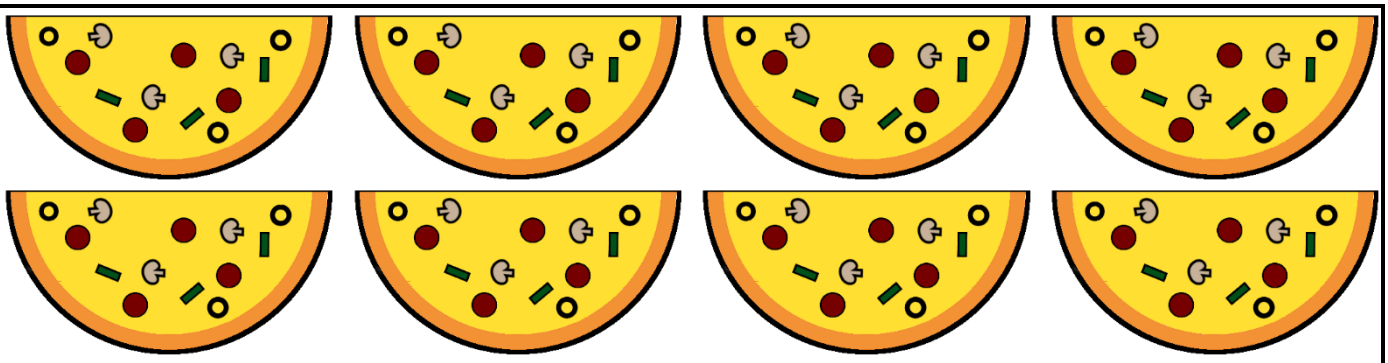

Halves

Copyright © www.easyteaching.net

Comparing Fractions Answers

The baby monsters are having a pizza eating competition.
Cut and paste the pizzas to work out which monsters ate the most!

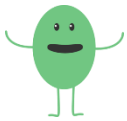

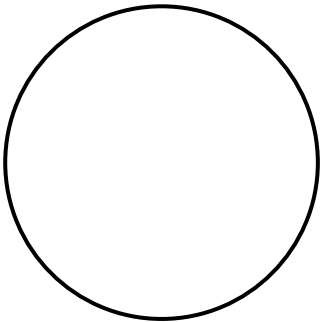

VS

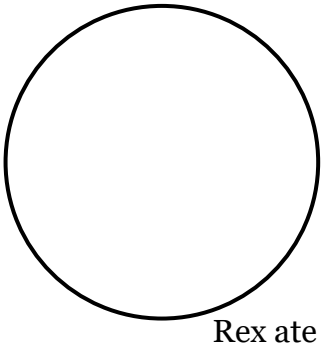

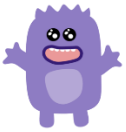

Angie ate $\frac{1}{2}$ of a pizza.

Rex ate $\frac{1}{4}$ of a pizza.

Angie ate the most pizza

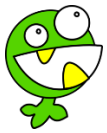

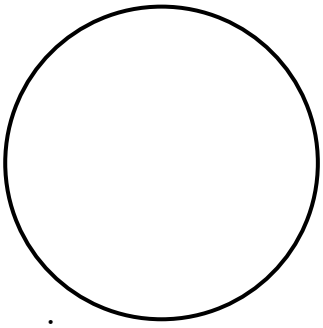

VS

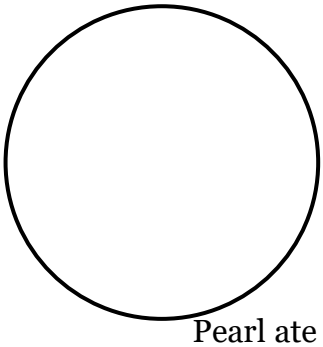

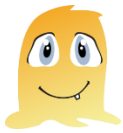

Scar ate $\frac{7}{8}$ of a pizza.

Pearl ate $\frac{3}{4}$ of a pizza.

Scar ate the most pizza

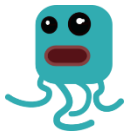

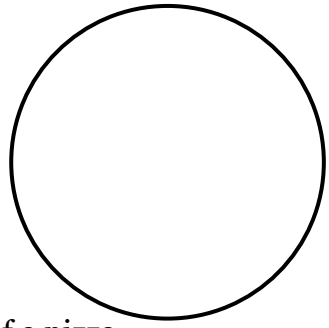

VS

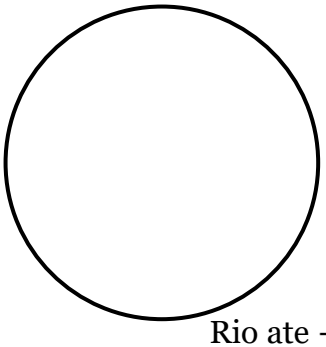

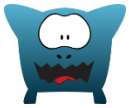

Tenty ate $\frac{2}{4}$ of a pizza.

Rio ate $\frac{6}{8}$ of a pizza.

Rio ate the most pizza

Medals were awarded to monsters according to how much they ate.
Show which monsters won which medals.

More than half Gold	Exactly half Silver	Less than half Bronze
Rio Pearl Scar	Tenty Angie	Rex
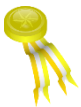	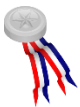	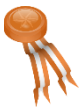

Copyright © www.easyteaching.net