Symmetry

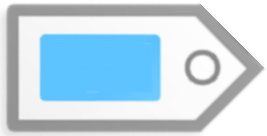

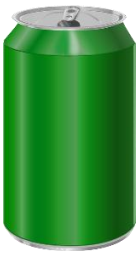

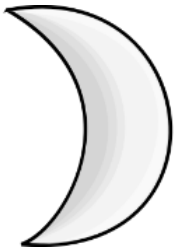

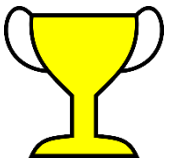

The following shapes have one line of symmetry. Show where it is using a dotted line.

The following shapes have more than one line of symmetry.
Show where they are using dotted lines.

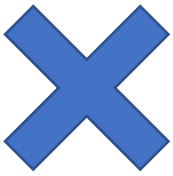
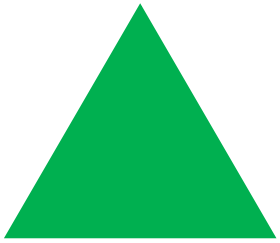
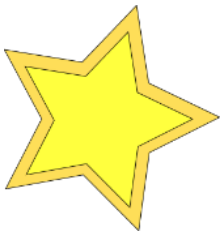
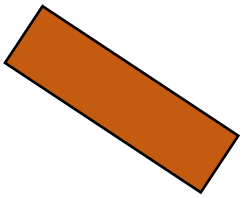

Finish drawing the following symmetrical shapes!

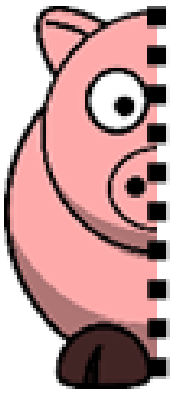
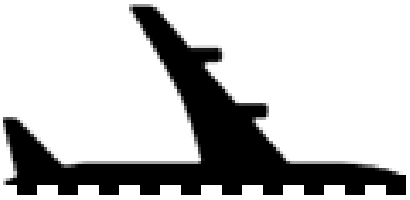
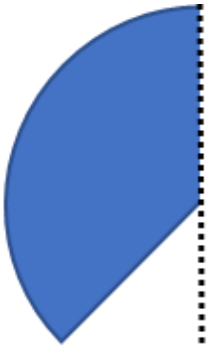

Draw your own symmetrical shape!

Copyright © www.easyteaching.net

Symmetry Answers

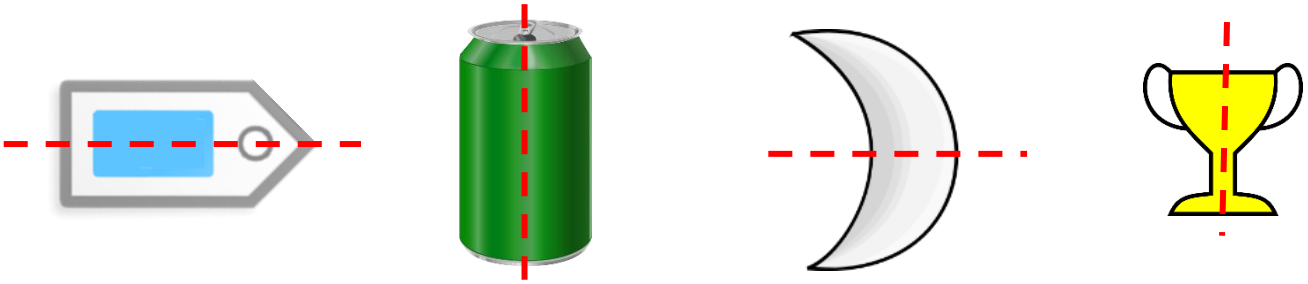

The following shapes have one line of symmetry. Show where it is using a dotted line.

The following shapes have more than one line of symmetry.
Show where they are using dotted lines.

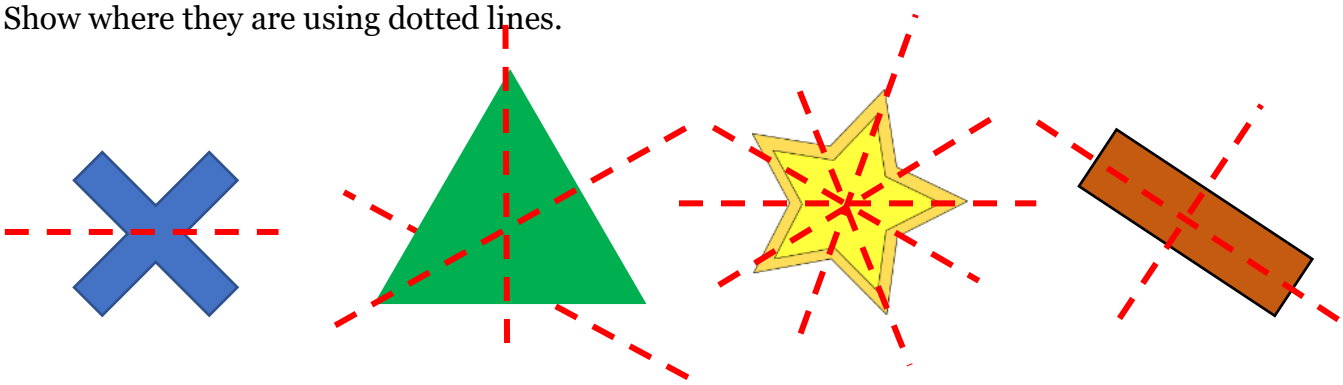

Finish drawing the following symmetrical shapes!

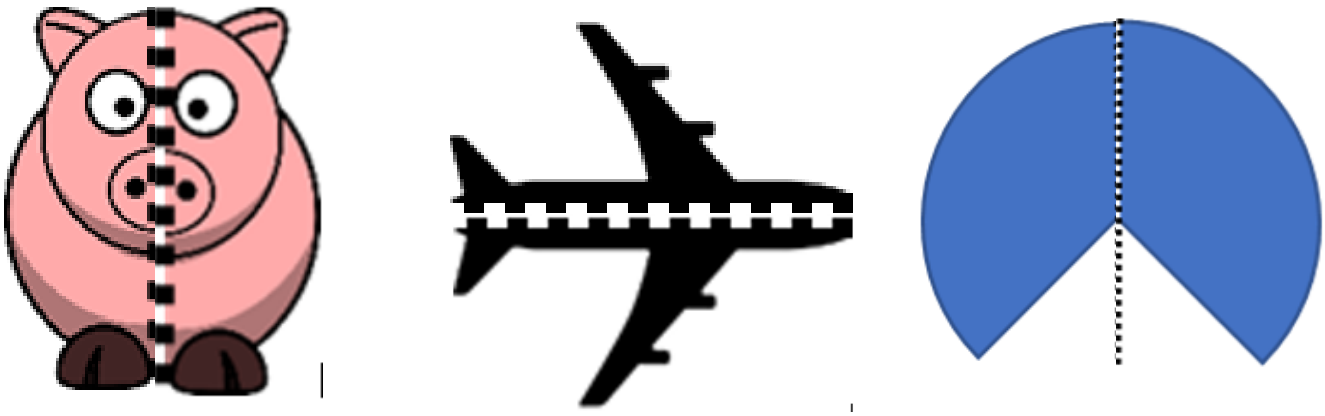

Draw your own symmetrical shape!

Copyright © www.easyteaching.net