Symmetry

Draw lines of symmetry on the following shapes.
Remember:

- Some shapes have more than one line of symmetry
- Not all the shapes are symmetrical

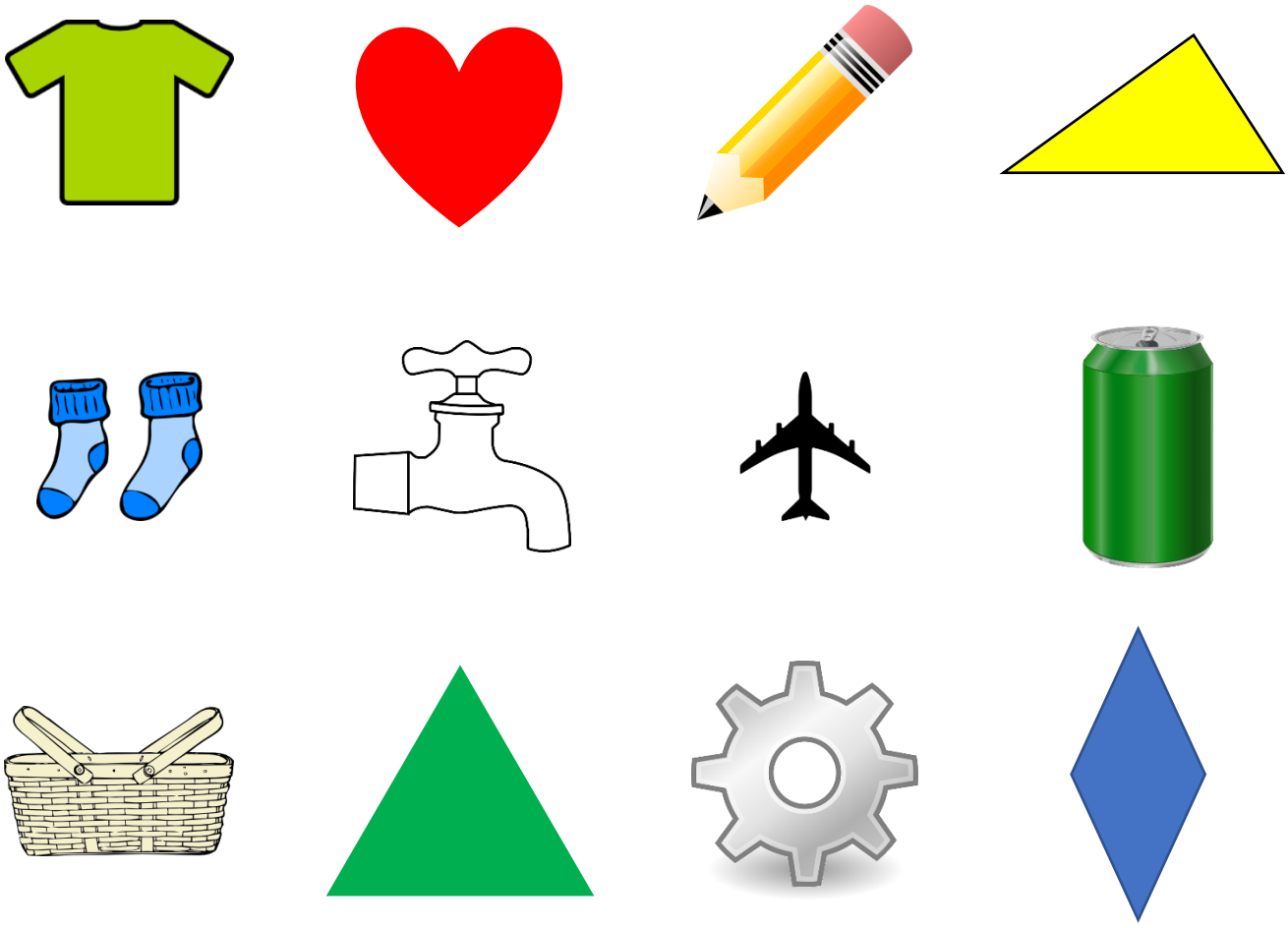

Finish drawing the following symmetrical shapes!

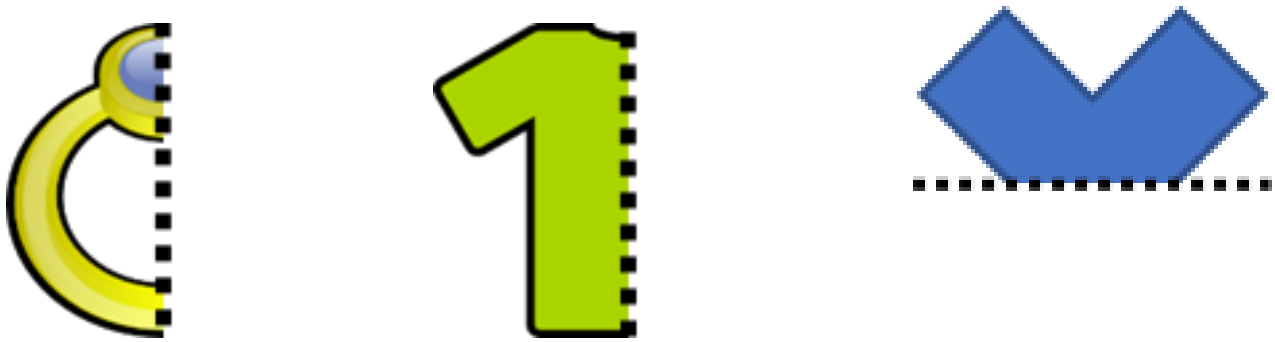

Copyright © www.easyteaching.net

Symmetry Answers

Draw lines of symmetry on the following shapes.
Remember:

- Some shapes have more than one line of symmetry
- Not all the shapes are symmetrical

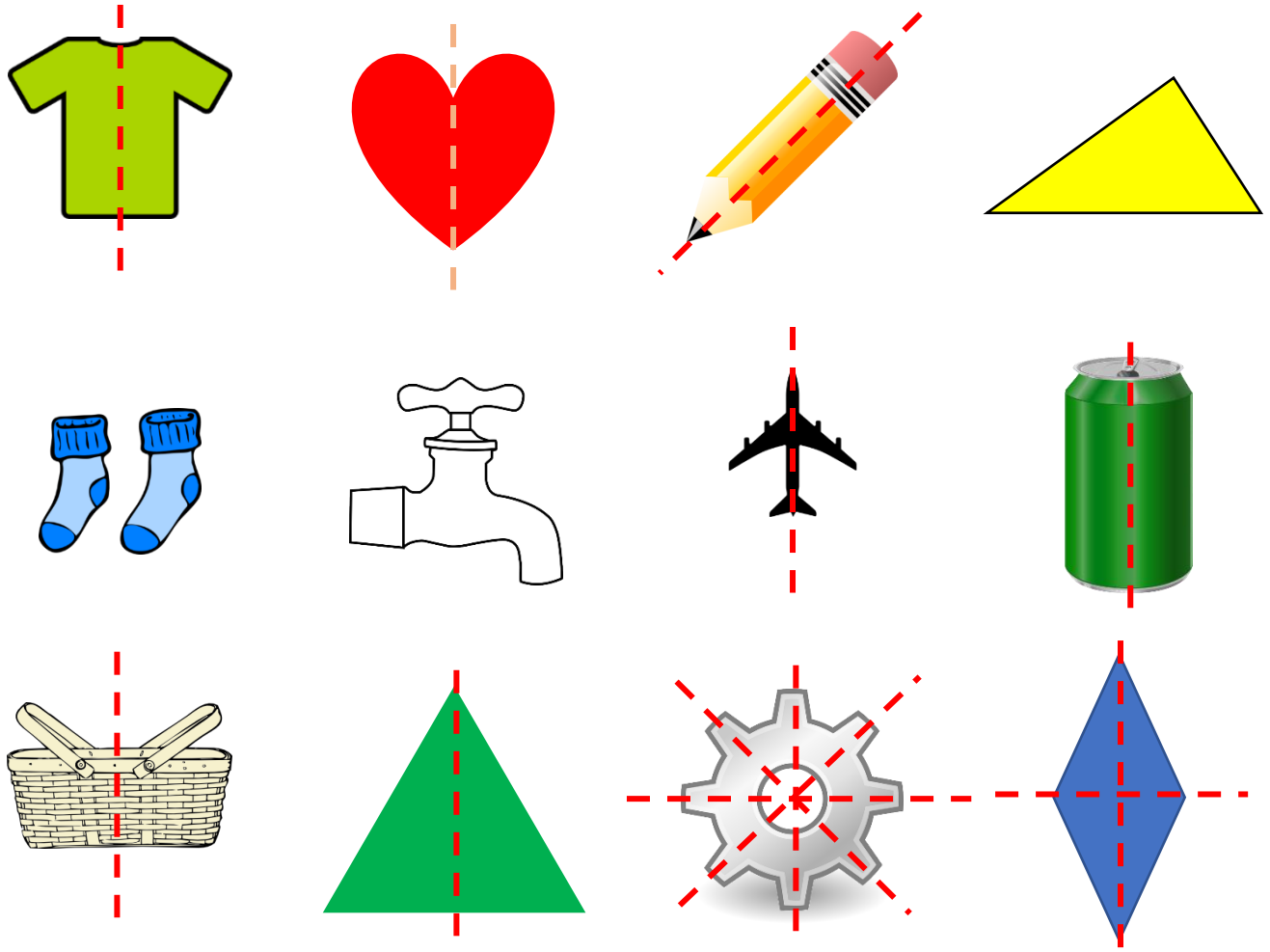

Finish drawing the following symmetrical shapes!

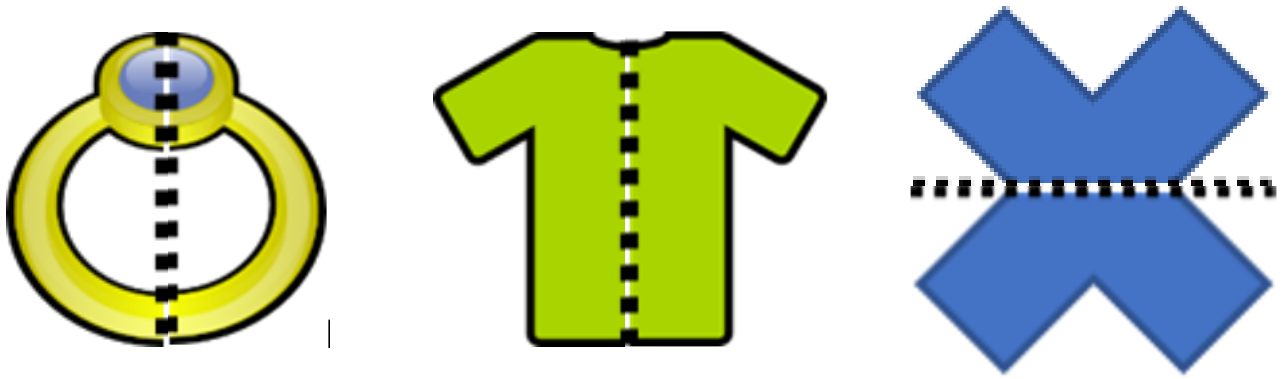

Copyright © www.easyteaching.net