Representing Improper Fractions and Mixed Numbers

Complete the table by representing the fractions in different ways.

Fraction Model	Improper Fraction	Mixed Number
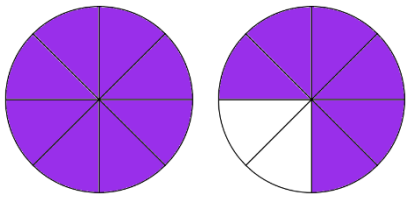		
		$1\frac{1}{4}$
	$\frac{5}{2}$	
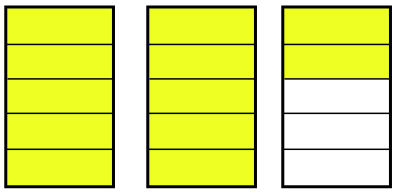		
	$\frac{4}{3}$	
		$1\frac{2}{4}$
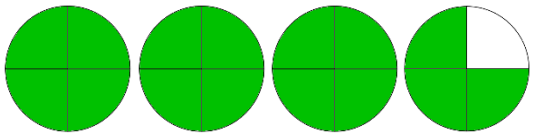		

Copyright © www.easyteaching.net

Representing Improper Fractions and Mixed Numbers Answers

Complete the table by representing the fractions in different ways.

Fraction Model	Improper Fraction	Mixed Number
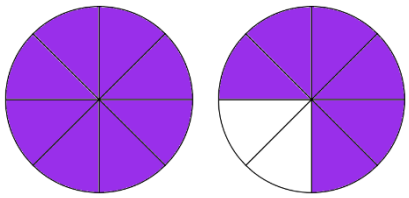	14/8	1 6/8
	5/4	$1\frac{1}{4}$
	$\frac{5}{2}$	2 1/2
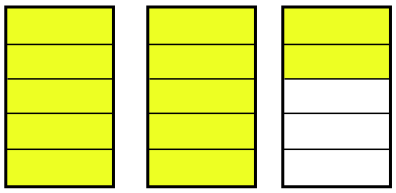	12/5	2 2/5
	$\frac{4}{3}$	1 1/3
	6/4	$1\frac{2}{4}$
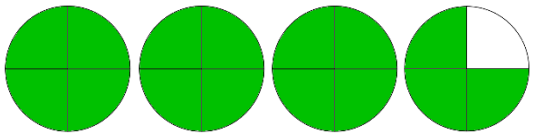	15/4	3 3/4

Copyright © www.easyteaching.net