Flips, Slides and Turns

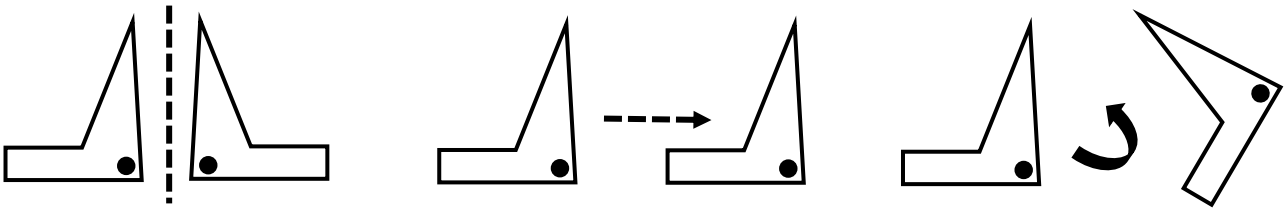

Flip Slide Turn

Show how the following shapes have moved by circling 'flip', 'slide' or 'turn'.

Start	Finish			
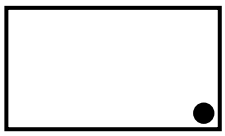	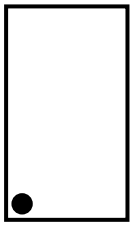	flip	slide	turn
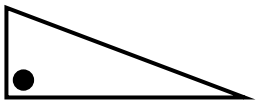	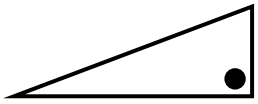	flip	slide	turn
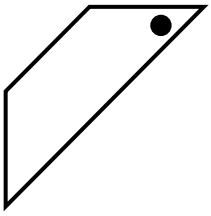	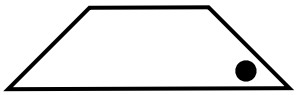	flip	slide	turn
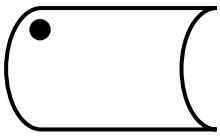	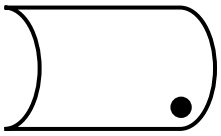	flip	slide	turn
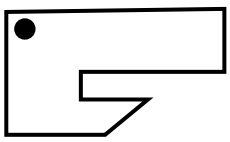	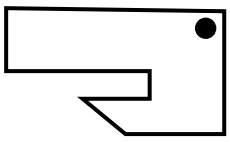	flip	slide	turn
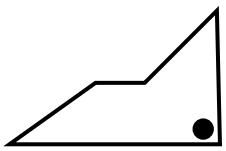	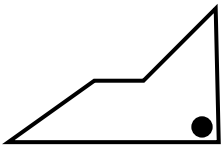	flip	slide	turn
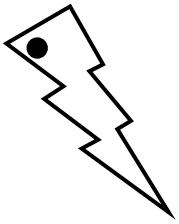	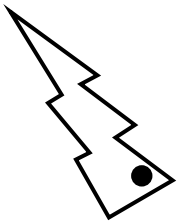	flip	slide	turn

Copyright © www.easyteaching.net

Flips, Slides and Turns Answers

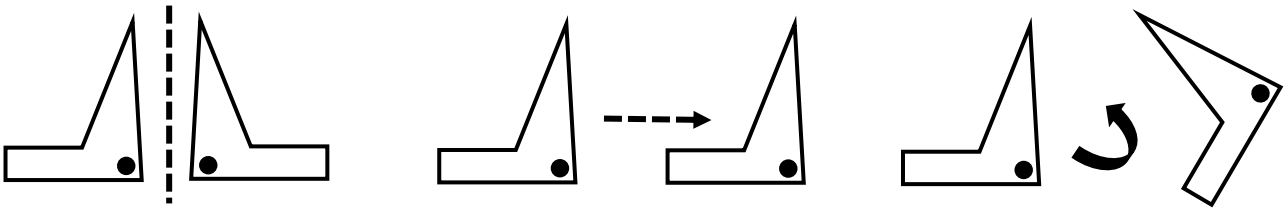

Flip Slide Turn

Show how the following shapes have moved by circling 'flip', 'slide' or 'turn'.

Start **Finish**

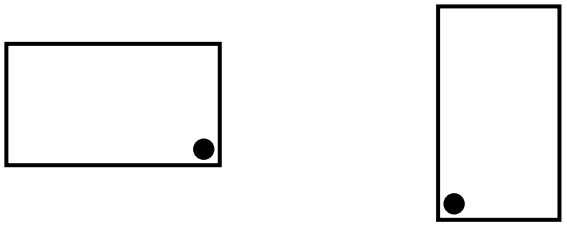

flip slide **turn**

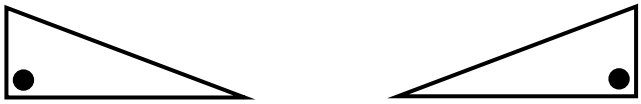

flip slide turn

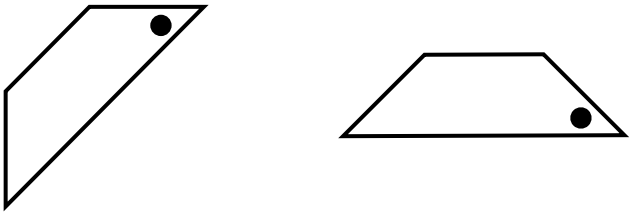

flip slide **turn**

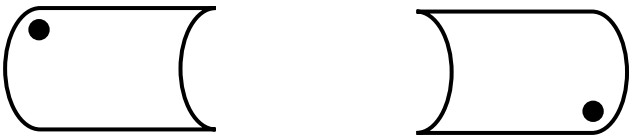

flip slide **turn**

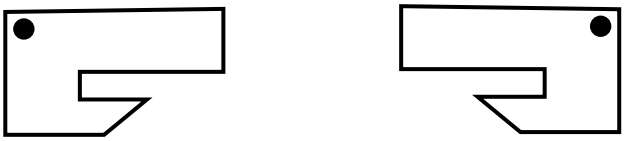

flip slide turn

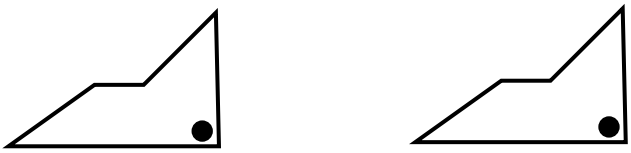

flip **slide** turn

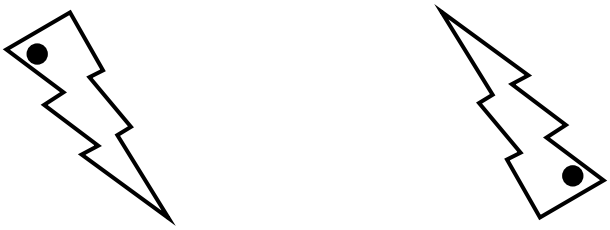

flip slide **turn**

Copyright © www.easyteaching.net