Card 1

Making Shapes

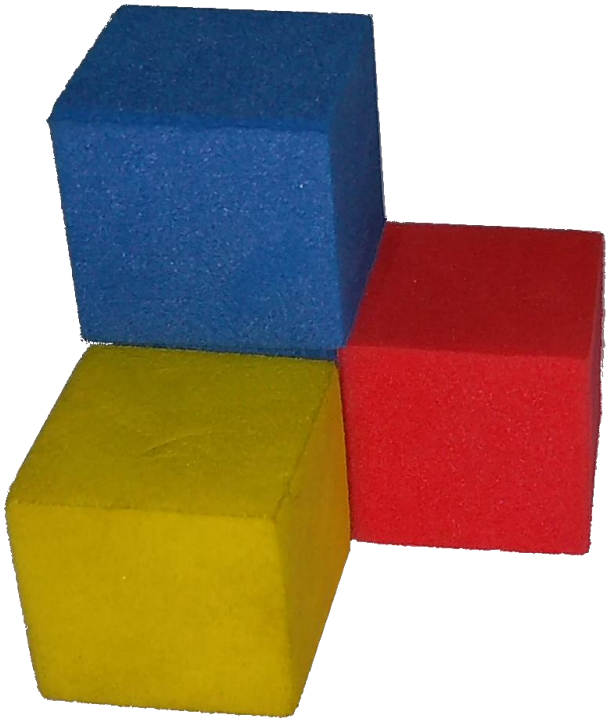

THINK:

How many cubes would it take to make this shape?
Don't forget the blocks you can't see!

DO:

Use cubes to make this shape.
Count the number of cubes. Were you right?

Copyright © www.easyteaching.net

Card 2

Making Shapes

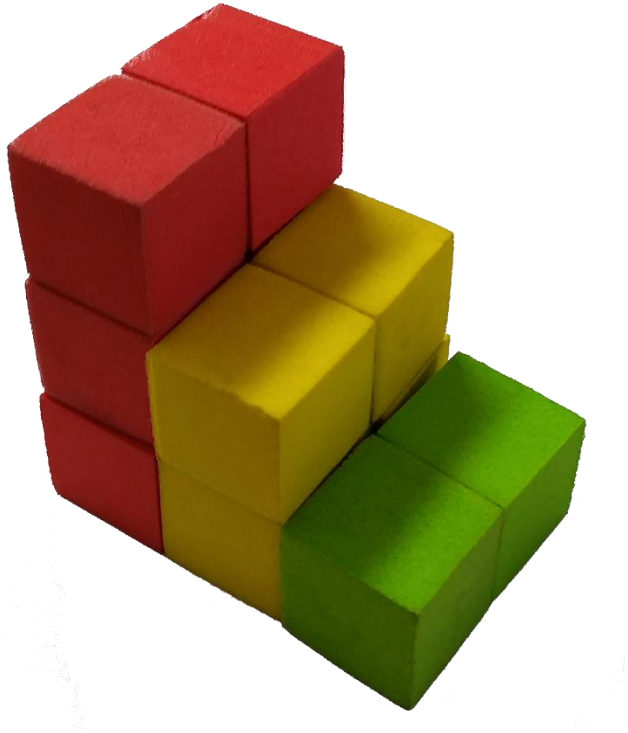

THINK:

How many cubes would it take to make this shape?
Don't forget the blocks you can't see!

DO:

Use cubes to make this shape.
Count the number of cubes. Were you right?

Copyright © www.easyteaching.net

Card 3

Making Shapes

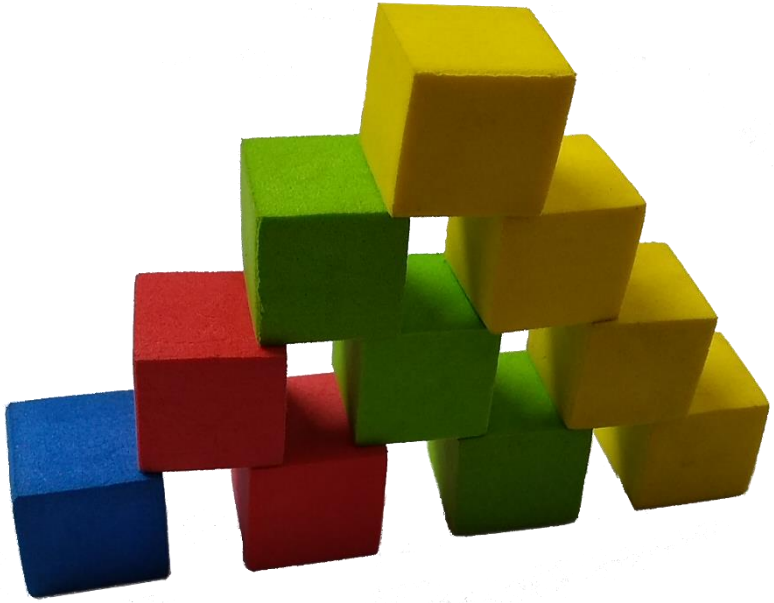

THINK:
How many cubes would it take to make this shape?

DO:
Use cubes to make this shape.
Count the number of cubes. Were you right?

Copyright © www.easyteaching.net

Card 4

Making Shapes

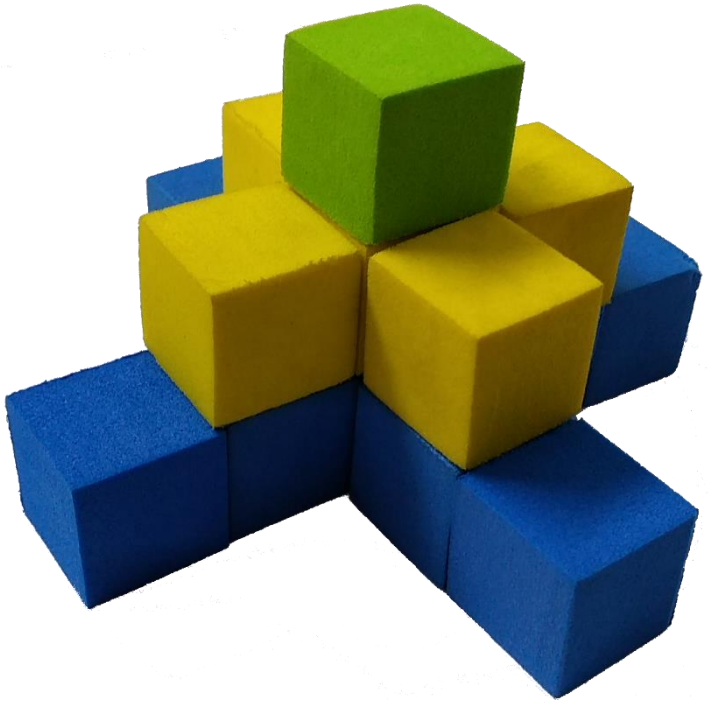

THINK:

How many cubes would it take to make this shape?
Don't forget the blocks you can't see!

DO:

Use cubes to make this shape.
Count the number of cubes. Were you right?

Copyright © www.easyteaching.net

Card 5

Making Shapes

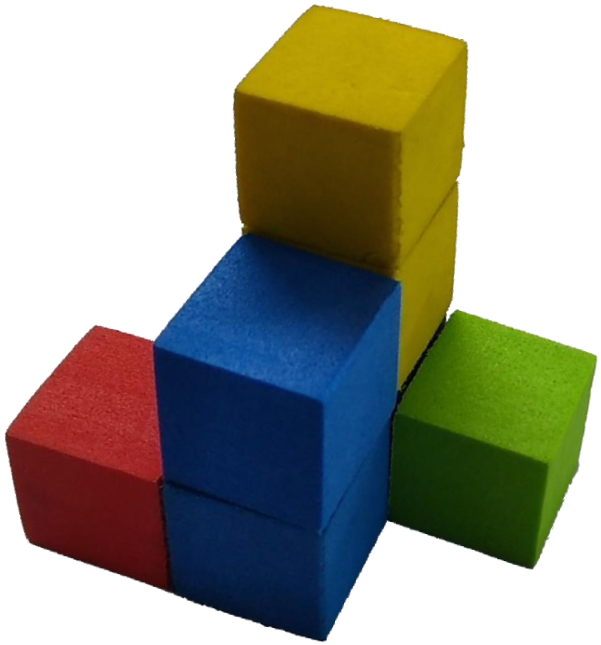

THINK:

How many cubes would it take to make this shape?
Don't forget the blocks you can't see!

DO:

Use cubes to make this shape.
Count the number of cubes. Were you right?

Copyright © www.easyteaching.net

Card 6

Making Shapes

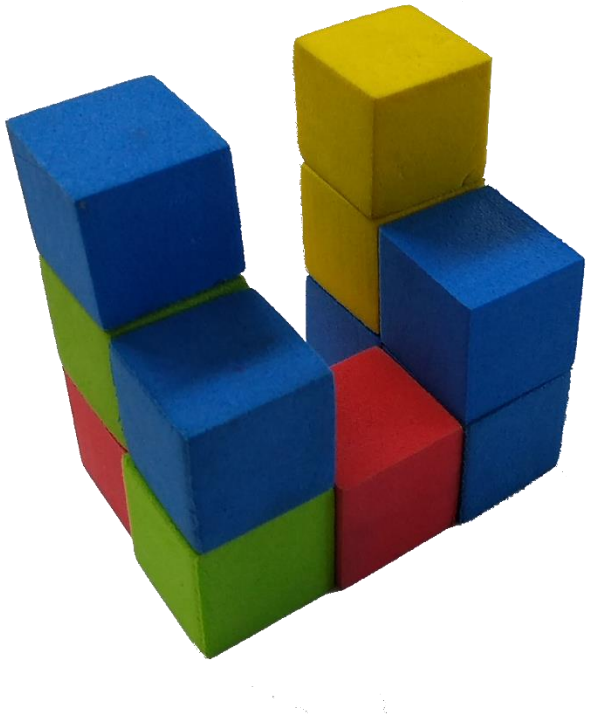

THINK:
How many cubes would it take to make this shape?

DO:
Use cubes to make this shape.
Count the number of cubes. Were you right?

Copyright © www.easyteaching.net

Card 7

Making Shapes

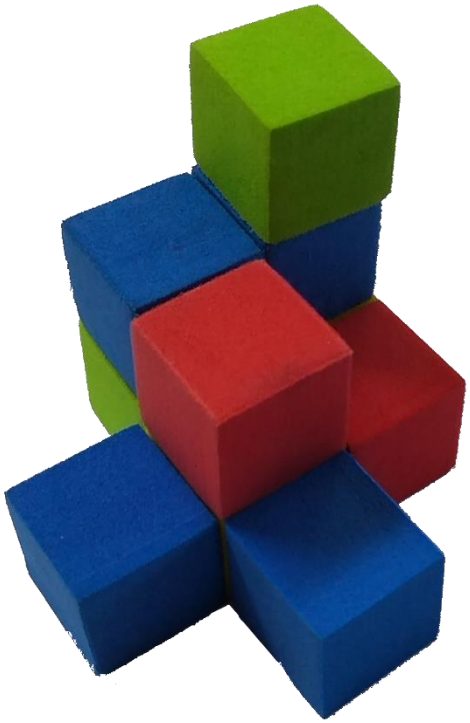

THINK:

How many cubes would it take to make this shape?
Don't forget the blocks you can't see!

DO:

Use cubes to make this shape.
Count the number of cubes. Were you right?

Copyright © www.easyteaching.net

Card 8

Making Shapes

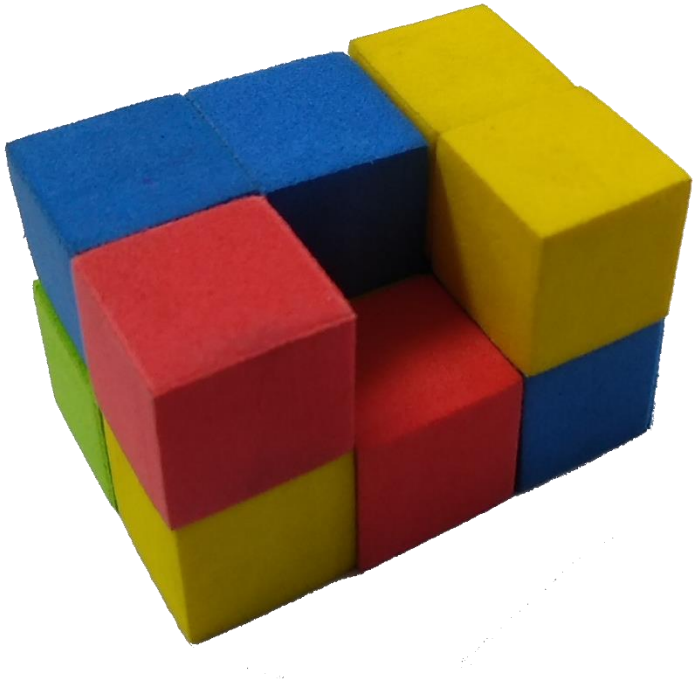

THINK:

How many cubes would it take to make this shape?
Don't forget the blocks you can't see!

DO:

Use cubes to make this shape.
Count the number of cubes. Were you right?

Copyright © www.easyteaching.net

Card 9

Making Shapes

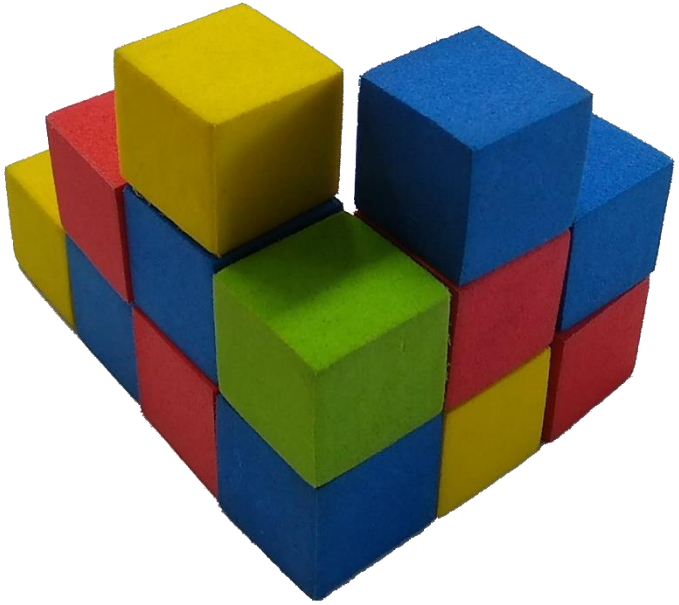

THINK:
How many cubes would it take to make this shape?

DO:
Use cubes to make this shape. Count the number of cubes. Were you right?

Copyright © www.easyteaching.net

Card 10

Making Shapes

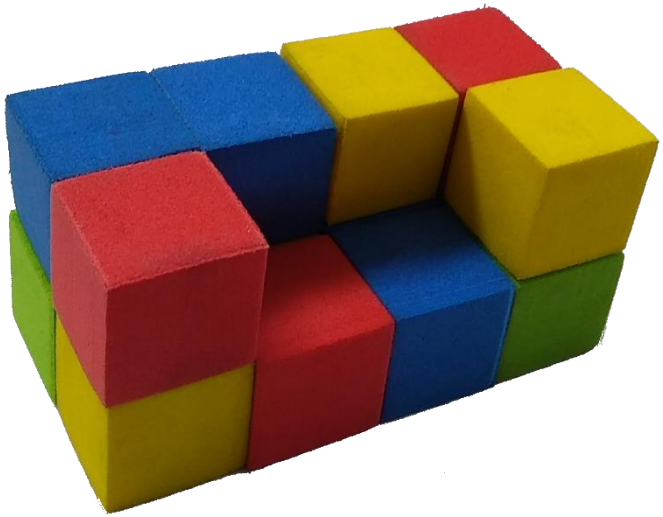

THINK:

How many cubes would it take to make this shape?
Don't forget the blocks you can't see!

DO:

Use cubes to make this shape.
Count the number of cubes. Were you right?

Copyright © www.easyteaching.net

Card 11

Making Shapes

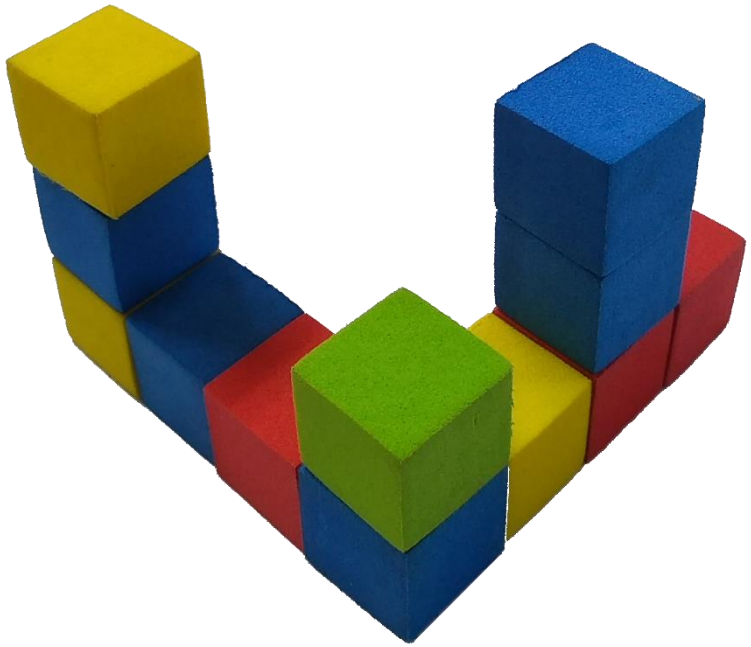

THINK:
How many cubes would it take to make this shape?

DO:
Use cubes to make this shape.
Count the number of cubes. Were you right?

Copyright © www.easyteaching.net

Card 12

Making Shapes

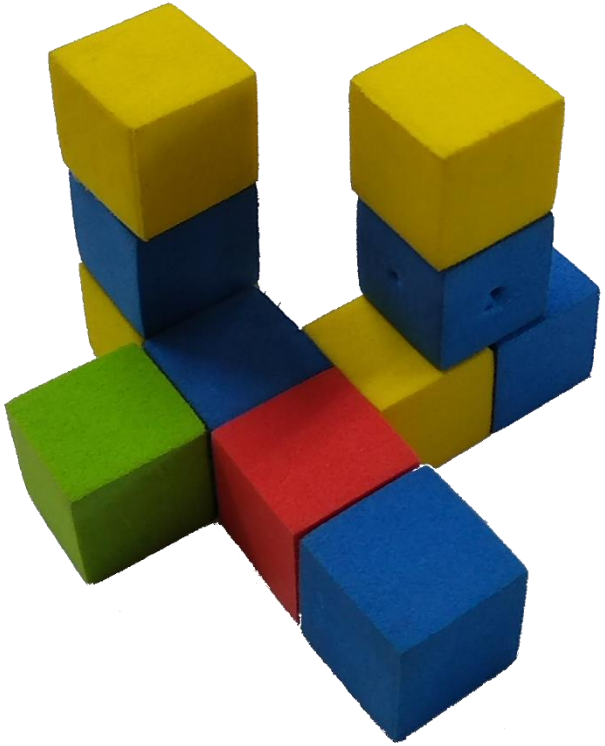

THINK:
How many cubes would it take to make this shape?

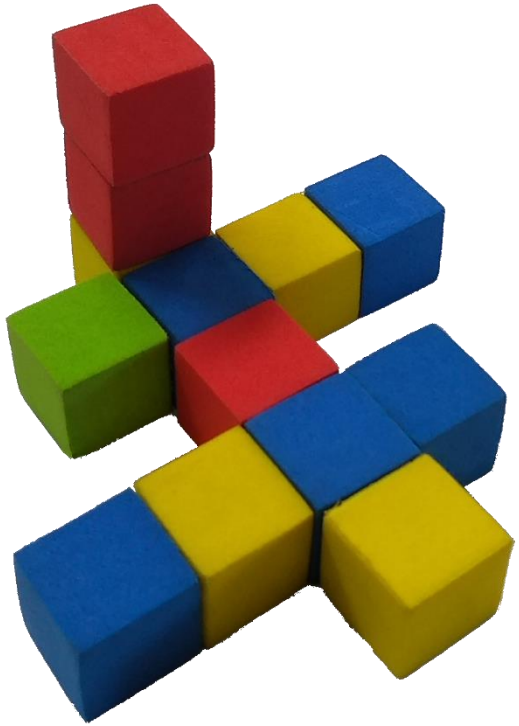

DO:
Use cubes to make this shape.
Count the number of cubes. Were you right?

Copyright © www.easyteaching.net

Card 13

Making Shapes

THINK:
How many cubes would it take to make this shape?

DO:
Use cubes to make this shape.
Count the number of cubes. Were you right?

Copyright © www.easyteaching.net