


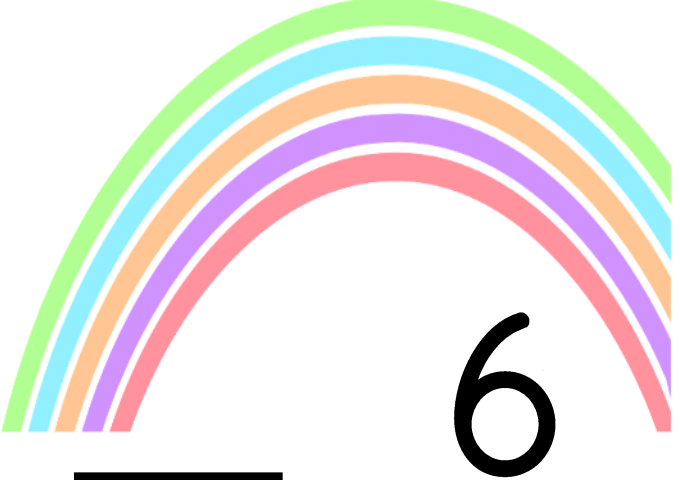
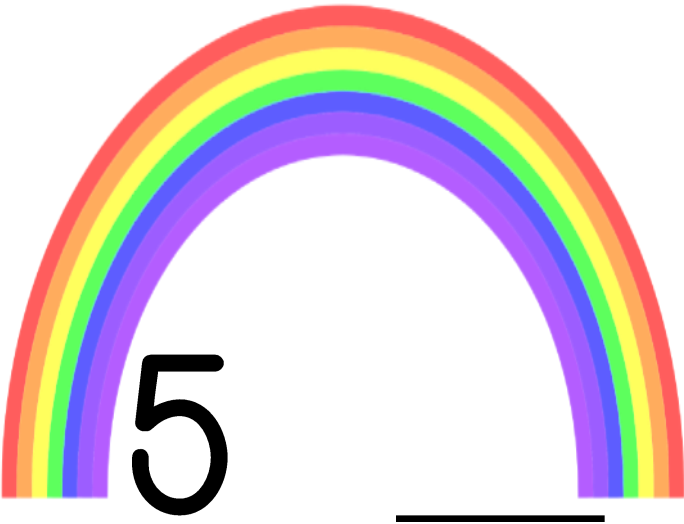






Rainbow Facts Match

Write the missing number that adds to 10!

 <p>1 _____</p>	 <p>_____ 8</p>
 <p>3 _____</p>	 <p>_____ 6</p>
 <p>5 _____</p>	 <p>_____ 4</p>

 <p>7 _____</p>	 <p>_____ 2</p>
 <p>9 _____</p>	