Moving Around the 100 Grid

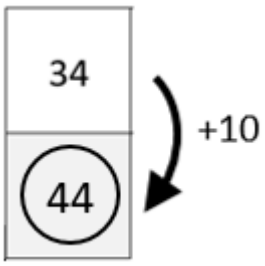

Add 10 each time you move down

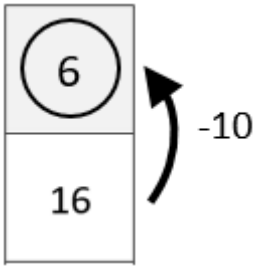

Subtract 10 each time you move up

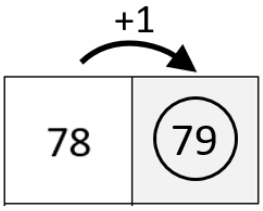

Add 1 each time you move right

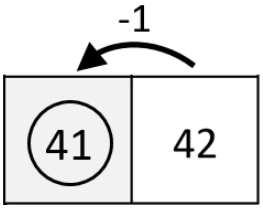

Subtract 1 each time you move left

1.

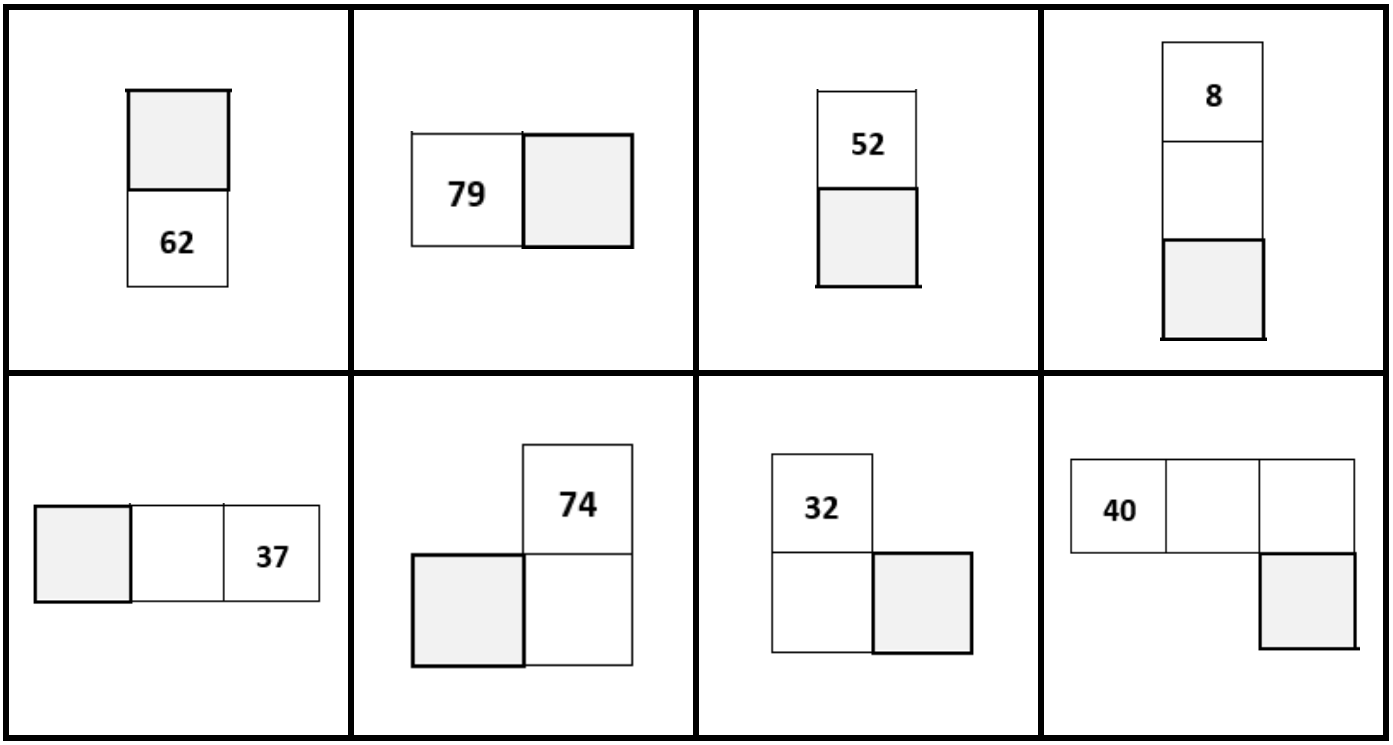

Use your knowledge of the 100 grid to help you fill in the shaded boxes.

2.

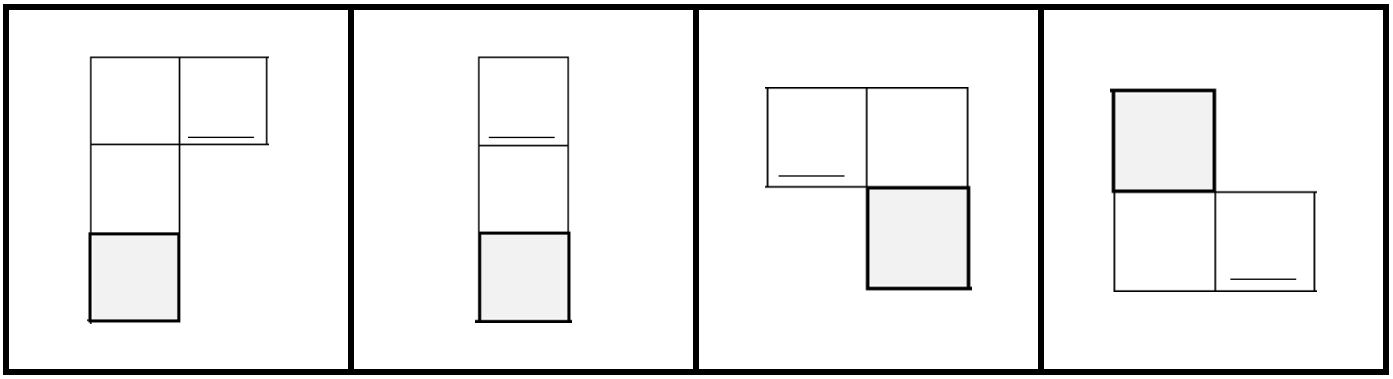

Create your own and challenge a friend to work them out.