Regular and Irregular Shapes

Regular shapes

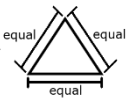

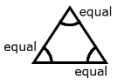

all sides equal

all angles equal

Irregular shapes

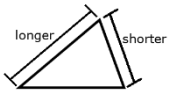

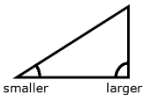

sides not all equal

angles not all equal

Show whether each shape is regular or irregular.

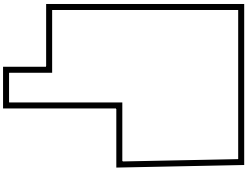

regular irregular

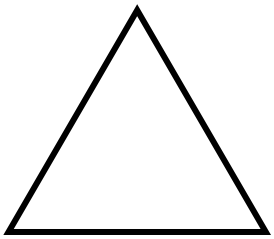

regular irregular

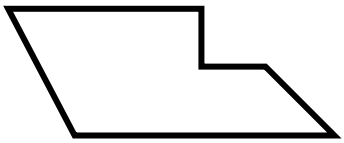

regular irregular

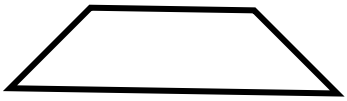

regular irregular

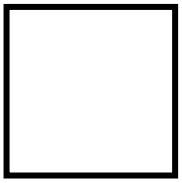

regular irregular

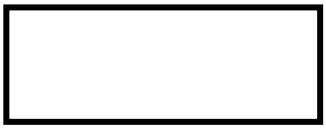

regular irregular

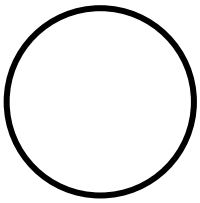

regular irregular

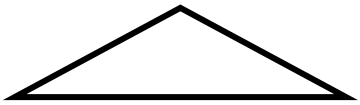

regular irregular

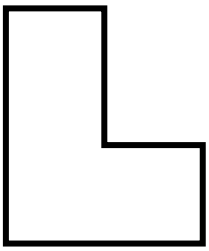

regular irregular

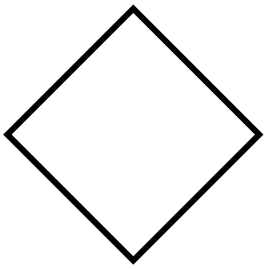

regular irregular

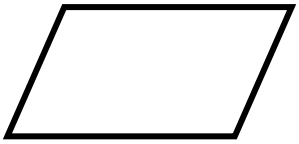

regular irregular

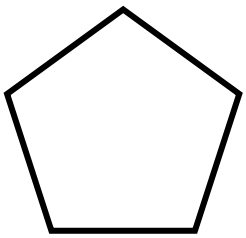

regular irregular

EASYTEACHING.NET

Regular and Irregular Shapes Answers

Regular shapes

all sides equal → 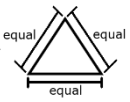

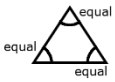

← all angles equal

Irregular shapes

sides not all equal → 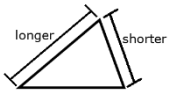

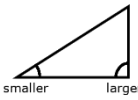

← angles not all equal

Show whether each shape is regular or irregular.

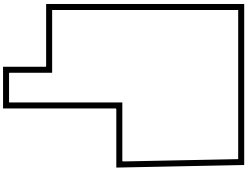

regular **irregular**

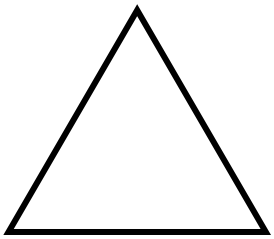

regular irregular

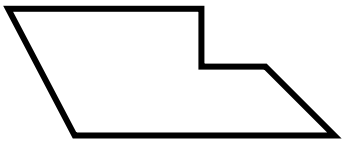

regular **irregular**

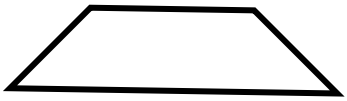

regular **irregular**

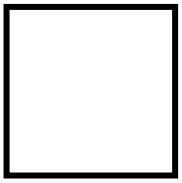

regular irregular

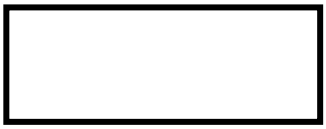

regular **irregular**

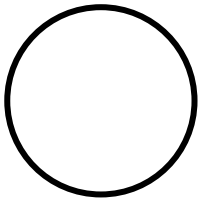

regular irregular

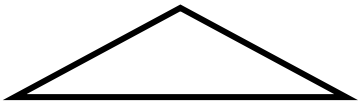

regular **irregular**

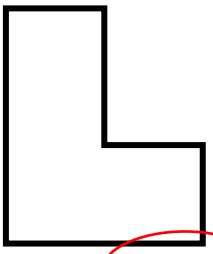

regular **irregular**

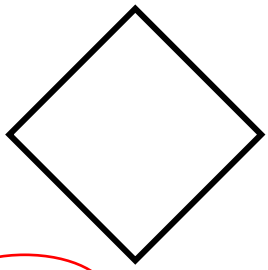

regular irregular

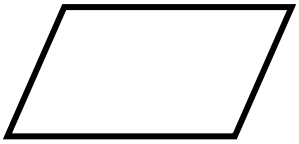

regular **irregular**

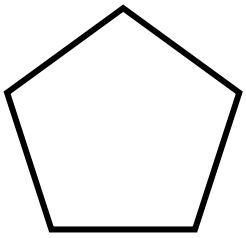

regular irregular

EASYTEACHING.NET