Regular and Irregular Shapes

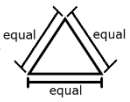

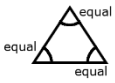

Regular shapes

all sides equal

all angles equal

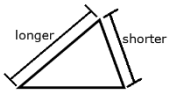

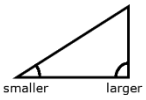

Irregular shapes

sides not all equal

angles not all equal

Sort the shapes to show whether they are regular or irregular.

Regular	Irregular	
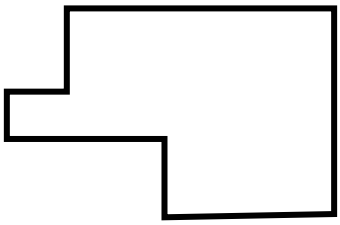	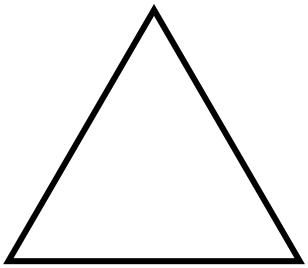	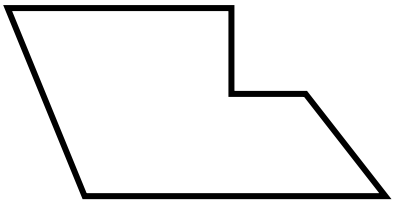
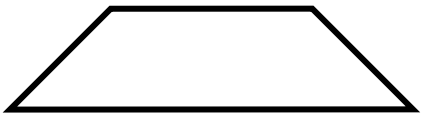	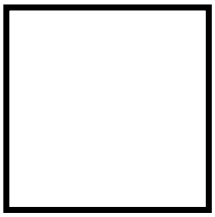	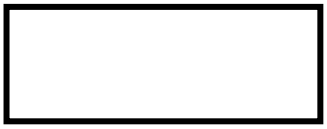
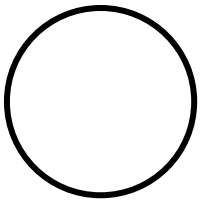	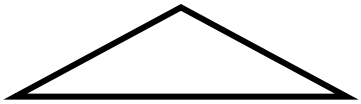	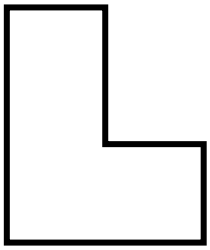
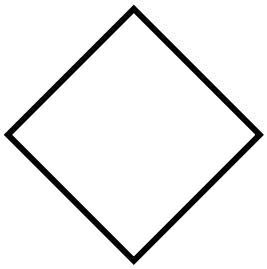	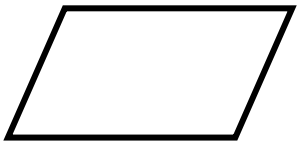	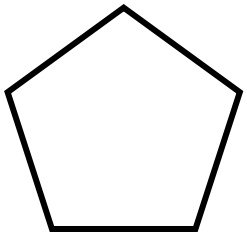

EASYTEACHING.NET

Regular and Irregular Shapes Answers

Regular

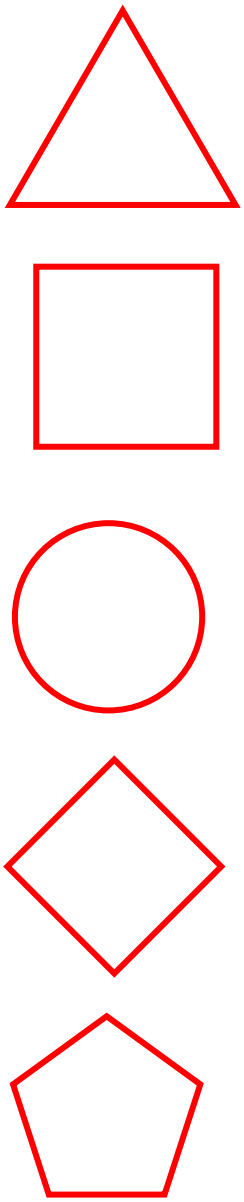

Irregular

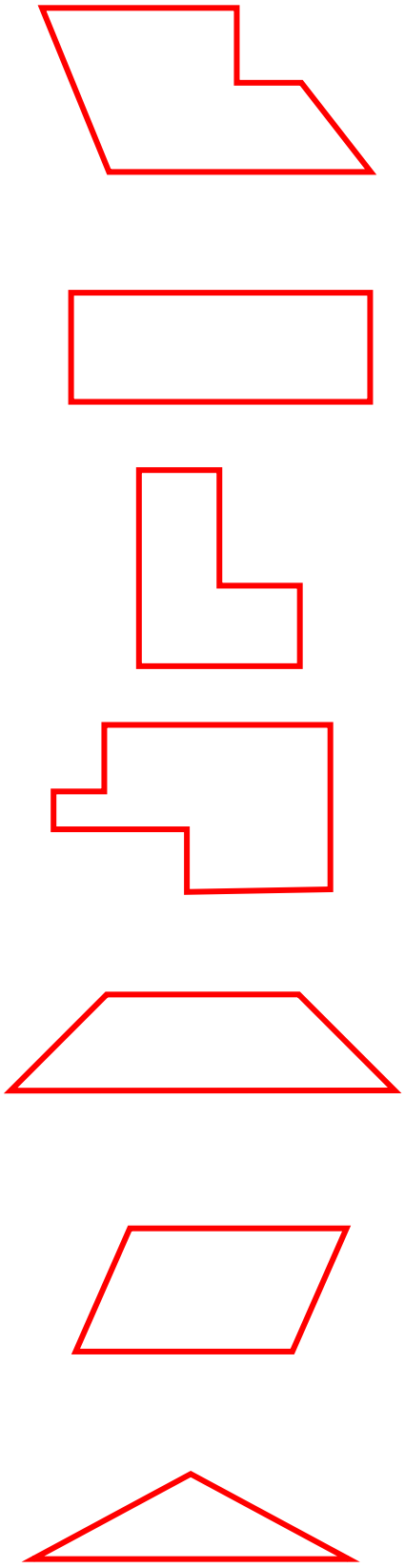

EASYTEACHING.NET