Comparing Fractions

The baby monsters are having a pizza eating competition.
Cut and paste the pizzas to work out which monsters ate the most!

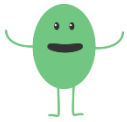

VS

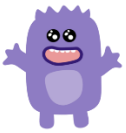

Angie ate $\frac{1}{2}$ of a pizza.

Rex ate $\frac{1}{4}$ of a pizza.

_____ ate the most pizza

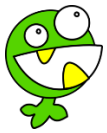

VS

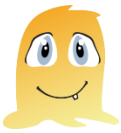

Scar ate $\frac{7}{8}$ of a pizza.

Pearl ate $\frac{3}{4}$ of a pizza.

_____ ate the most pizza

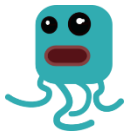

VS

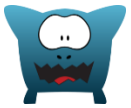

Tenty ate $\frac{2}{4}$ of a pizza.

Rio ate $\frac{6}{8}$ of a pizza.

_____ ate the most pizza

Medals were awarded to monsters according to how much they ate.
Show which monsters won which medals.

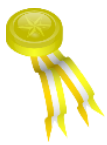

Gold
(More than half)

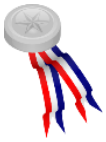

Silver
(Exactly half)

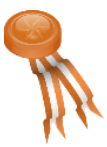

Bronze
(Less than half)

EASYTEACHING.NET

Comparing Fractions

Cut out the pizzas for the competition!

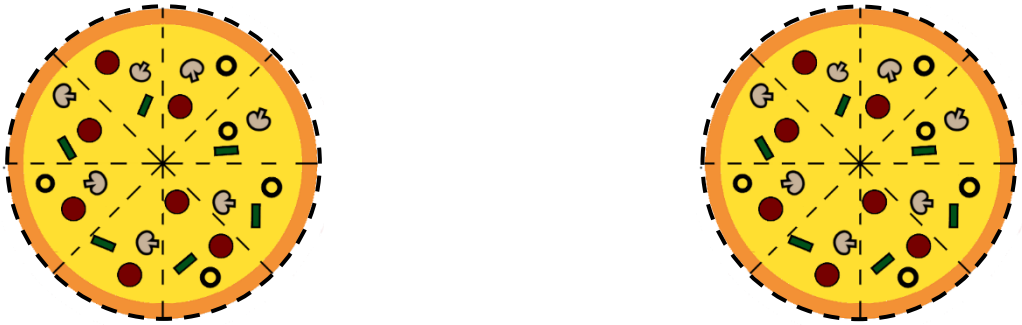

Eighths

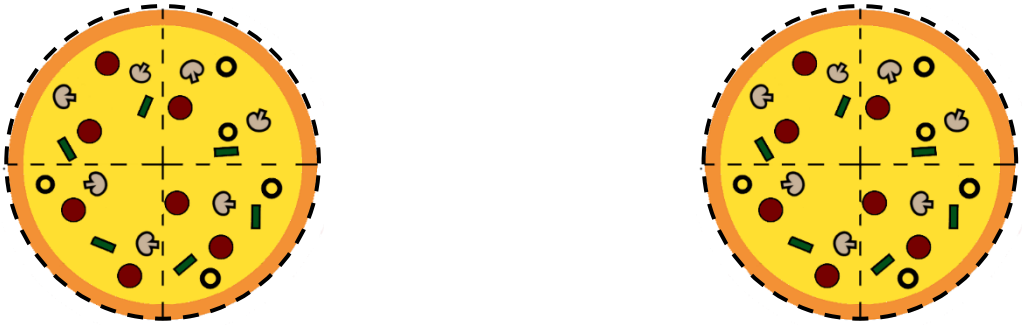

Quarters

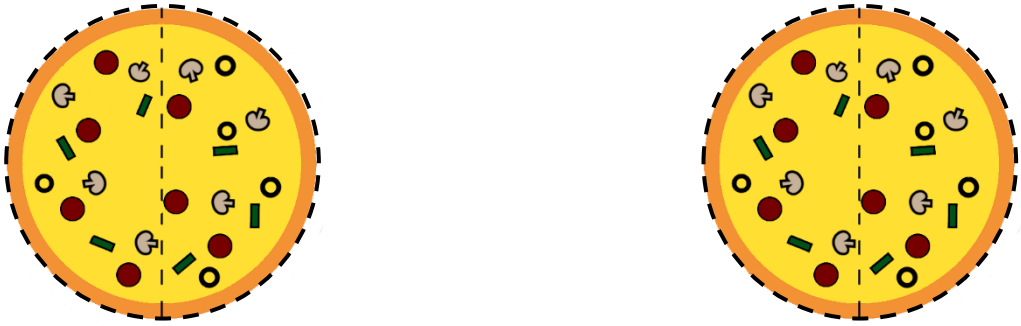

Halves

EASYTEACHING.NET

Comparing Fractions

Cut out the pizzas for the competition!

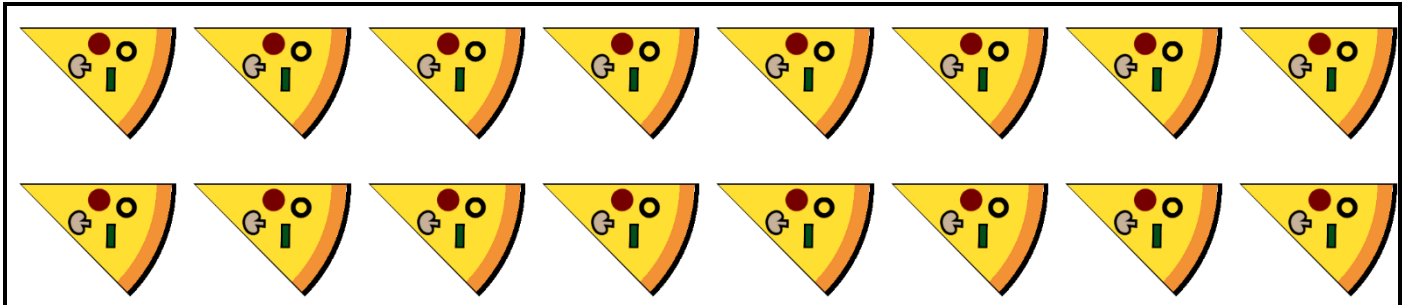

Eighths

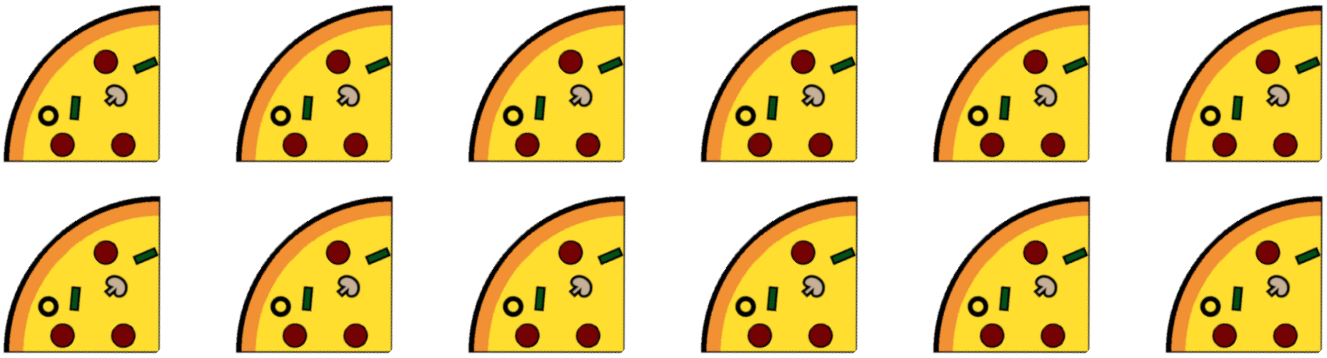

Quarters

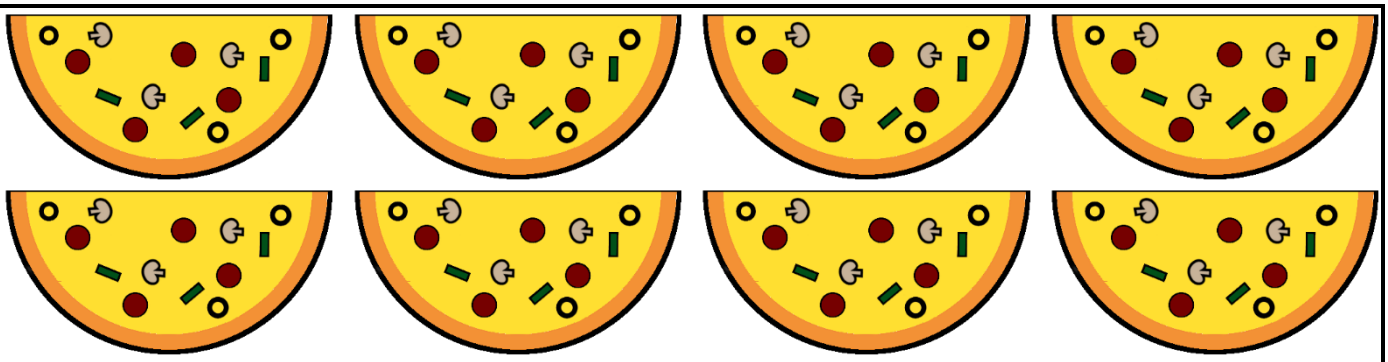

Halves

EASYTEACHING.NET

Comparing Fractions

The baby monsters are having a pizza eating competition.
Cut and paste the pizzas to work out which monsters ate the most!

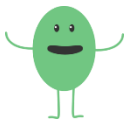

VS

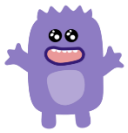

Angie ate $\frac{1}{2}$ of a pizza.

Rex ate $\frac{1}{4}$ of a pizza.

Angie ate the most pizza

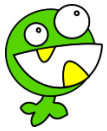

VS

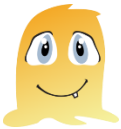

Scar ate $\frac{7}{8}$ of a pizza.

Pearl ate $\frac{3}{4}$ of a pizza.

Scar ate the most pizza

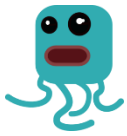

VS

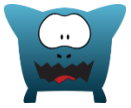

Tenty ate $\frac{2}{4}$ of a pizza.

Rio ate $\frac{6}{8}$ of a pizza.

Rio ate the most pizza

Medals were awarded to monsters according to how much they ate.
Show which monsters won which medals.

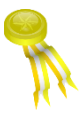

Gold
(More than half)

Rio
Pearl
Scar

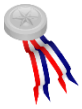

Silver
(Exactly half)

Tenty
Angie

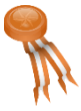

Bronze
(Less than half)

Rex

EASYTEACHING.NET