Comparing Numbers

>	=	<
greater than	equal to	less than

The hungry croc always eats the larger number!

12 < 16 7 > 4

1.

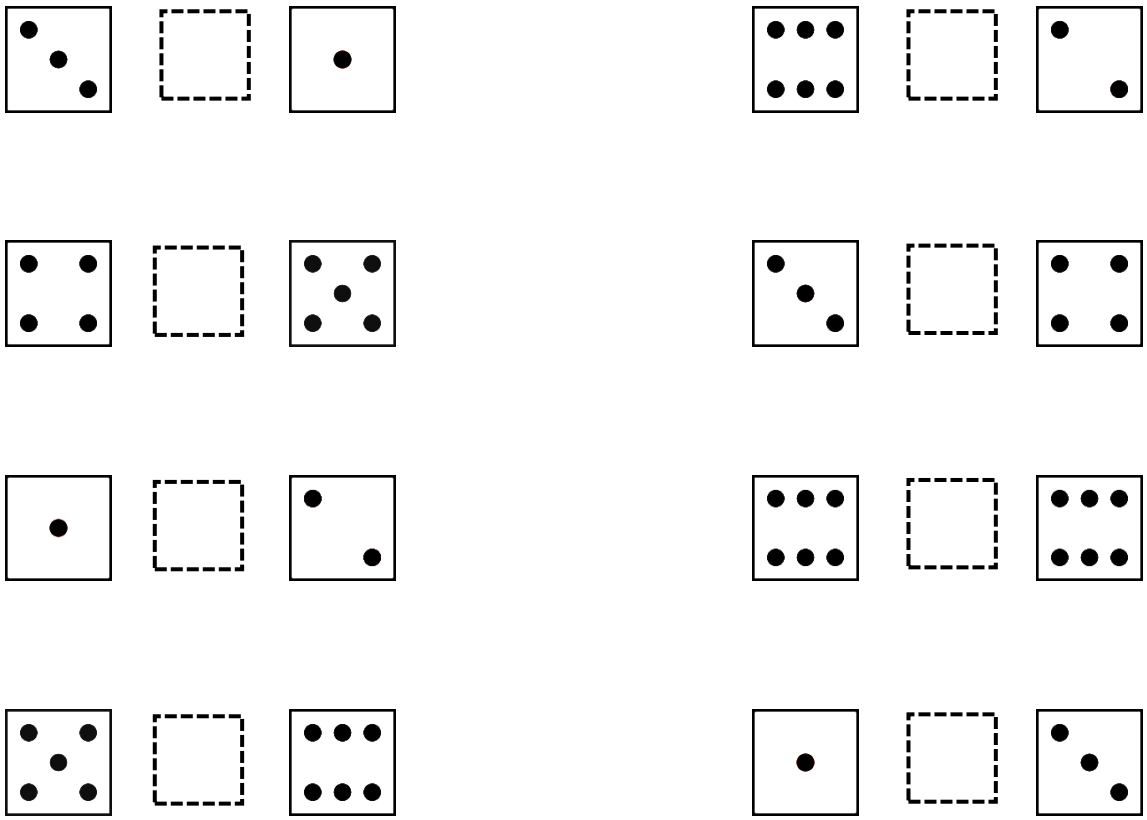

Compare the following numbers using the correct symbols.

2.

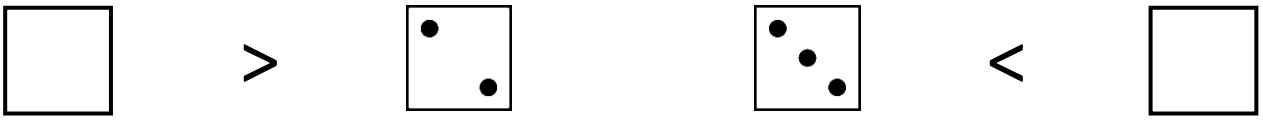

Fill in the missing dice to match the symbols.

EASYTEACHING.NET