# Counting Collections

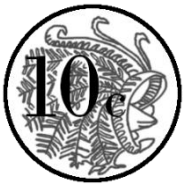

10c or $0.10

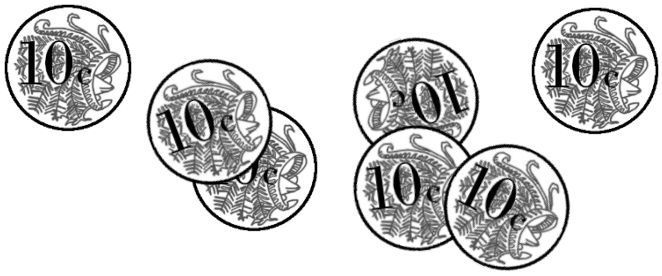

Count each collection of 10c coins.

Total:

_____c or $_____

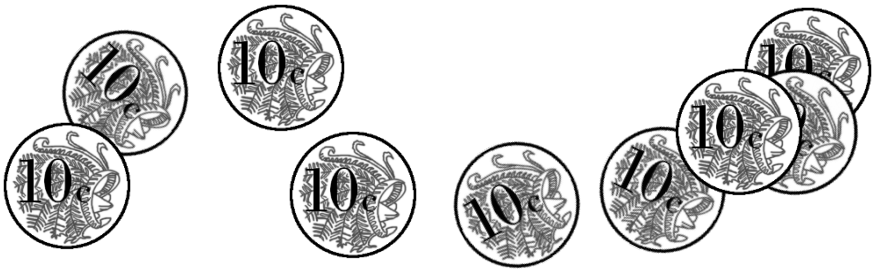

Total:

_____c or $_____

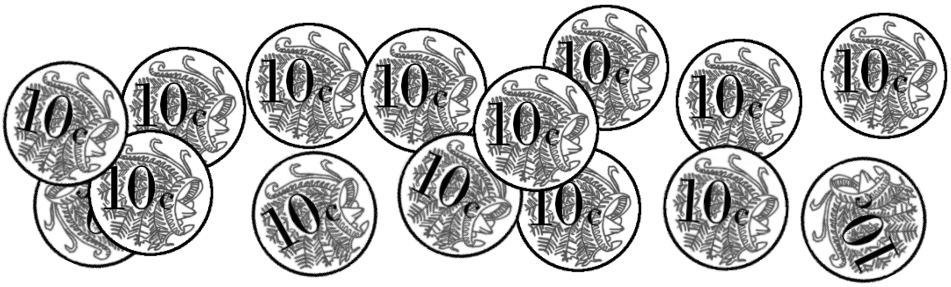

Total:

_____c or $_____

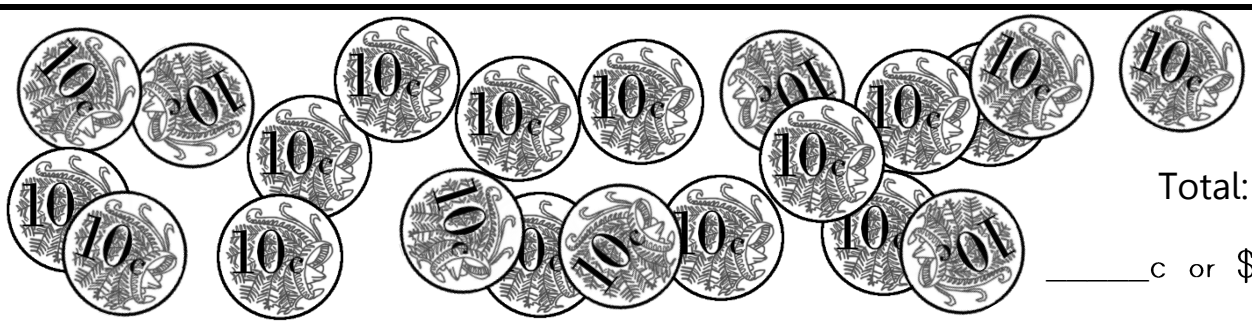

Total:

_____c or $_____

EASYTEACHING.NET

Answers

# Counting Collections

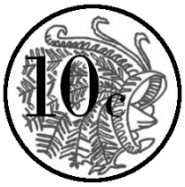

10c or $0.10

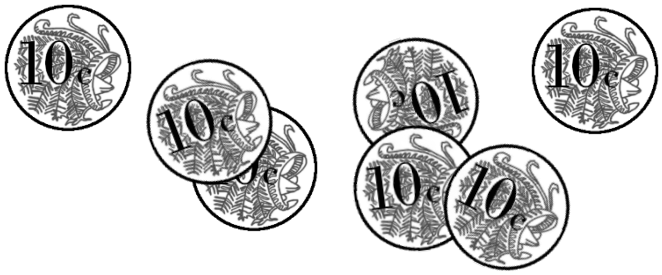

Count each collection of 10c coins.

Total:
70c or $0.70

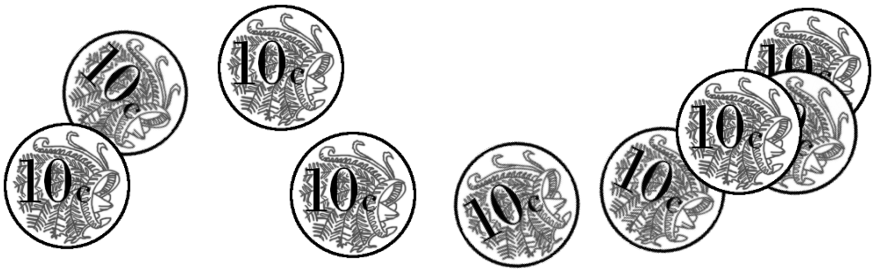

Total:
90c or $0.90

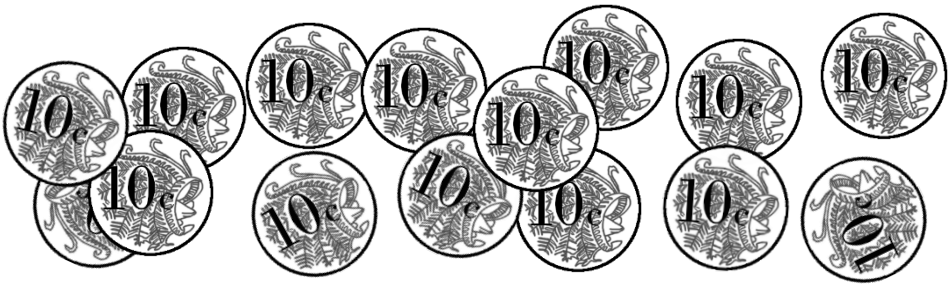

Total:
150c or $1.50

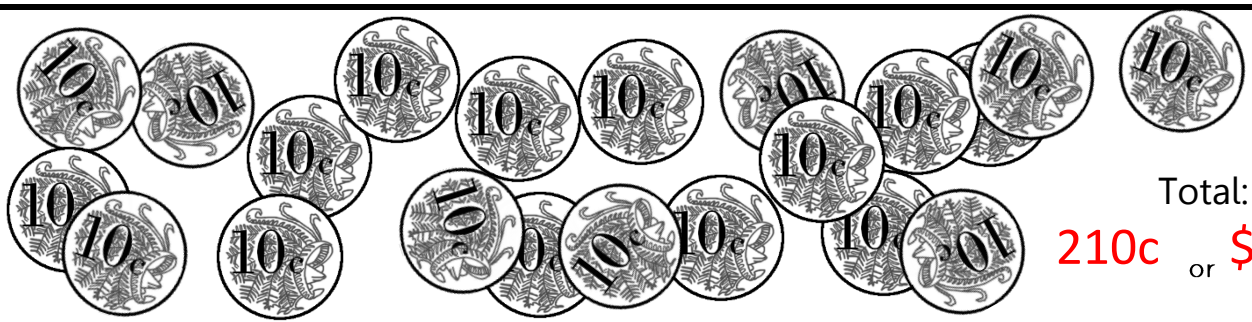

Total:
210c or $2.10

EASYTEACHING.NET