# Counting Collections

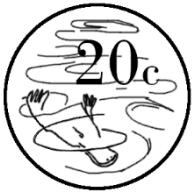

20c or $0.20

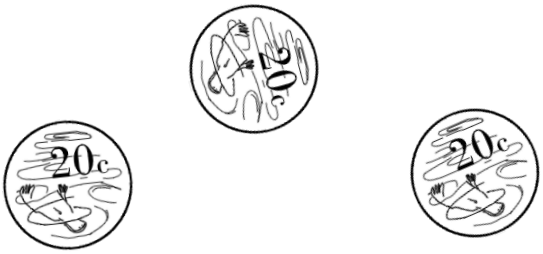

Count each collection of 20c coins.

Total:

_____c or $_____

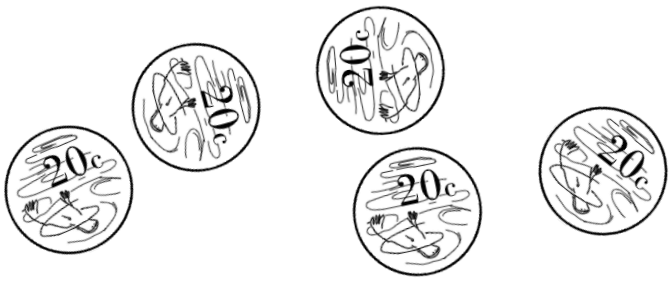

Total:

_____c or $_____

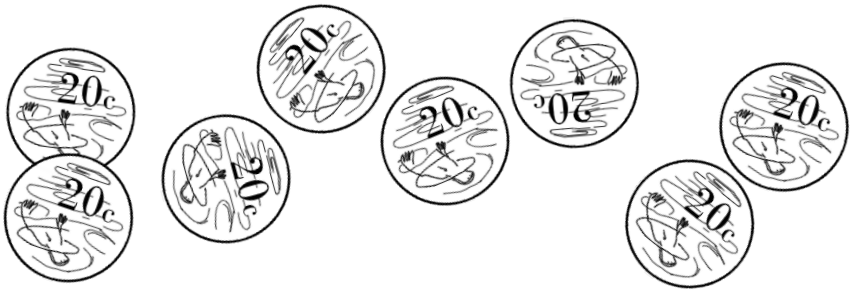

Total:

_____c or $_____

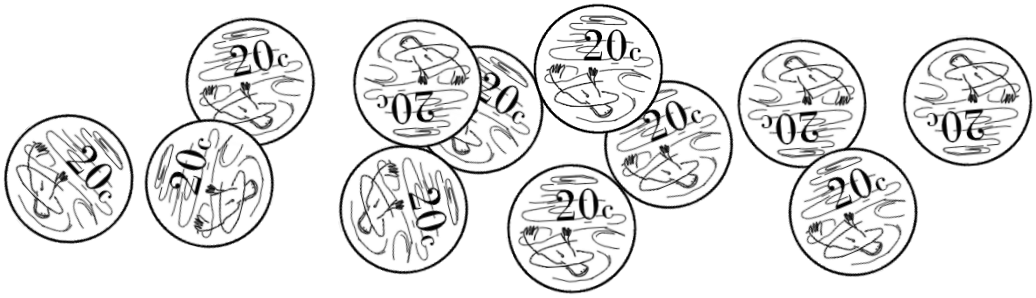

Total:

_____c or $_____

EASYTEACHING.NET

# Answers

## Counting Collections

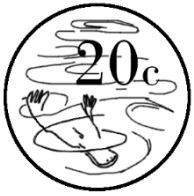


20c or $0.20

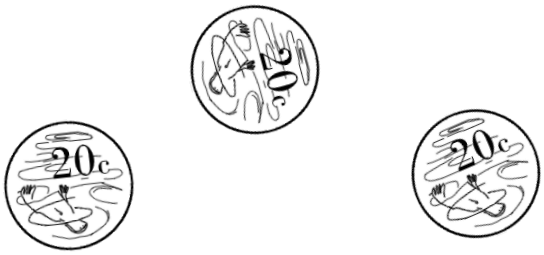

Count each collection of 20c coins.

Total:

60c or $0.60

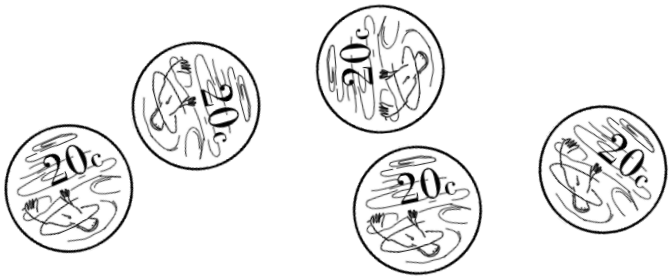

Total:

100c or $1

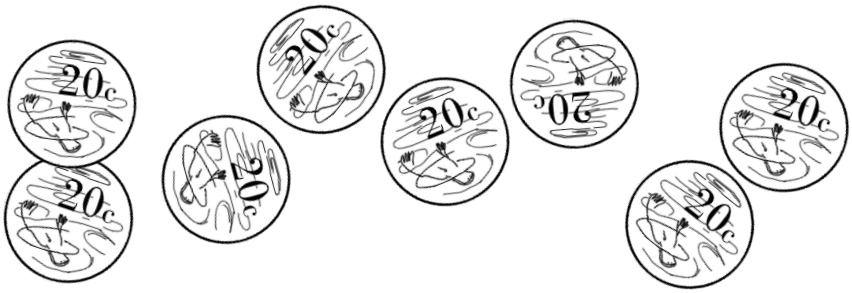

Total:

160c or $1.60

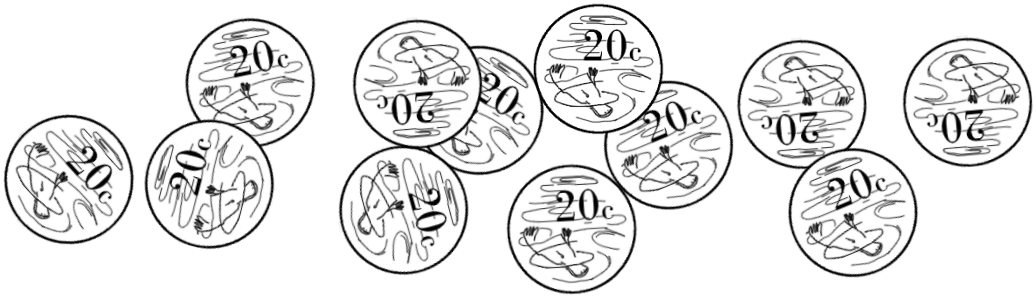

Total:

240c or $2.40

EASYTEACHING.NET