Representing Time: Digital & Analogue

1 Minute Intervals

Write the times on the digital and analogue clocks to match the times shown in words.

twenty-three past 10	four minutes past 5	thirteen past 6
twenty-seven to 10	twenty-nine past 8	twenty-two to 6
eight minutes to 8	twenty-three past 3	seventeen minutes to 5

EASYTEACHING.NET

Representing Time: Digital & Analogue Answers

1 Minute Intervals

Write the times on the digital and analogue clocks to match the times shown in words.

twenty-three past 10 10:23 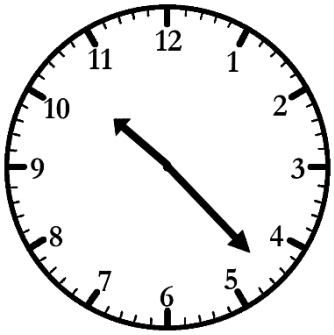	four minutes past 5 5:04 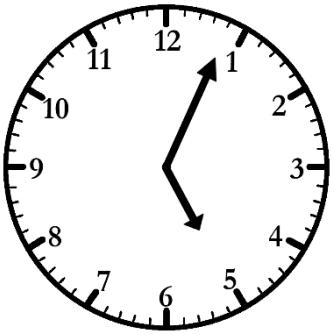	thirteen past 6 6:13 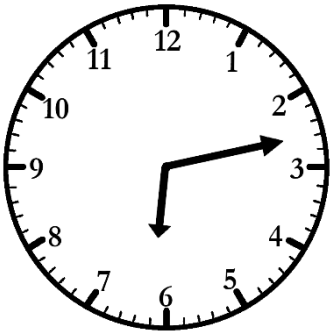
twenty-seven to 10 9:33 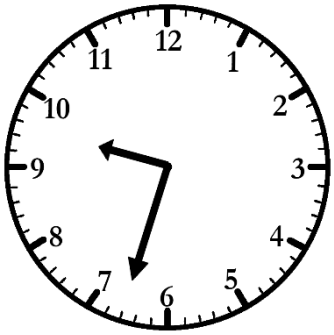	twenty-nine past 8 8:29 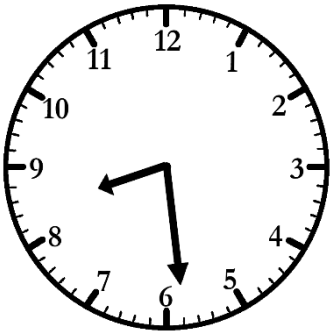	twenty-two to 6 5:38 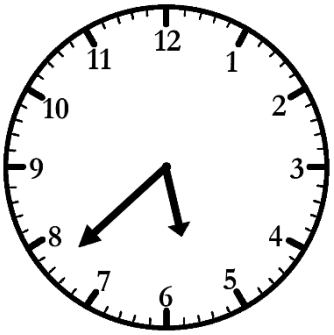
eight minutes to 8 7:52 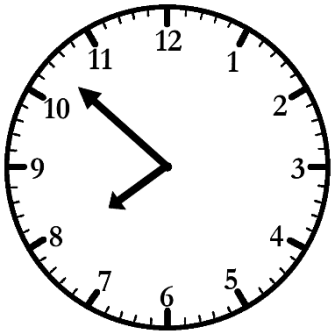	twenty-three past 3 3:23 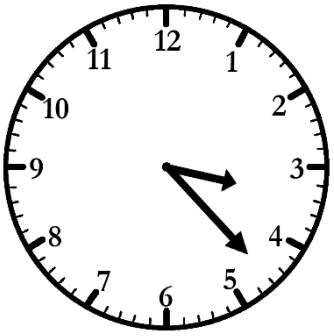	seventeen minutes to 5 4:43 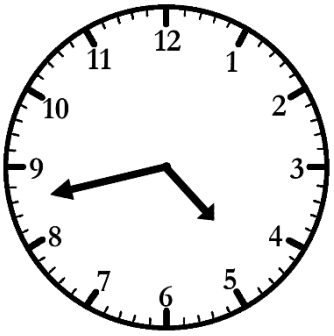

EASYTEACHING.NET