Elapsed Time

Hour Intervals

Work out the finish times. Draw the hands and write in digital.

Start Time	Elapsed time	Finish Time
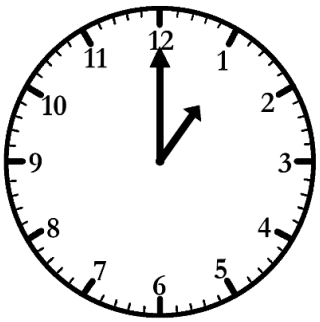	1 hr	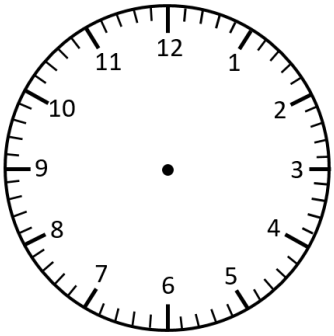
____ : ____	→	____ : ____

Start Time	Elapsed time	Finish Time
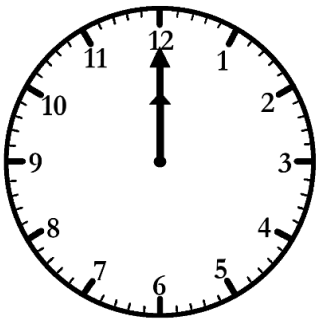	3 hrs	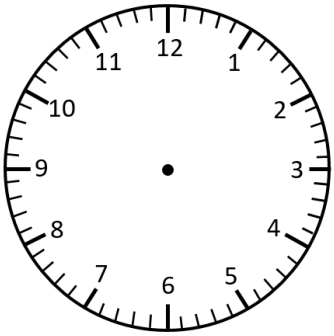
____ : ____	→	____ : ____

Start Time	Elapsed time	Finish Time
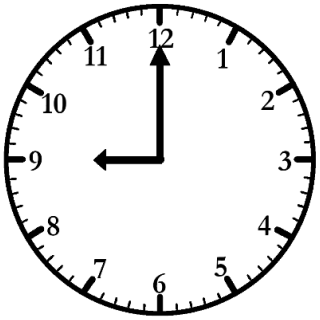	1 hr	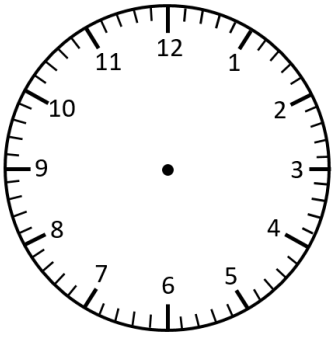
____ : ____	→	____ : ____

Start Time	Elapsed time	Finish Time
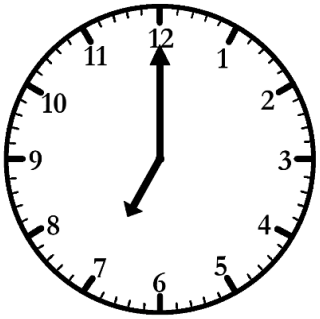	2 hrs	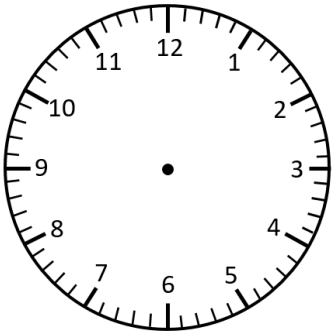
____ : ____	→	____ : ____

EASYTEACHING.NET

Elapsed Time Answers

Hour Intervals

Work out the finish times. Draw the hands and write in digital.

Start Time	Elapsed time	Finish Time
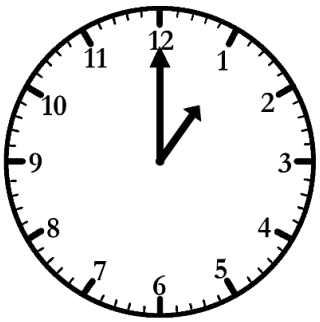	1 hr	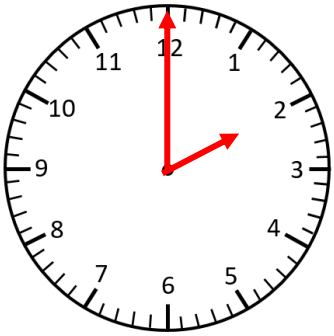
1 : 00	→	2 : 00

Start Time	Elapsed time	Finish Time
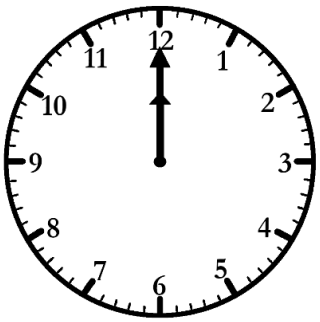	3 hrs	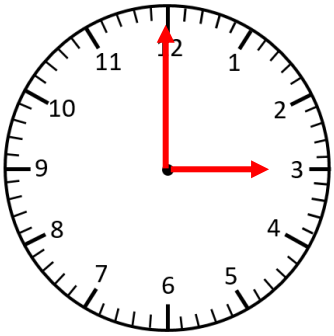
12 : 00	→	3 : 00

Start Time	Elapsed time	Finish Time
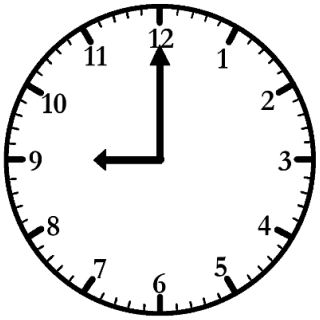	1 hr	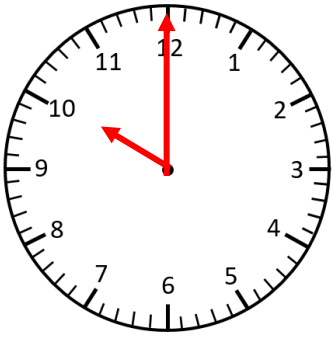
9 : 00	→	10 : 00

Start Time	Elapsed time	Finish Time
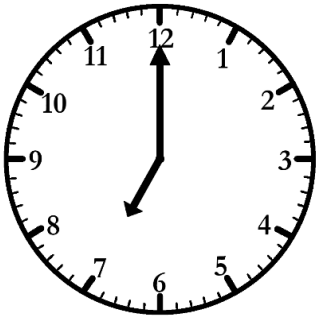	2 hrs	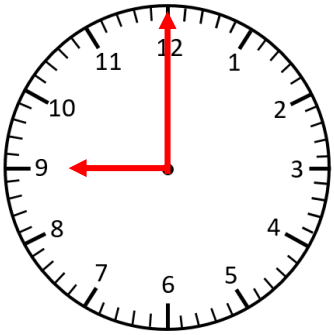
7 : 00	→	9 : 00

EASYTEACHING.NET