Elapsed Time

1 Minute Intervals

Work out the finish times. Draw the hands and write in digital.

Start Time	Elapsed time	Finish Time
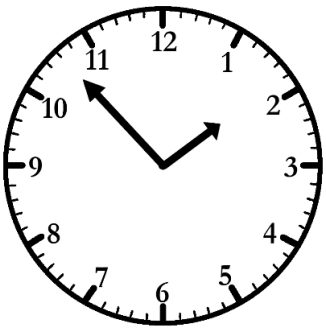 ____ : ____	45mins	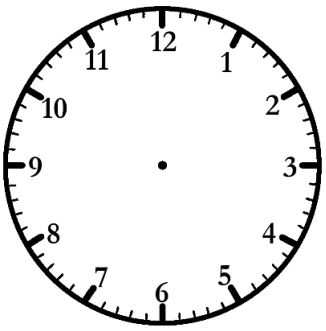 ____ : ____

Start Time	Elapsed time	Finish Time
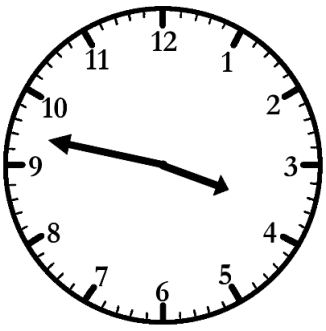 ____ : ____	1hr 30mins	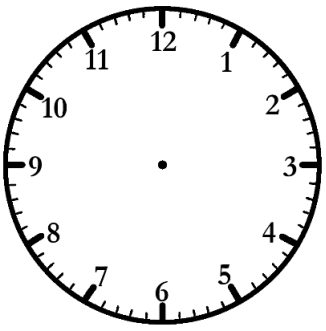 ____ : ____

Start Time	Elapsed time	Finish Time
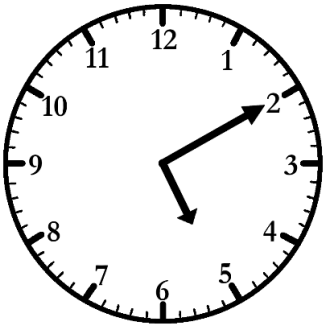 ____ : ____	2hrs 28mins	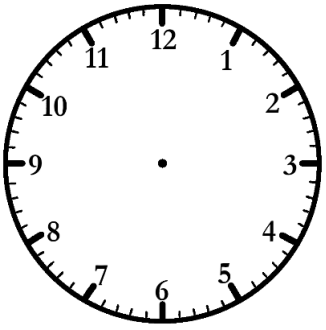 ____ : ____

Start Time	Elapsed time	Finish Time
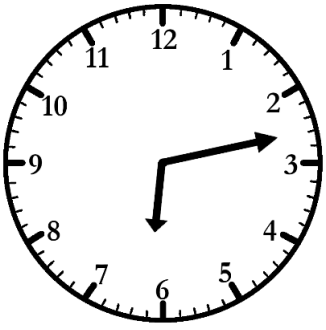 ____ : ____	1hrs 16mins	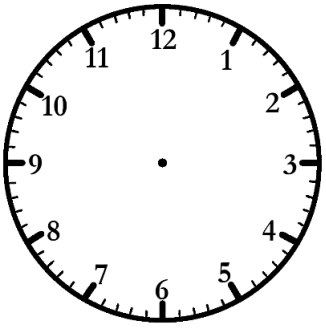 ____ : ____

EASYTEACHING.NET

Elapsed Time Answers

1 Minute Intervals

Work out the finish times. Draw the hands and write in digital.

Start Time

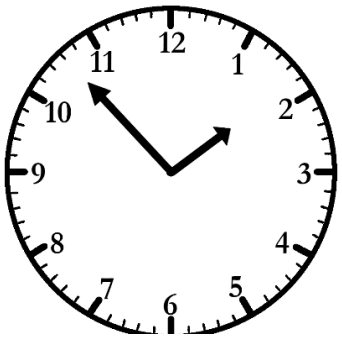

1 : 53

Elapsed time

45mins

Finish Time

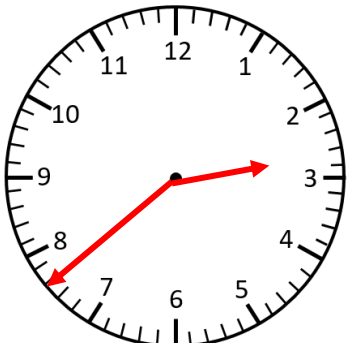

2 : 38

Start Time

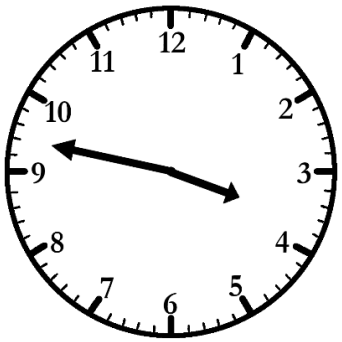

3 : 47

Elapsed time

1hr 30mins

Finish Time

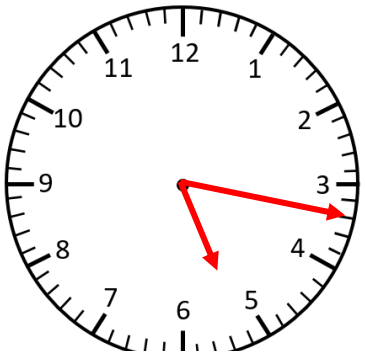

5 : 17

Start Time

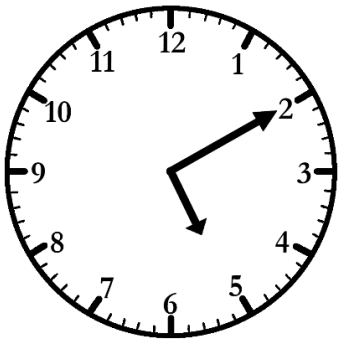

5 : 10

Elapsed time

2hrs 28mins

Finish Time

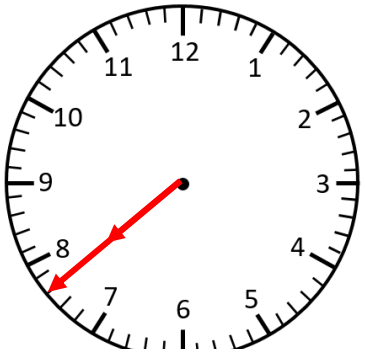

7 : 38

Start Time

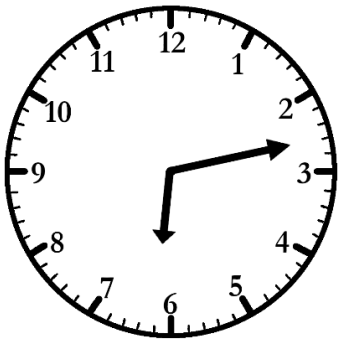

6 : 13

Elapsed time

1hrs 16mins

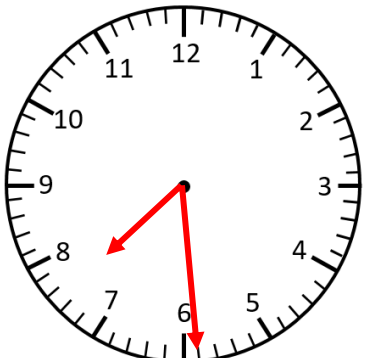

Finish Time

7 : 29

EASYTEACHING.NET