Elapsed Time

1 Minute Intervals

Work out the finish times. Draw the hands and write in digital.

Start Time	Elapsed time	Finish Time
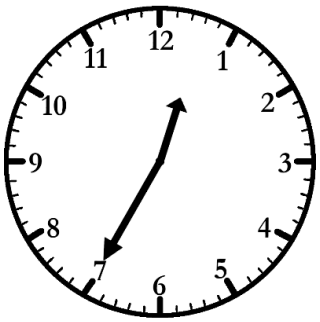	1 hr 21 mins	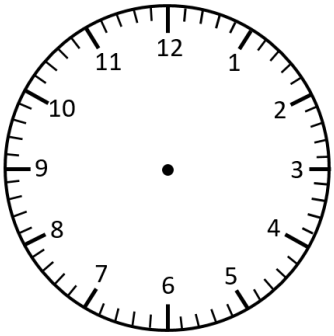
____ : ____	→	____ : ____

Start Time	Elapsed time	Finish Time
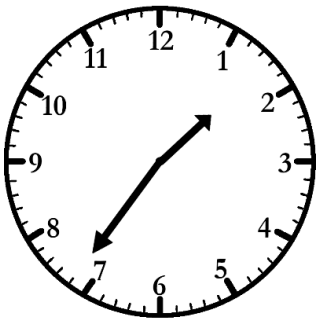	1hr 13mins	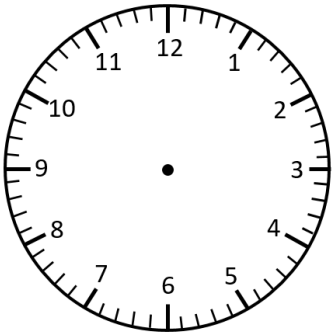
____ : ____	→	____ : ____

Start Time	Elapsed time	Finish Time
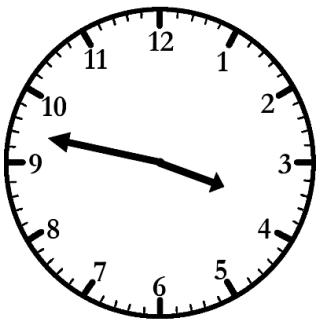	46mins	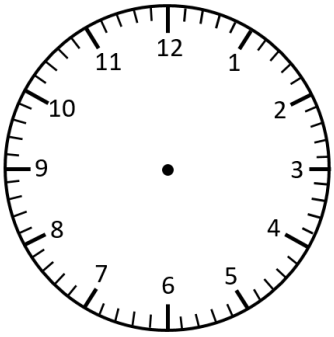
____ : ____	→	____ : ____

Start Time	Elapsed time	Finish Time
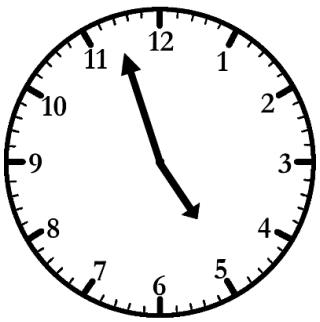	2hrs 41mins	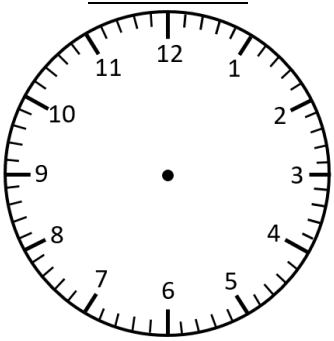
____ : ____	→	____ : ____

EASYTEACHING.NET

Elapsed Time Answers

1 Minute Intervals

Work out the finish times. Draw the hands and write in digital.

Start Time

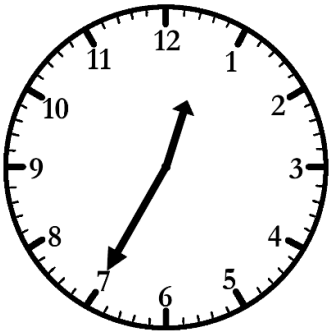

12 : 35

Elapsed time

1 hr 21 mins

Finish Time

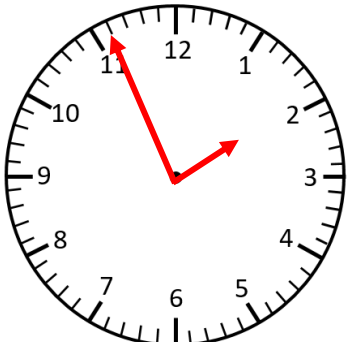

1 : 56

Start Time

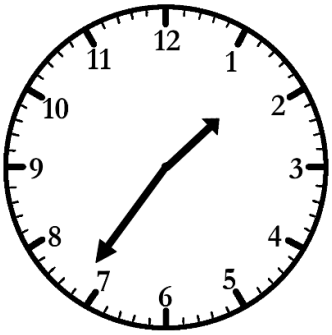

1 : 36

Elapsed time

1hr 13mins

Finish Time

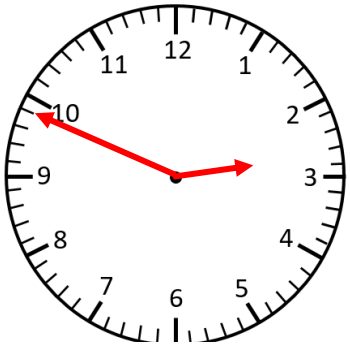

2 : 49

Start Time

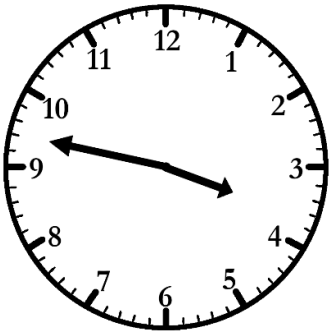

3 : 47

Elapsed time

46mins

Finish Time

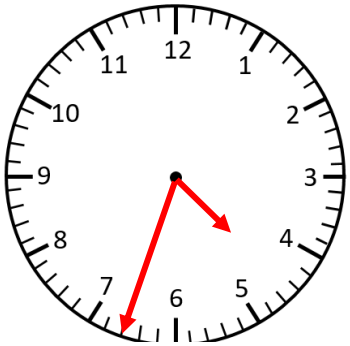

4 : 33

Start Time

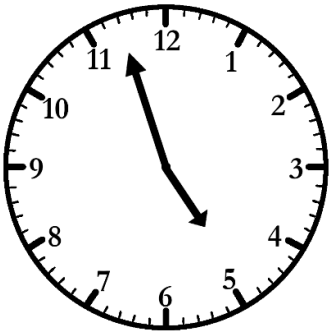

4 : 57

Elapsed time

2hrs 41mins

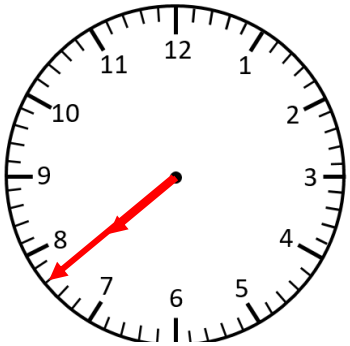

Finish Time

7 : 38

EASYTEACHING.NET