Elapsed Time

30 Minute Intervals

Work out the finish times. Draw the hands and write in digital.

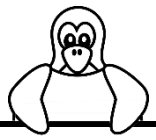

Start Time

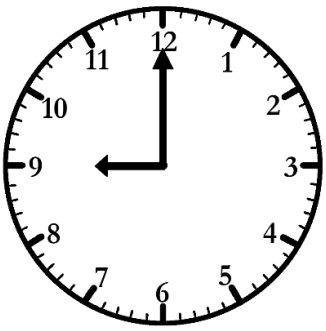

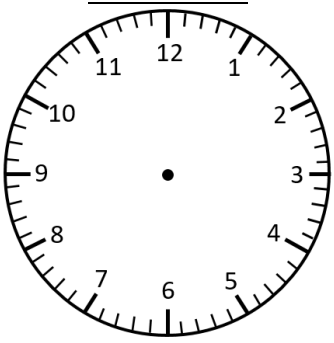

____ : ____

Elapsed time

2 hrs

Finish Time

____ : ____

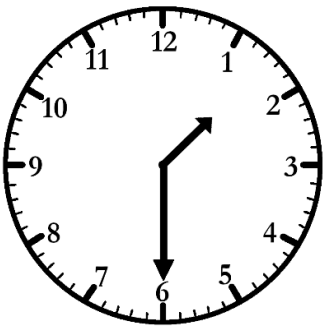

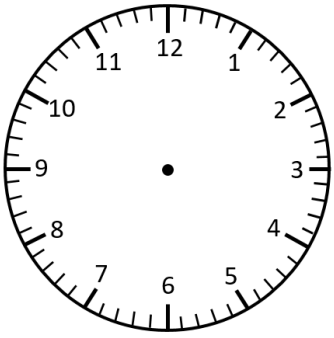

Start Time

____ : ____

Elapsed time

30 mins

Finish Time

____ : ____

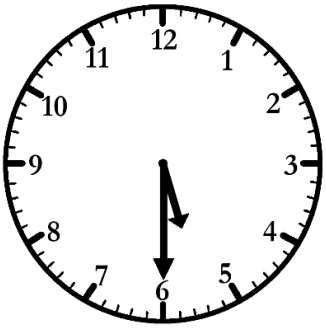

Start Time

____ : ____

Elapsed time

2 hrs

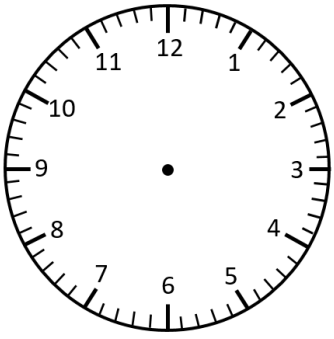

Finish Time

____ : ____

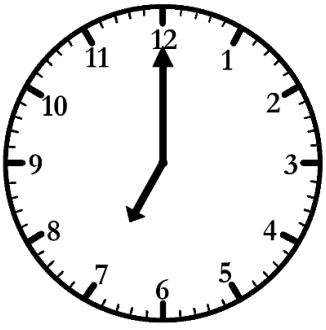

Start Time

____ : ____

Elapsed time

1 hr 30 mins

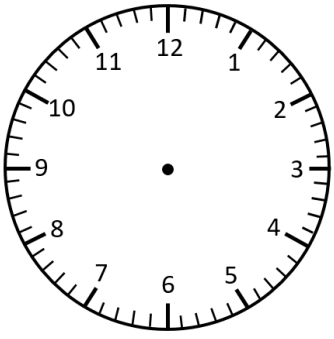

Finish Time

____ : ____

Elapsed Time Answers

30 Minute Intervals

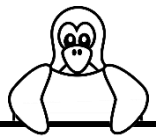

Work out the finish times. Draw the hands and write in digital.

Start Time	Elapsed time	Finish Time
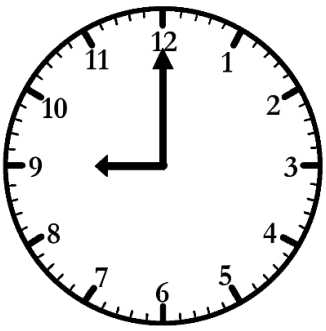	2 hrs	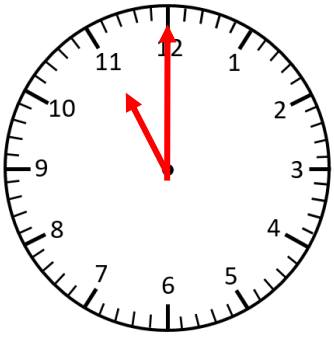
9 : 00	→	11 : 00

Start Time	Elapsed time	Finish Time
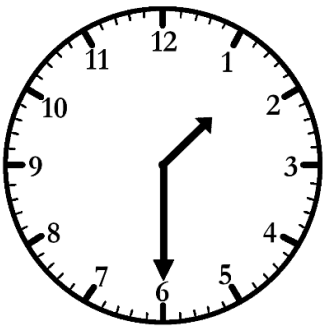	30 mins	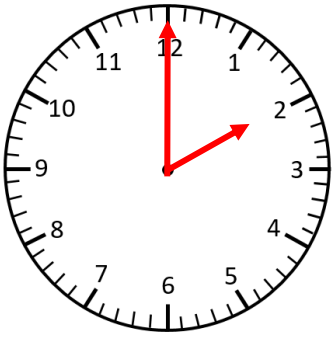
1 : 30	→	2 : 00

Start Time	Elapsed time	Finish Time
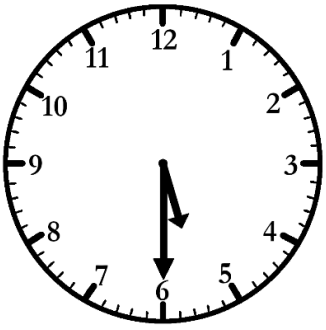	2 hrs	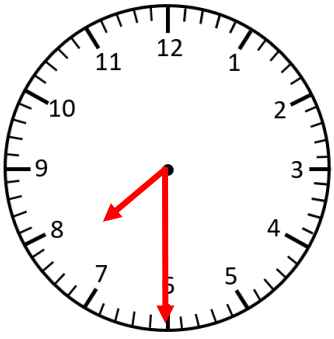
5 : 30	→	7 : 30

Start Time	Elapsed time	Finish Time
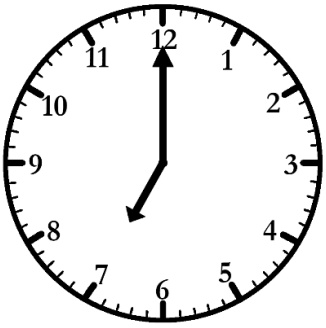	1 hr 30 mins	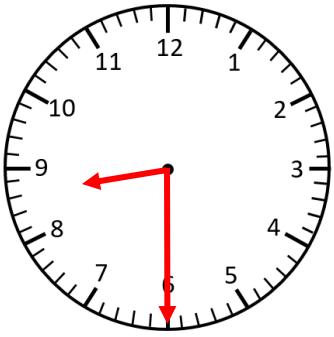
7 : 00	→	8 : 30

EASYTEACHING.NET