Elapsed Time

5 Minute Intervals

Work out the finish times. Draw the hands and write in digital.

Start Time	Elapsed time	Finish Time
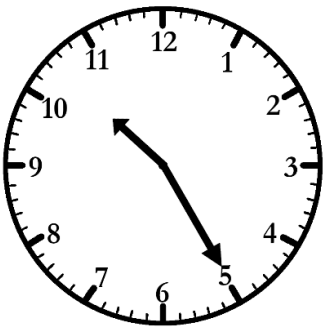	30mins	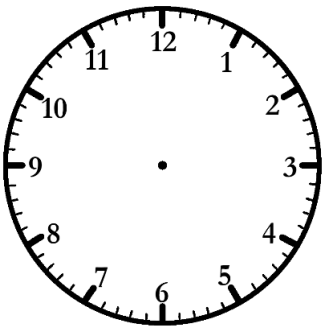
____ : ____	→	____ : ____

Start Time	Elapsed time	Finish Time
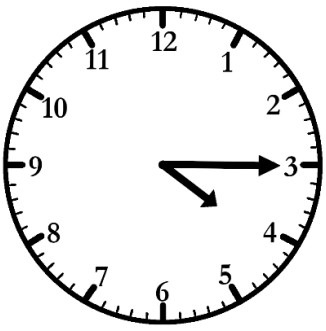	1hr 10mins	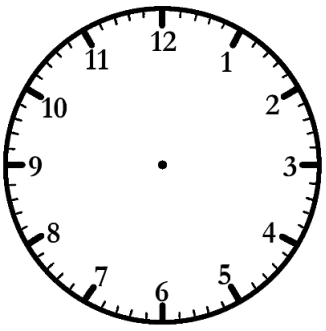
____ : ____	→	____ : ____

Start Time	Elapsed time	Finish Time
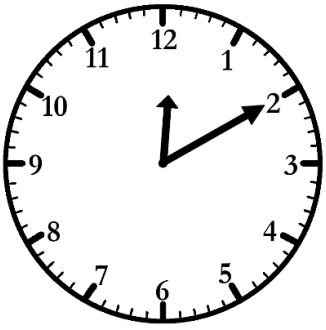	45mins	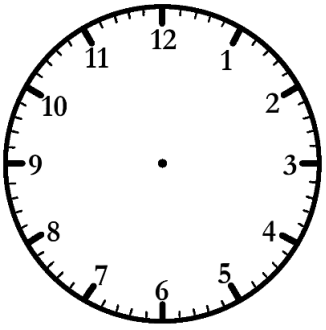
____ : ____	→	____ : ____

Start Time	Elapsed time	Finish Time
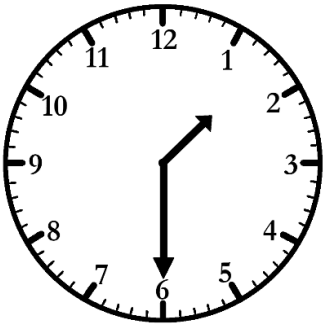	2hrs 40mins	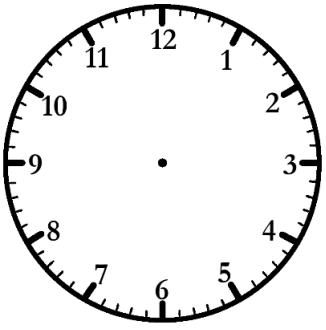
____ : ____	→	____ : ____

EASYTEACHING.NET

Elapsed Time Answers

5 Minute Intervals

Work out the finish times. Draw the hands and write in digital.

Start Time	Elapsed time	Finish Time
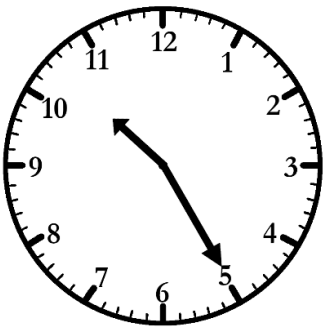	30mins	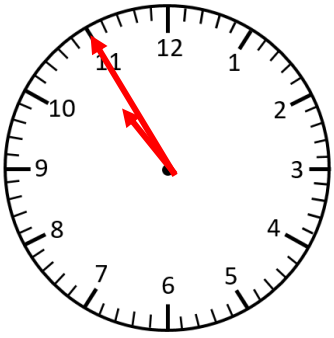
10 : 25	→	10 : 55

Start Time	Elapsed time	Finish Time
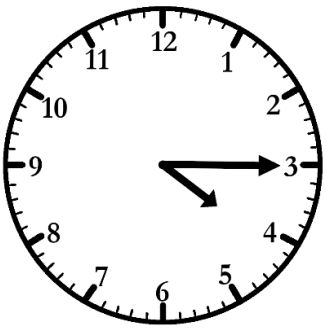	1hr 10mins	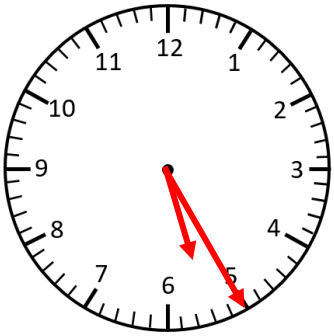
4 : 15	→	5 : 25

Start Time	Elapsed time	Finish Time
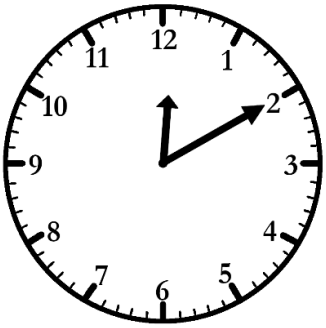	45mins	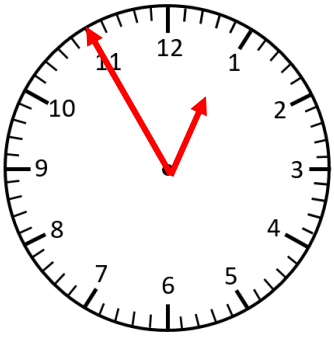
12 : 10	→	12 : 55

Start Time	Elapsed time	Finish Time
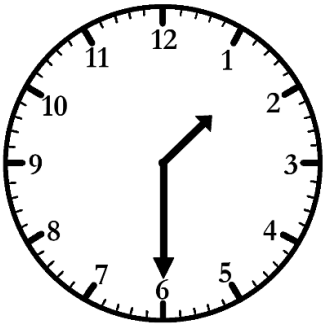	2hrs 40mins	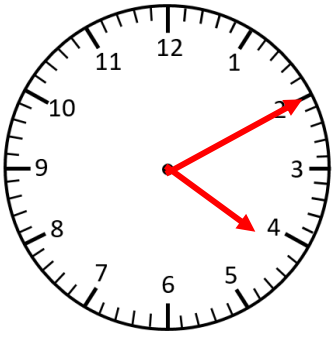
1 : 30	→	4 : 10

EASYTEACHING.NET