Elapsed Time on a Number Line

Work out the **end times**. Show your working on the number lines.

Start Time
3:45 am

+ 3 hrs 35 mins →

End Time
___ : ___

3:45 am ___:___ am

Start Time
8:25 pm

+ 2 hrs 25 mins →

End Time
___ : ___

Start Time
11:35 am

+ 4 hrs 50 mins →

End Time
___ : ___

Start Time
3:05 pm

+ 2 hrs 58 mins →

End Time
___ : ___

Start Time
6:25 am

+ 3 hrs 47 mins →

End Time
___ : ___

EASYTEACHING.NET

Elapsed Time on a Number Line Answers

Work out the **end times**. Show your working on the number lines.

Start Time
3:45 am

+ 3 hrs 35 mins →

End Time
6 : 20am

3:45 am — 6:20 am

Start Time
8:25 pm

+ 2 hrs 25 mins →

End Time
10 : 50pm

Start Time
11:35 am

+ 4 hrs 50 mins →

End Time
4 : 25pm

Start Time
3:05 pm

+ 2 hrs 58 mins →

End Time
6 : 03pm

Start Time
6:25 am

+ 3 hrs 47 mins →

End Time
10 : 12am