Measuring Angles

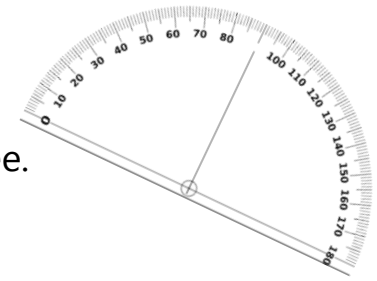

Use a protractor to measure each angle to the nearest degree.

a)

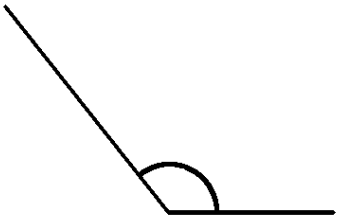

b)

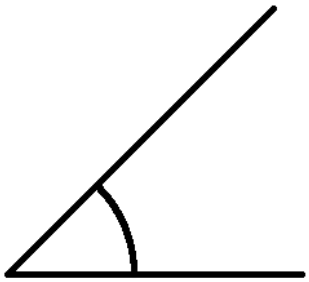

c)

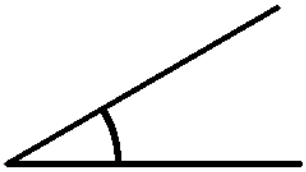

d)

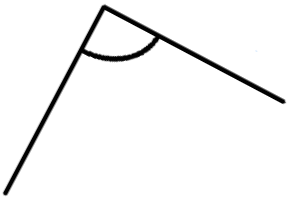

e)

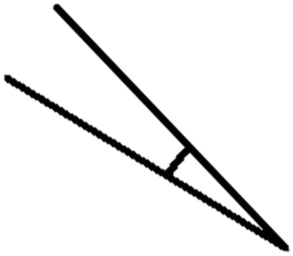

f)

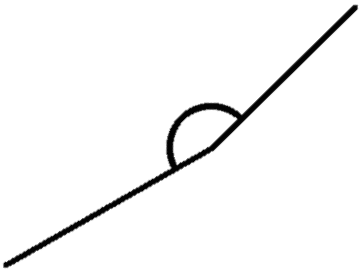

g)

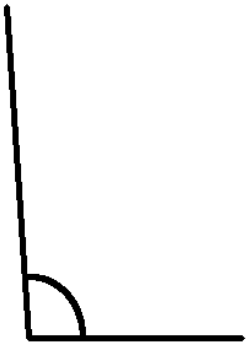

h)

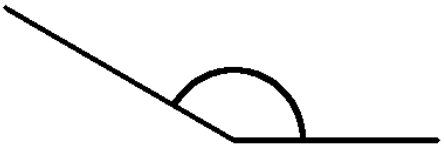

i)

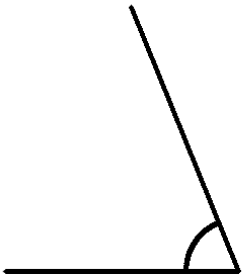