Representing Time in Different Ways

O'clock & Half Past

Fill in the missing time representations.

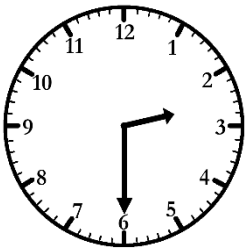

: _____

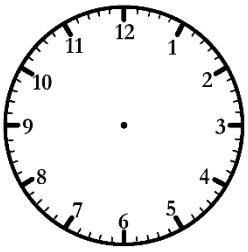

9:30 _____

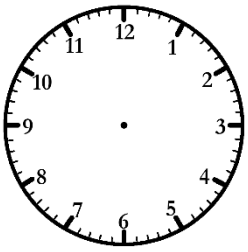

: half past 4

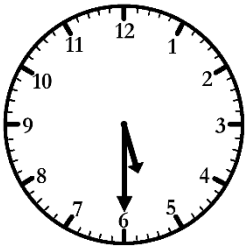

: _____

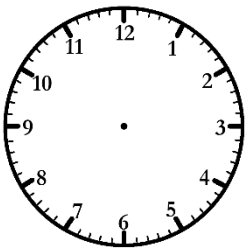

7:00 _____

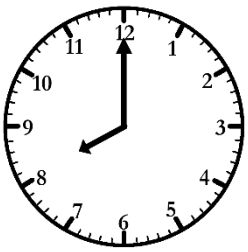

: _____

EASYTEACHING.NET

Representing Time in Different Ways Answers

O'clock & Half Past

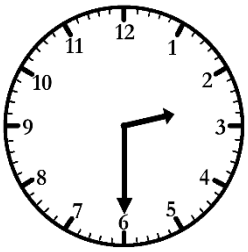

Fill in the missing time representations.

2:30

half past 2

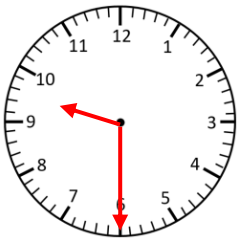

9:30

half past 9

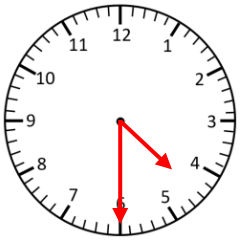

4:30

half past 4

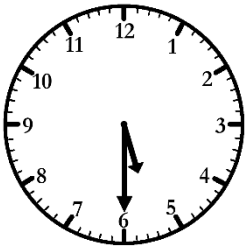

5:30

half past 5

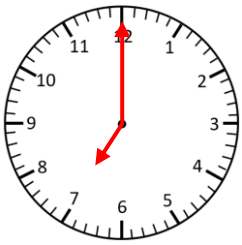

7:00

seven o'clock

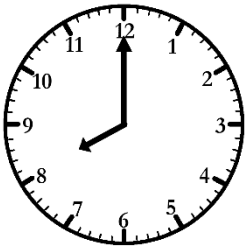

8:00

eight o'clock

EASYTEACHING.NET