Representing Eighths

Represent each fraction in different ways.

Fraction Circles

Words

Mixed Number

$\frac{4}{8}$

0 1 2 3

Fraction Circles

Words

Mixed Number

$\frac{9}{8}$

0 1 2 3

Fraction Circles

Words

Mixed Number

$\frac{14}{8}$

0 1 2 3

Fraction Circles

Words

Mixed Number

$\frac{20}{8}$

0 1 2 3

EASYTEACHING.NET