Representing Improper Fractions

Choose 4 fractions and write them in the middle boxes.
Represent them in different ways.

Fraction Circles	Words
	Mixed Number
Fraction Bars	**Number Line**
	0 1 2 3

Fraction Circles	Words
	Mixed Number
Fraction Bars	**Number Line**
	0 1 2 3

Fraction Circles	Words
	Mixed Number
Fraction Bars	**Number Line**
	0 1 2 3

Fraction Circles	Words
	Mixed Number
Fraction Bars	**Number Line**
	0 1 2 3

EASYTEACHING.NET