Representing Quarters

Represent each fraction in different ways.

Fraction Circles

Words

Mixed Number

$\frac{3}{4}$

0 1 2 3

Fraction Circles

Words

Mixed Number

$\frac{7}{4}$

0 1 2 3

Fraction Circles

Words

Mixed Number

$\frac{10}{4}$

0 1 2 3

Fraction Circles

Words

Mixed Number

$\frac{5}{4}$

0 1 2 3

EASYTEACHING.NET