Number Line Subtraction to 20

Addition & Subtraction Strategies

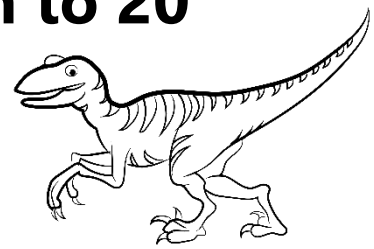

Use the number lines to solve the following:

17 - 2 = ____

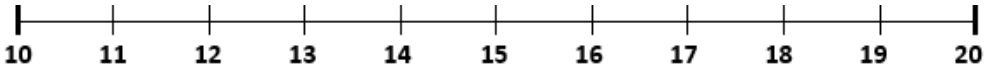

14 - 3 = ____

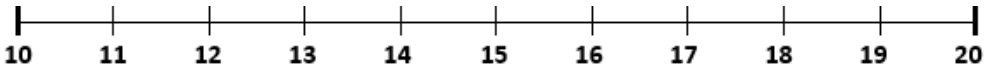

19 - 2 = ____

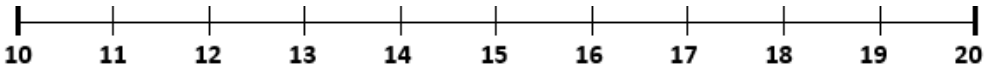

15 - 4 = ____

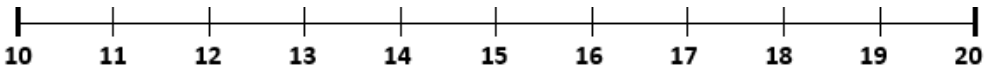

17 - 3 = ____

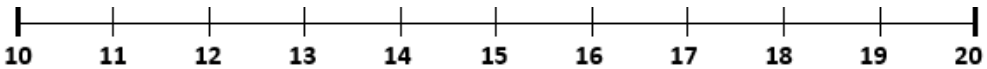

18 - 4 = ____

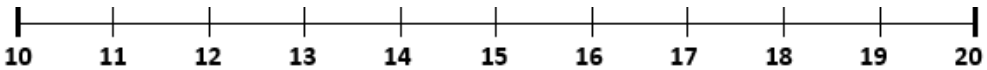

Write the equation that matches the number line.

____ - ____ = ____

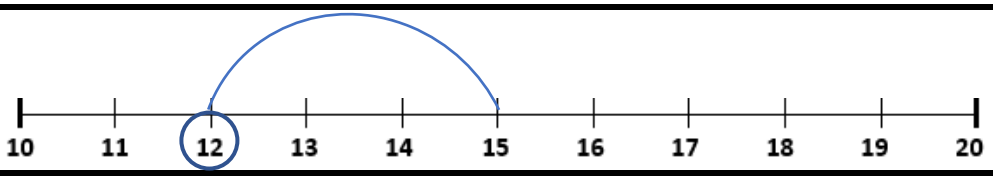

____ - ____ = ____

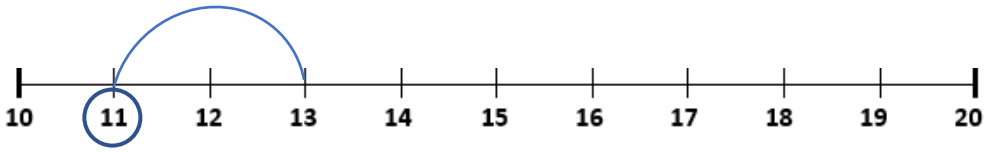