Decimals

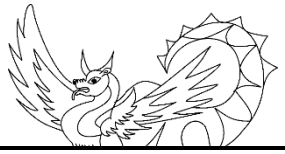

Write the decimals then shade to match.

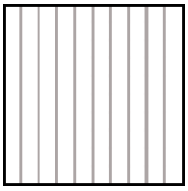

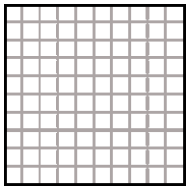

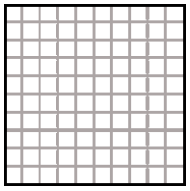

5 tenths + 7 hundredths = 57 hundredths

__ . __ | __ . __ __ | __ . __ __

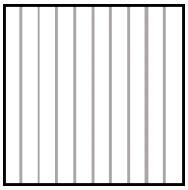

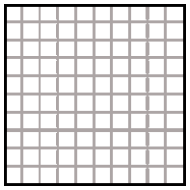

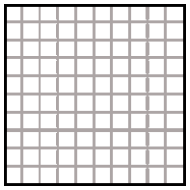

2 tenths + 1 hundredth = _____

__ . __ | __ . __ __ | __ . __ __

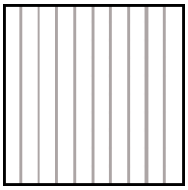

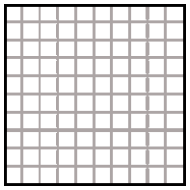

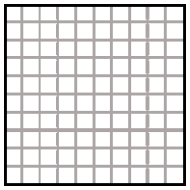

1 tenth + 6 hundredths = _____

__ . __ | __ . __ __ | __ . __ __

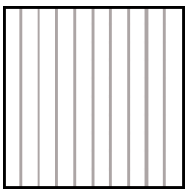

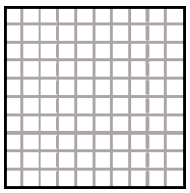

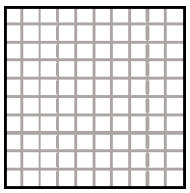

4 tenths + 8 hundredths = _____

__ . __ | __ . __ __ | __ . __ __

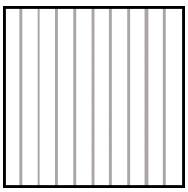

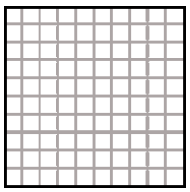

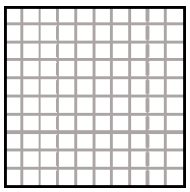

8 tenths + 5 hundredths = _____

__ . __ | __ . __ __ | __ . __ __

EASYTEACHING.NET

Decimals Answers

Write the decimals then shade to match.

5 tenths

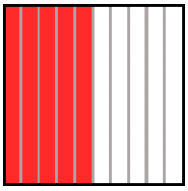

0 . 5

+

7 hundredths

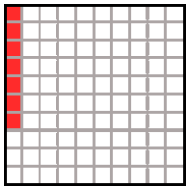

0 . 0 7

=

57 hundredths

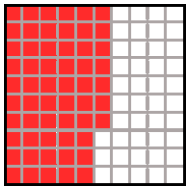

0 . 5 7

2 tenths

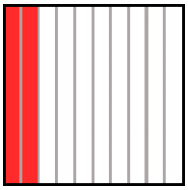

0 . 2

+

1 hundredth

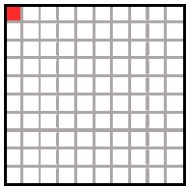

0 . 0 1

=

21 hundredths

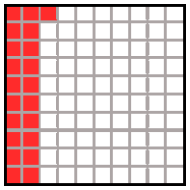

0 . 2 1

1 tenth

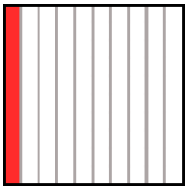

0 . 1

+

6 hundredths

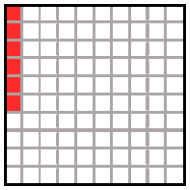

0 . 0 6

=

16 hundredths

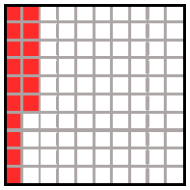

0 . 1 6

4 tenths

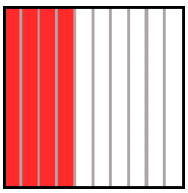

0 . 4

+

8 hundredths

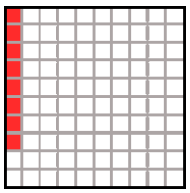

0 . 0 8

=

48 hundredths

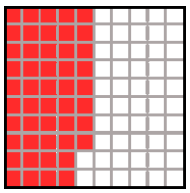

0 . 4 8

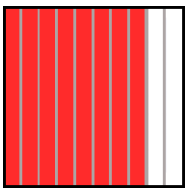

8 tenths

0 . 8

+

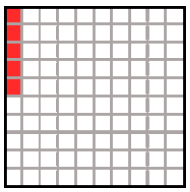

5 hundredths

0 . 0 5

=

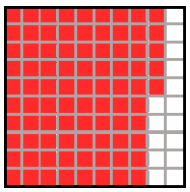

85 hundredths

0 . 8 5

EASYTEACHING.NET