Properties of Regular 3D Shapes

Complete the table.

Shape	Name	Faces	Edges	Vertices (Corners)
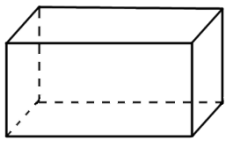				
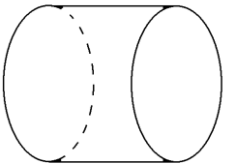				
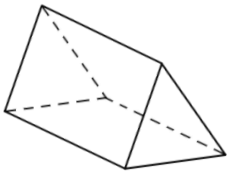				
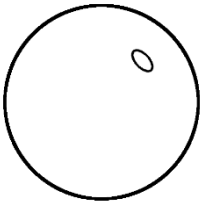				
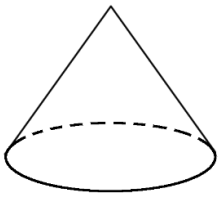				
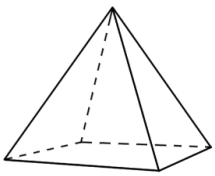				

Where have you seen these shapes in your everyday life? Draw two examples.	1.	2.

Properties of Regular 3D Shapes Answers

Complete the table.

Shape	Name	Faces	Edges	Vertices (Corners)
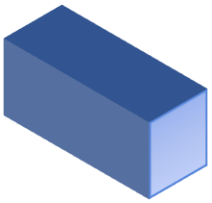	rectangular prism	6	12	8
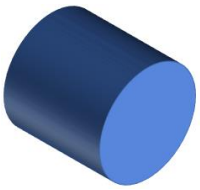	cylinder	2 flat 1 curved	2	0
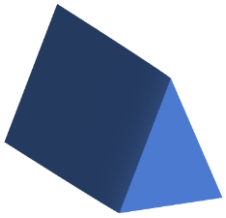	triangular prism	5	9	6
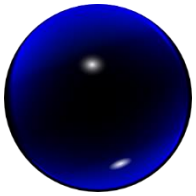	sphere	1 curved	0	0
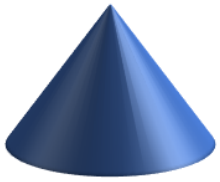	cone	1 flat 1 curved	1	1
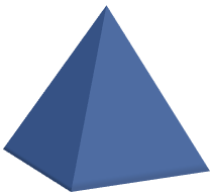	square-based pyramid	5	8	5

Where have you seen these shapes in your everyday life? Draw two examples.	1.	2.