Linking Fractions and Decimals

Hundredths

Decimal	Model	Fraction
0.45 $\frac{4}{10}$ $\frac{5}{100}$		
0.27 ___ ___		
0.31 ___ ___		
0.73 ___ ___		
0.64 ___ ___		

EASYTEACHING.NET

Linking Fractions and Decimals Answers

Hundredths

Decimal	Model	Fraction
0.45 $\frac{4}{10}$ $\frac{5}{100}$	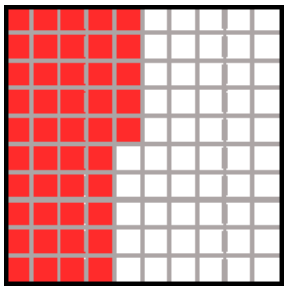	45/100
0.27 2/10 7/100	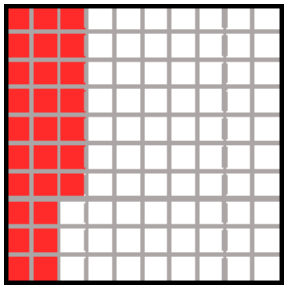	27/100
0.31 3/10 1/100	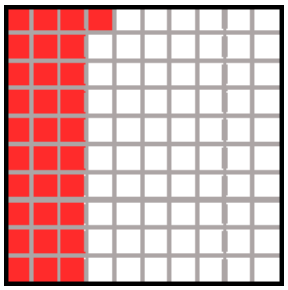	31/100
0.73 7/10 3/100	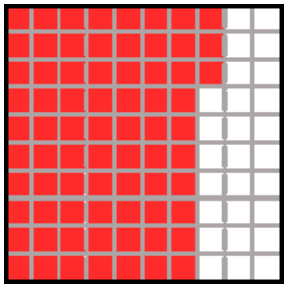	73/100
0.64 6/10 4/100	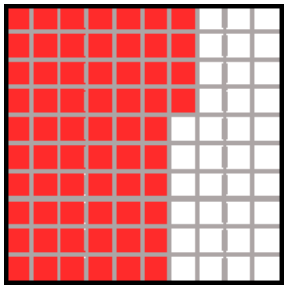	64/100

EASYTEACHING.NET