Linking Fractions and Decimals

Hundredths

Decimal	Model	Fraction
0.15 $\frac{1}{10}$ $\frac{5}{100}$		
0.52 ___ ___		
0.68 ___ ___		
0.41 ___ ___		
0.93 ___ ___		

EASYTEACHING.NET

Linking Fractions and Decimals Answers

Hundredths

Decimal	Model	Fraction
0.15 $\frac{1}{10}$ $\frac{5}{100}$	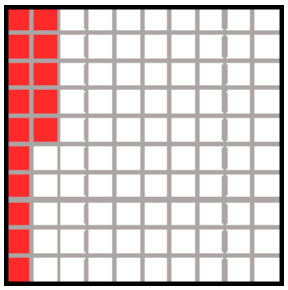	15/100
0.52 ___ ___	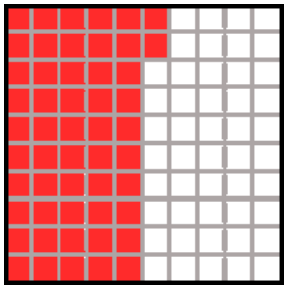	52/100
0.68 ___ ___	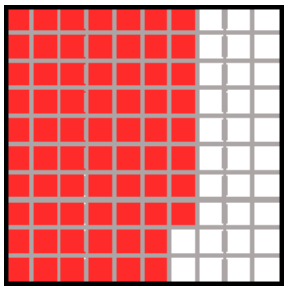	68/100
0.41 ___ ___	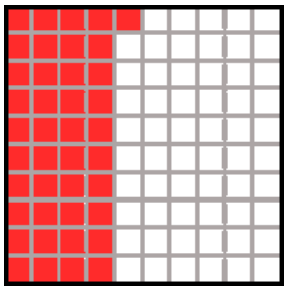	41/100
0.93 ___ ___	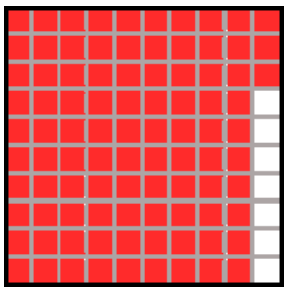	93/100

EASYTEACHING.NET