Reading Analogue Scales

Kilograms

Read the weight each scale is showing and record it below the scale.
Remember to record the unit of measure.

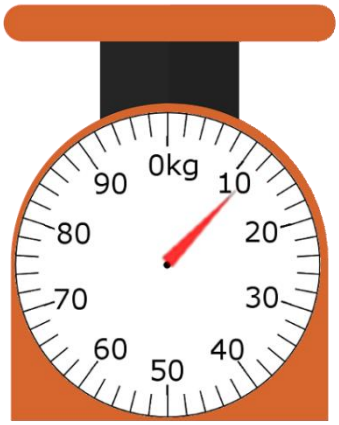

_____

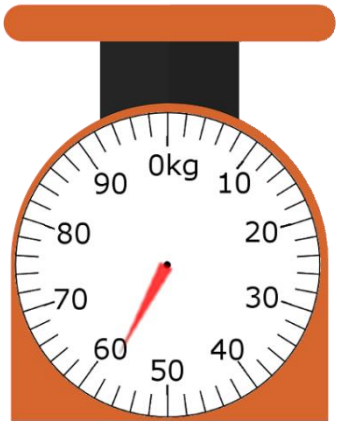

_____

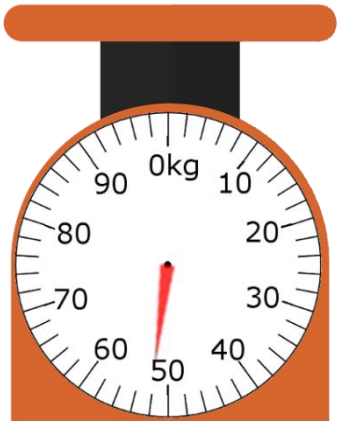

_____

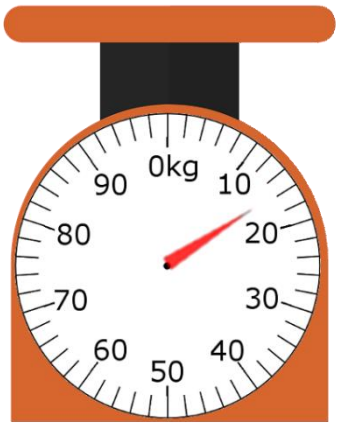

_____

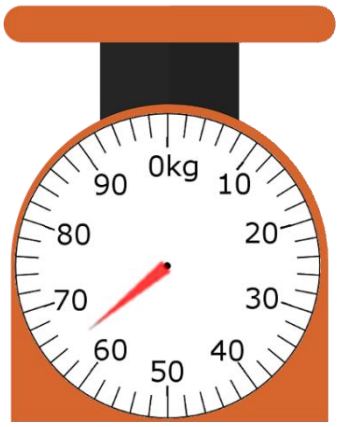

_____

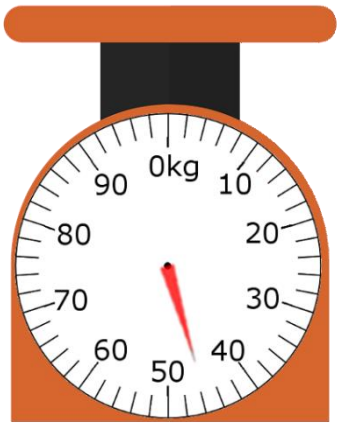

_____

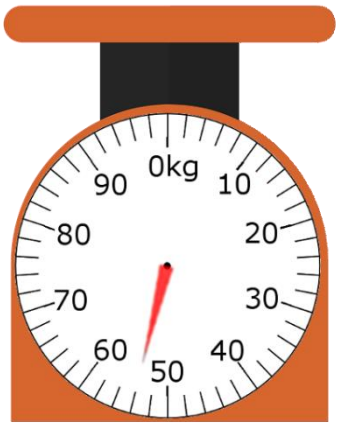

_____

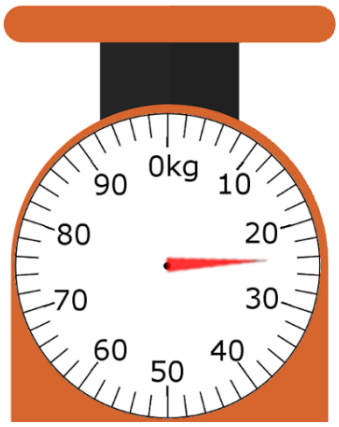

_____

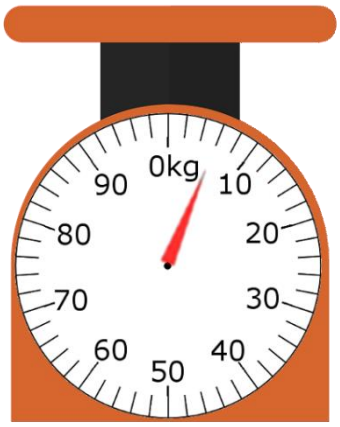

_____

EASYTEACHING.NET

Reading Analogue Scales Answers

Kilograms

Read the weight each scale is showing and record it below the scale.
Remember to record the unit of measure.

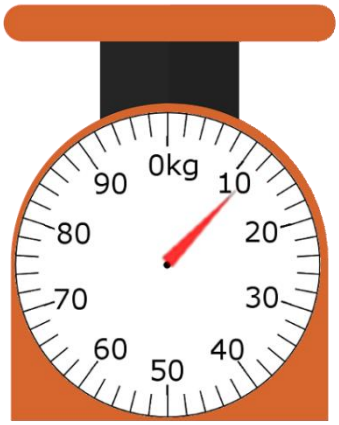 12kg	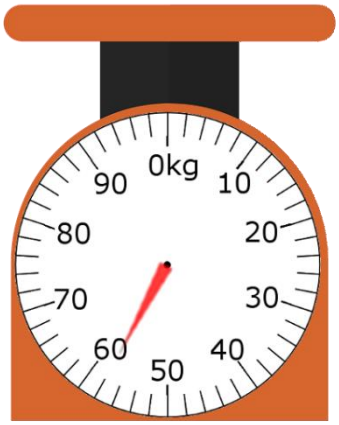 58kg	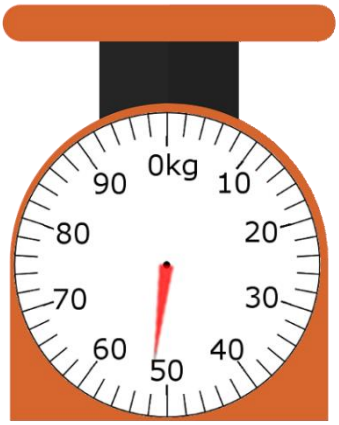 52kg
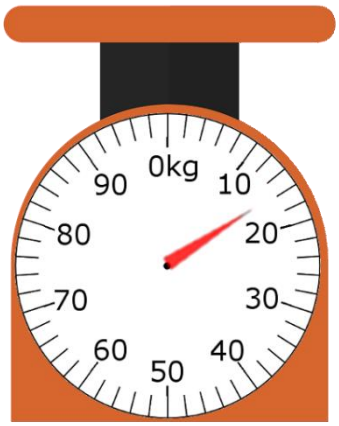 16kg	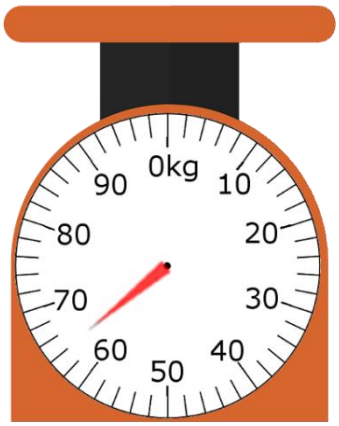 64kg	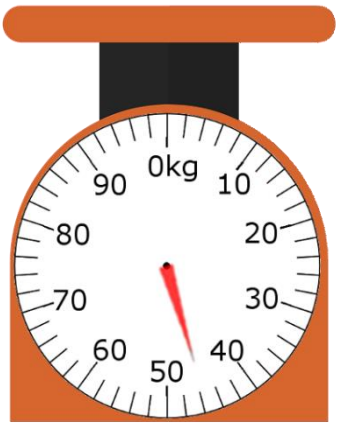 46kg
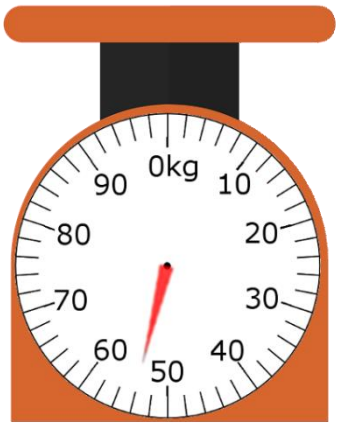 54kg	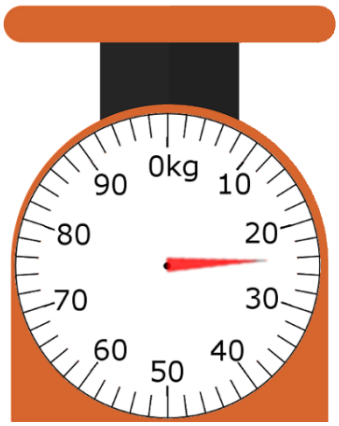 24kg	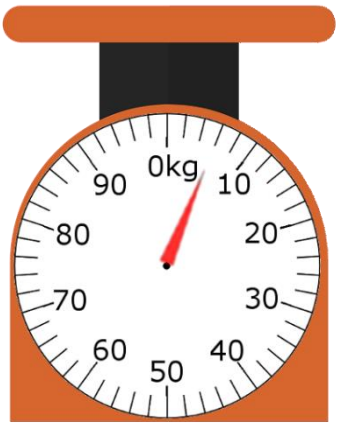 6kg

EASYTEACHING.NET