Representing Time: Digital & Analogue

Half Past Times

Read the times and represent in **analogue** and **digital** forms.

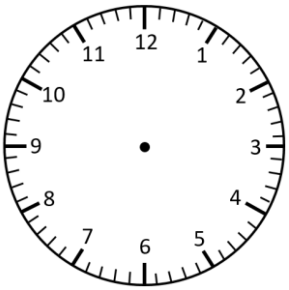

half past 6

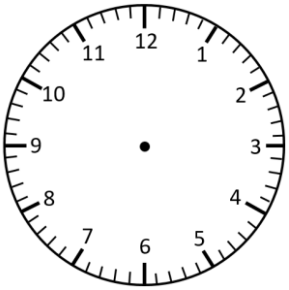

half past 2

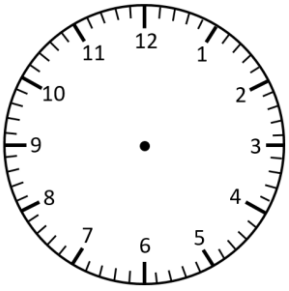

half past 8

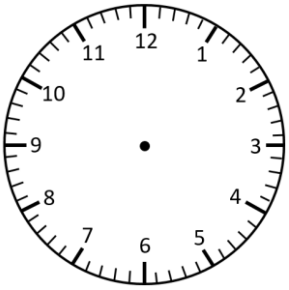

half past 3

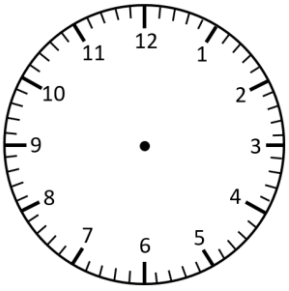

half past 5

Representing Time: Digital & Analogue Answers

Half Past Times

Read the times and represent in **analogue** and **digital** forms.

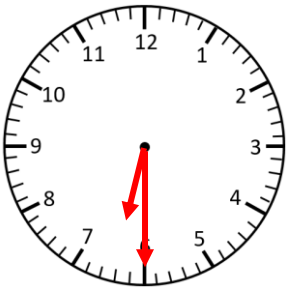

6:

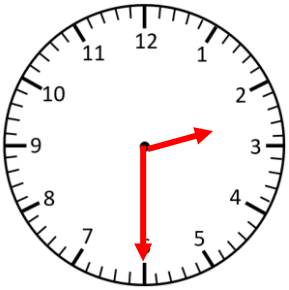

30 half past 6

2:

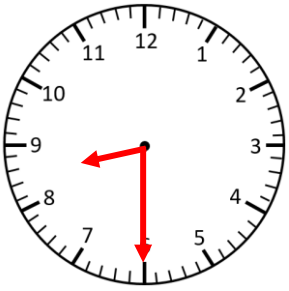

30 half past 2

8:

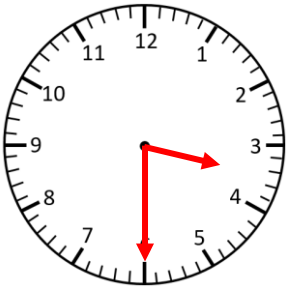

30 half past 8

3:

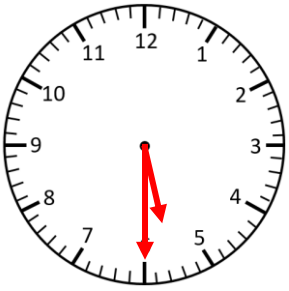

30 half past 3

5:30 half past 5