# Representing Time: Digital & Analogue

Half Past Times

Read the times and represent in **analogue** and **digital** forms.

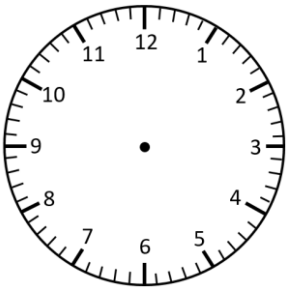

half past 4

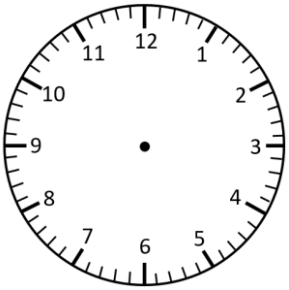

half past 1

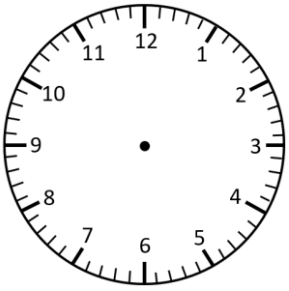

half past 7

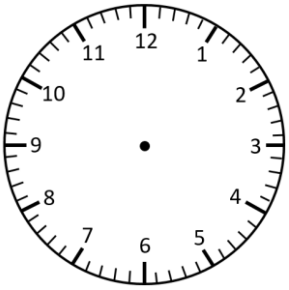

half past 12

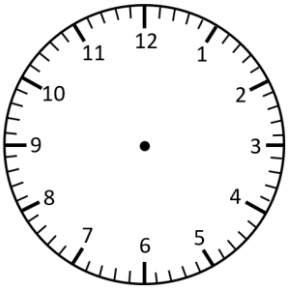

half past 11

# Representing Time: Digital & Analogue Answers

Half Past Times

Read the times and represent in **analogue** and **digital** forms.

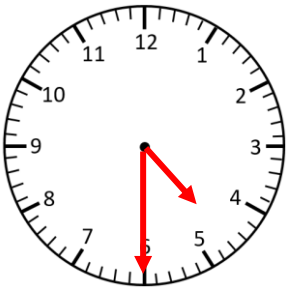

4:30

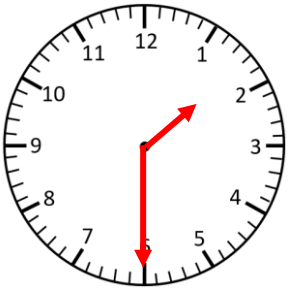

half past 4

1:30

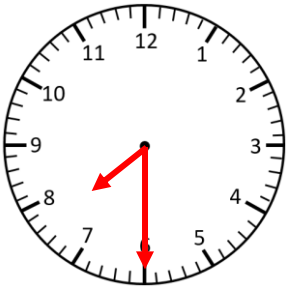

half past 1

7:30

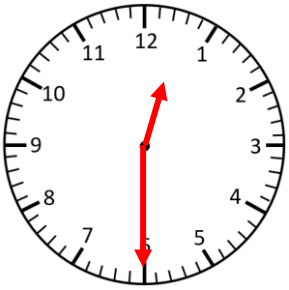

half past 7

12:30

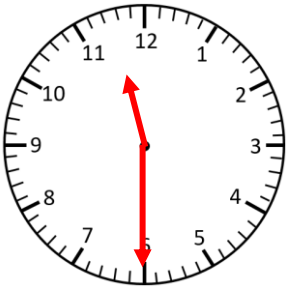

half past 12

11:30

half past 11

EASYTEACHING.NET