Representing Fractions

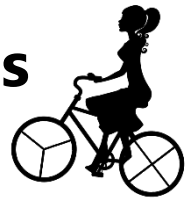

Complete the table.

Shape	Symbol	Words
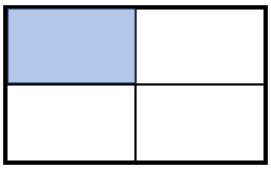	___	_____
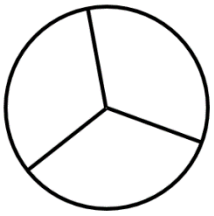	___	two thirds
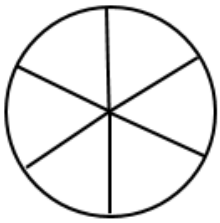	$\frac{3}{6}$	_____
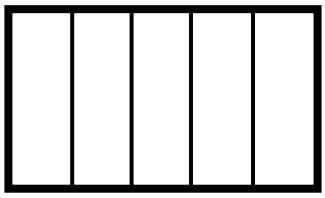	___	one fifth
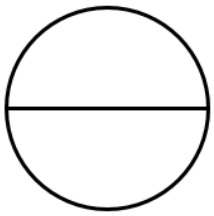	$\frac{1}{2}$	_____
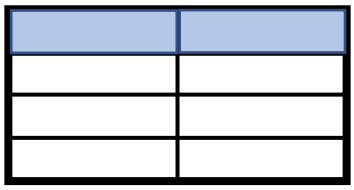	___	_____
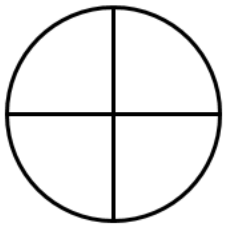	___	two quarters

EASYTEACHING.NET

Representing Fractions Answers

Complete the table.

Shape	Symbol	Words
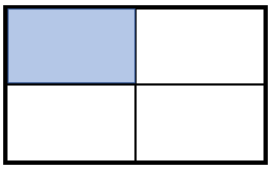	1/4	one quarter
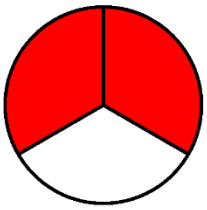	2/3	two thirds
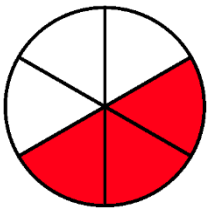	$\frac{3}{6}$	three sixths
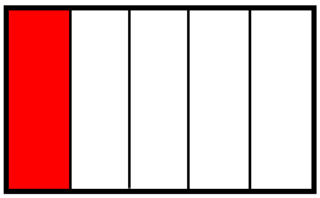	1/5	one fifth
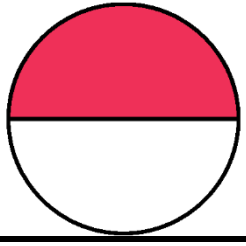	$\frac{1}{2}$	one half
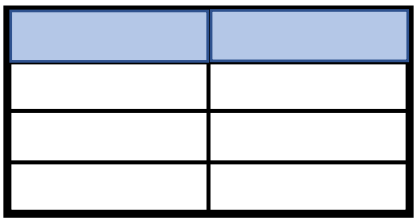	2/8	two eighths
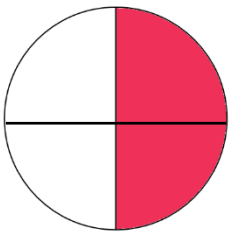	2/4	two quarters