Representing Numbers

3-Digit Numbers

Represent the MAB models in digits and words.

Digits	Words	Draw
_____	_____	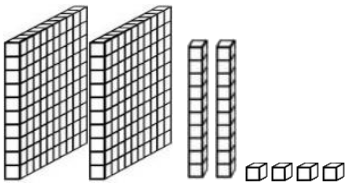

Digits	Words	Draw
_____	_____	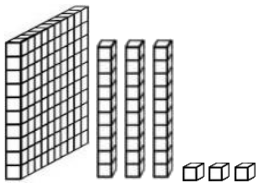

Digits	Words	Draw
_____	_____	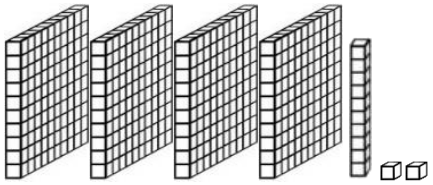

Digits	Words	Draw
_____	_____	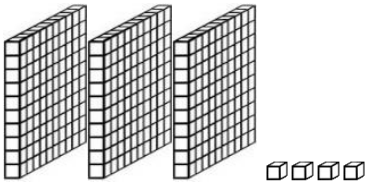

Digits	Words	Draw
_____	_____	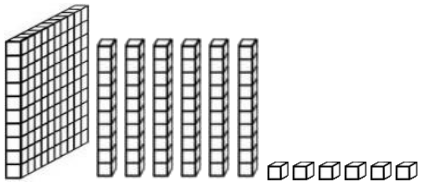

EASYTEACHING.NET

Representing Numbers Answers

Represent the MAB models in digits and words.

Digits	Words	Draw
224	two hundred and twenty-four	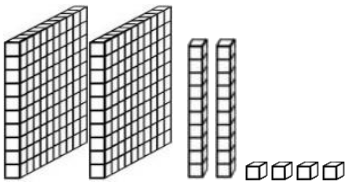

Digits	Words	Draw
133	one hundred and thirty-three	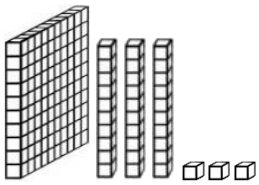

Digits	Words	Draw
412	four hundred and twelve	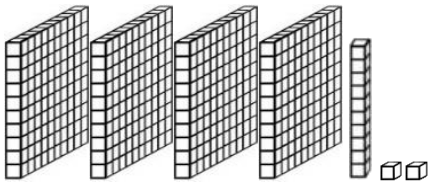

Digits	Words	Draw
304	three hundred and four	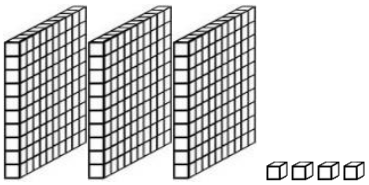

Digits	Words	Draw
166	one hundred and sixty-six	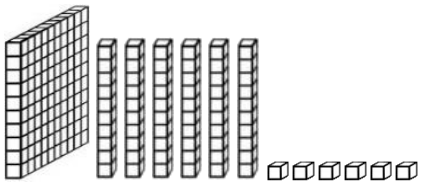

EASYTEACHING.NET