Representing Numbers

3-Digit Numbers

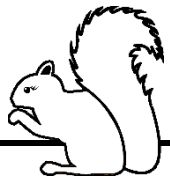

Represent the following numbers in different ways.

462

Words: _____

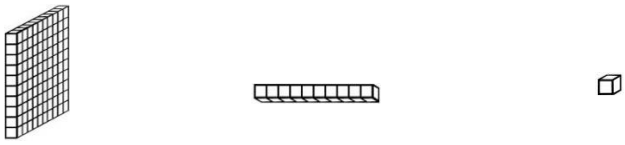

_____ hundreds _____ tens _____ ones

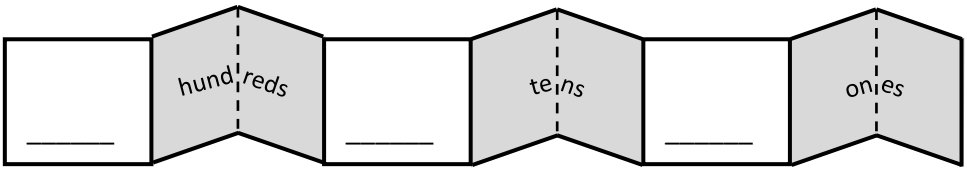

_____ + _____ + _____ = 462

725

Words: _____

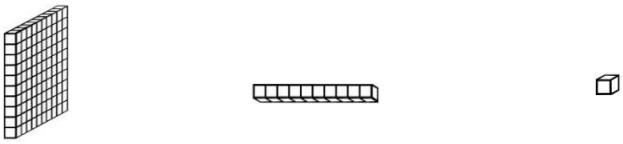

_____ hundreds _____ tens _____ ones

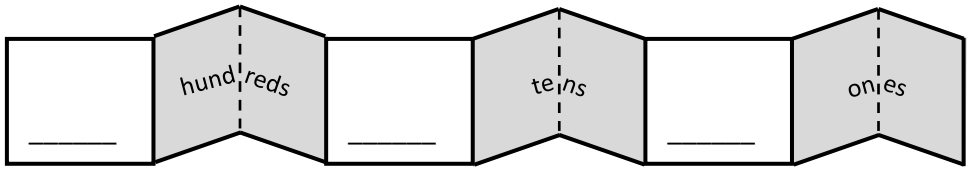

_____ + _____ + _____ = 725

What numbers are shown below? Write in digits.

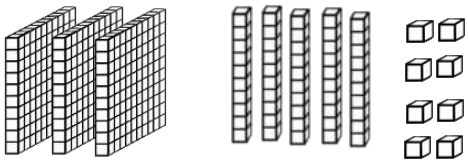

_____

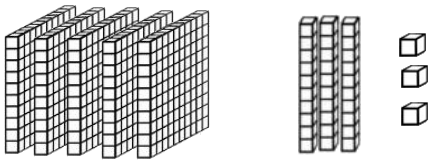

_____

EASYTEACHING.NET