Representing Numbers

3-Digit Numbers

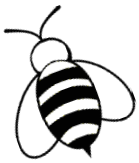

Represent the following numbers in different ways.

249

Words: _____

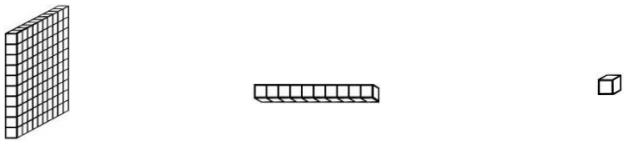

_____ hundreds _____ tens _____ ones

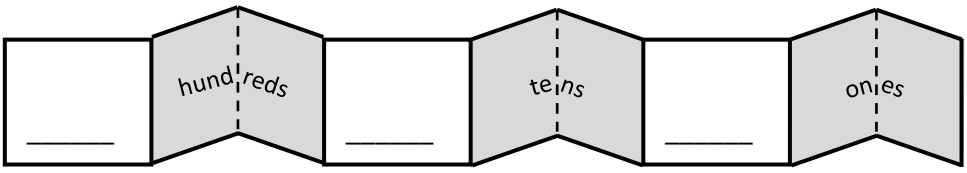

_____ + _____ + _____ = 249

153

Words: _____

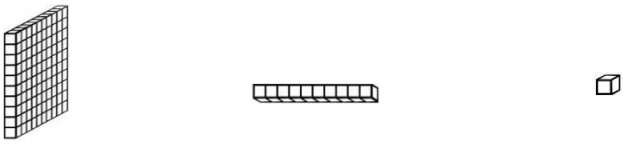

_____ hundreds _____ tens _____ ones

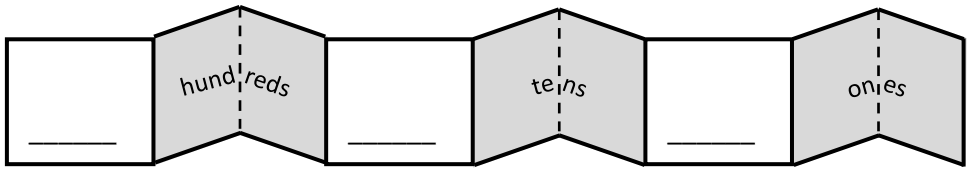

_____ + _____ + _____ = 153

What numbers are shown below? Write in digits.

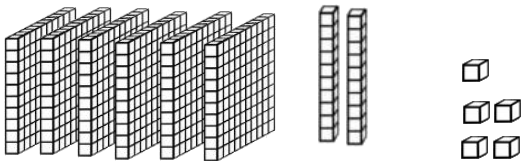

_____

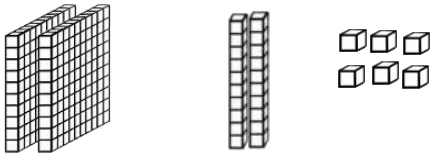

_____